Year 2 Units of Measurement:

# Mass

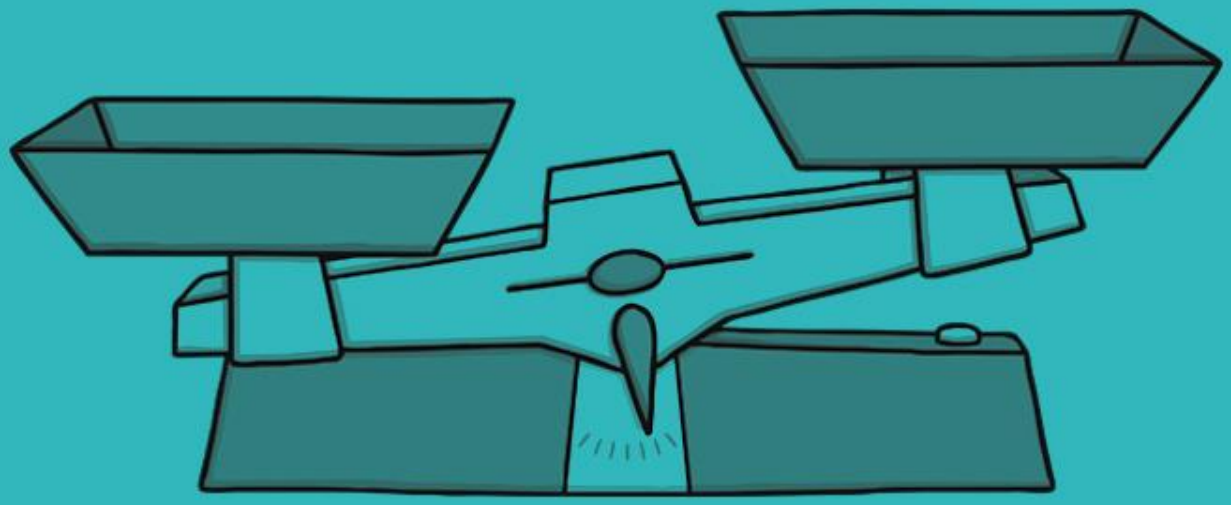

twinkl

twinkl Quality Standard Approved

# Learning Objective

- To identify and compare the mass of objects using balance scales.

# Success Criteria

- I can identify the mass of objects by counting uniform informal units.
- I can compare the mass of objects using uniform informal units.

twinkl.com

# Mass

the same as

heavier

heaviest

less than

more than

lighter

lightest

equal to

twinkl.com

# Find and compare the mass of the objects.

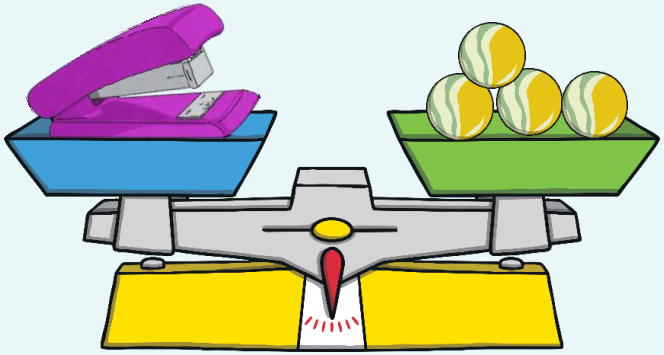

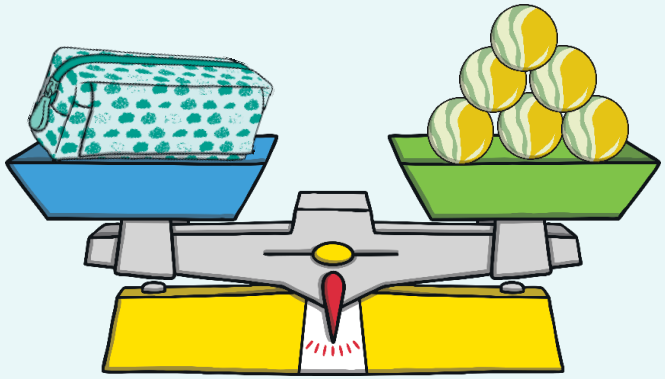

The stapler weighs ___4___ marbles.

The pencil case weighs ___6___ marbles.

The stapler is ___lighter___ than the pencil case.

twinkl.com

# Find and compare the mass of the objects.

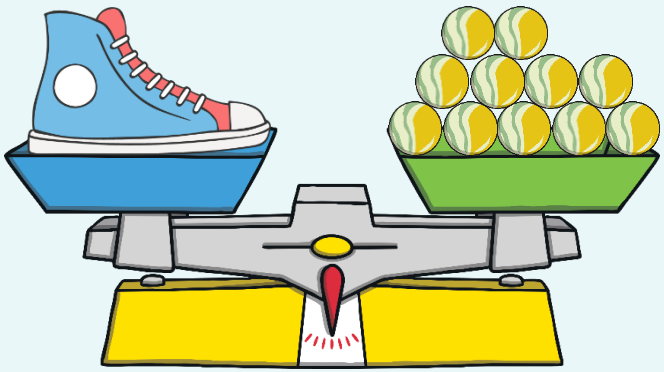

The shoe weighs ___11___ marbles.

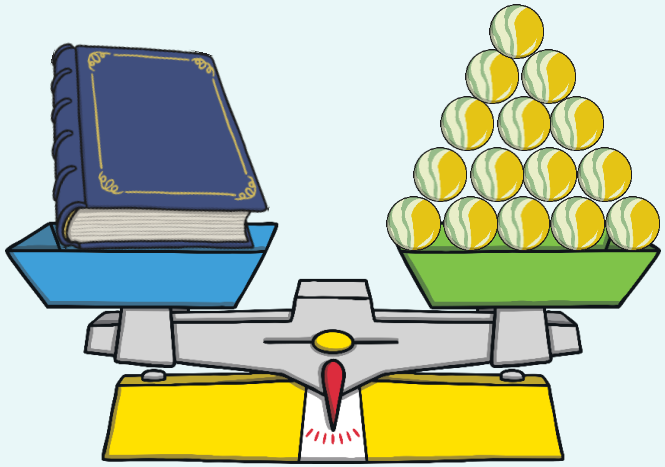

The book weighs ___15___ marbles.

The book is ___heavier___ than the shoe.

twinkl.com

# Find and compare the mass of the objects.

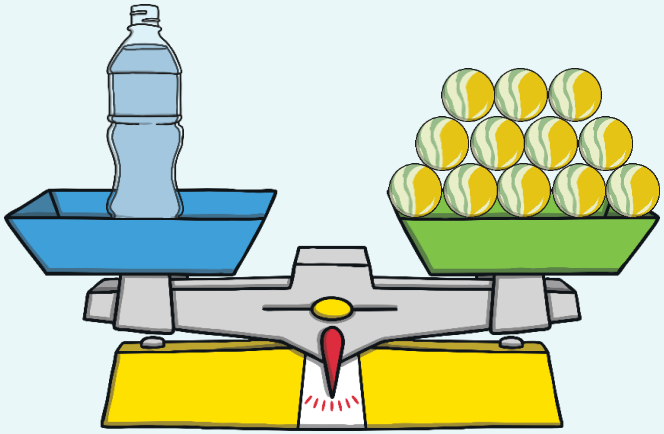

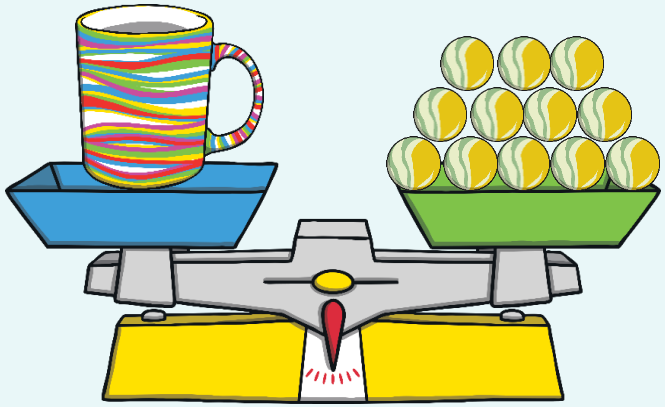

The bottle weighs __12__ marbles.

The mug weighs __12__ marbles.

The mug is __the same as__ the bottle.

twinkl.com

# Find and compare the mass of the objects.

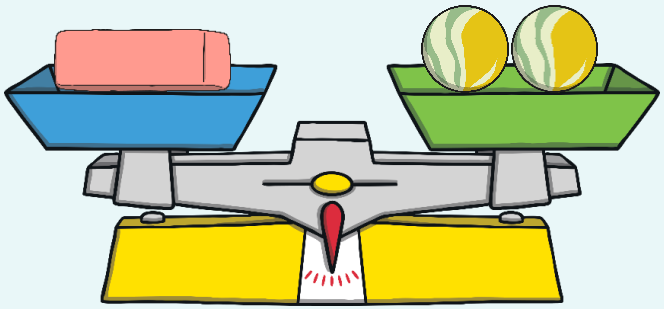

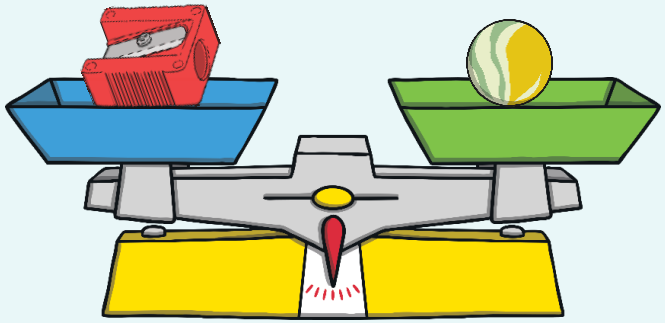

The eraser weighs __2__ marbles.

The sharpener weighs __1__ marble.

The eraser is __heavier__ than the sharpener.

twinkl.com

# Find and compare the mass of the objects.

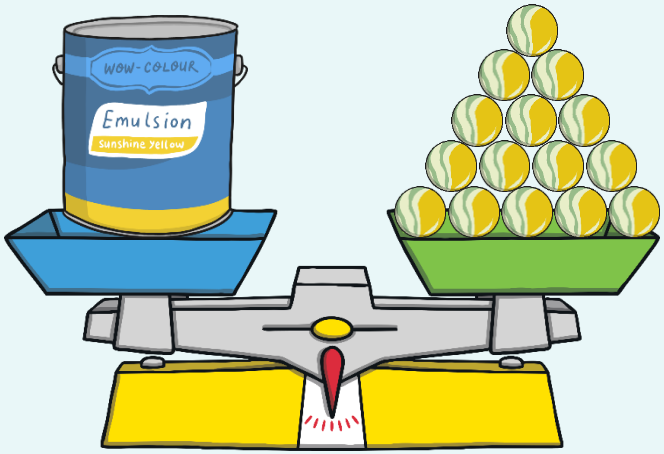


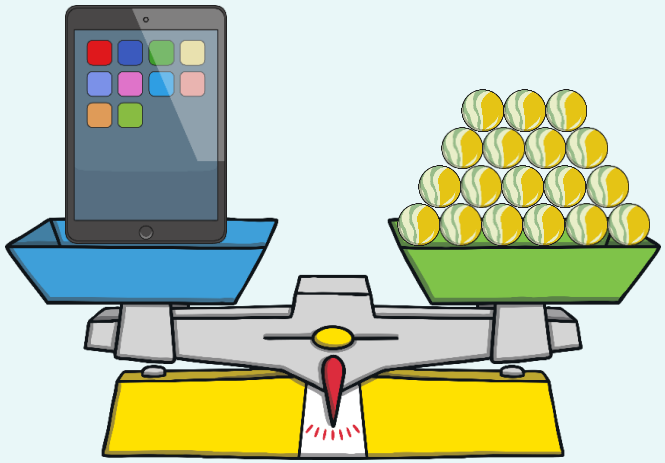

The paint tin weighs **15** marbles.

The tablet weighs **18** marbles.

The tablet is **heavier** than the paint tin.

twinkl.com

# Find and compare the mass of the objects.

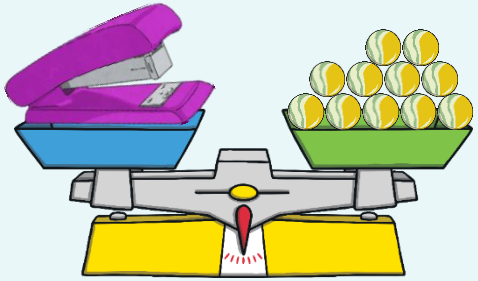

The stapler weighs **11** marbles.

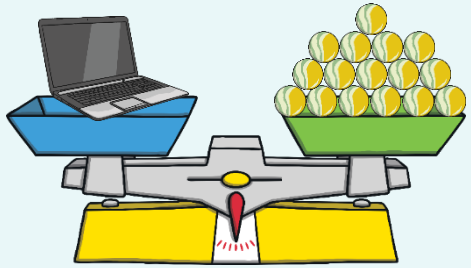

The laptop weighs **16** marbles.

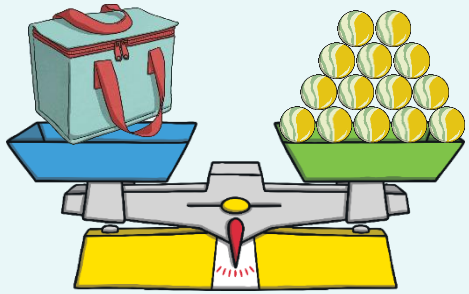

The lunch box weighs **14** marbles.

The stapler is the **lightest**.

The laptop is the **heaviest**.

twinkl.com

twinkl

twinkl
Quality Standard
Approved