Position and Direction

Warm-Up

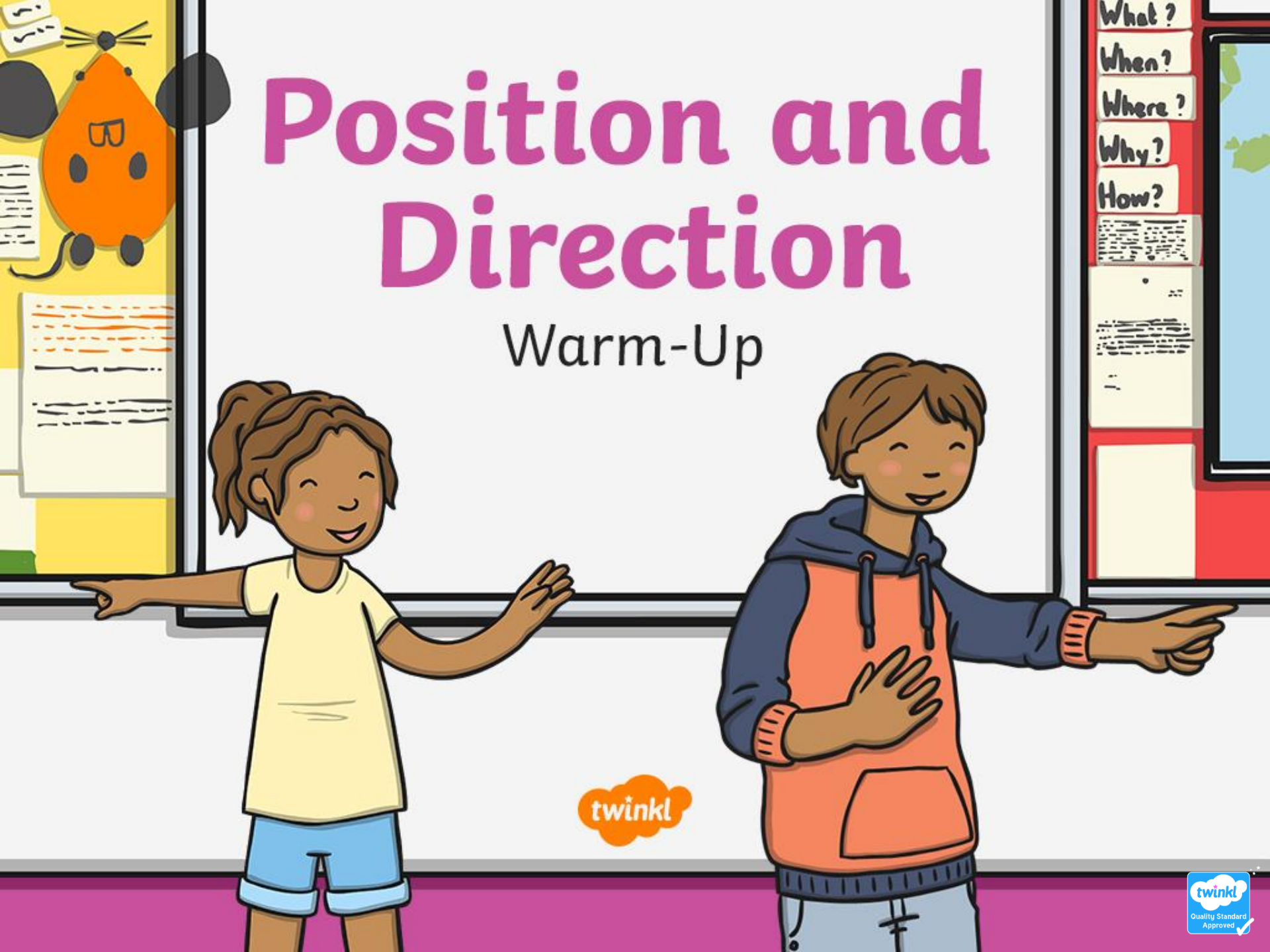

twinkl
twinkl Quality Standard Approved

Put your left hand in the air!

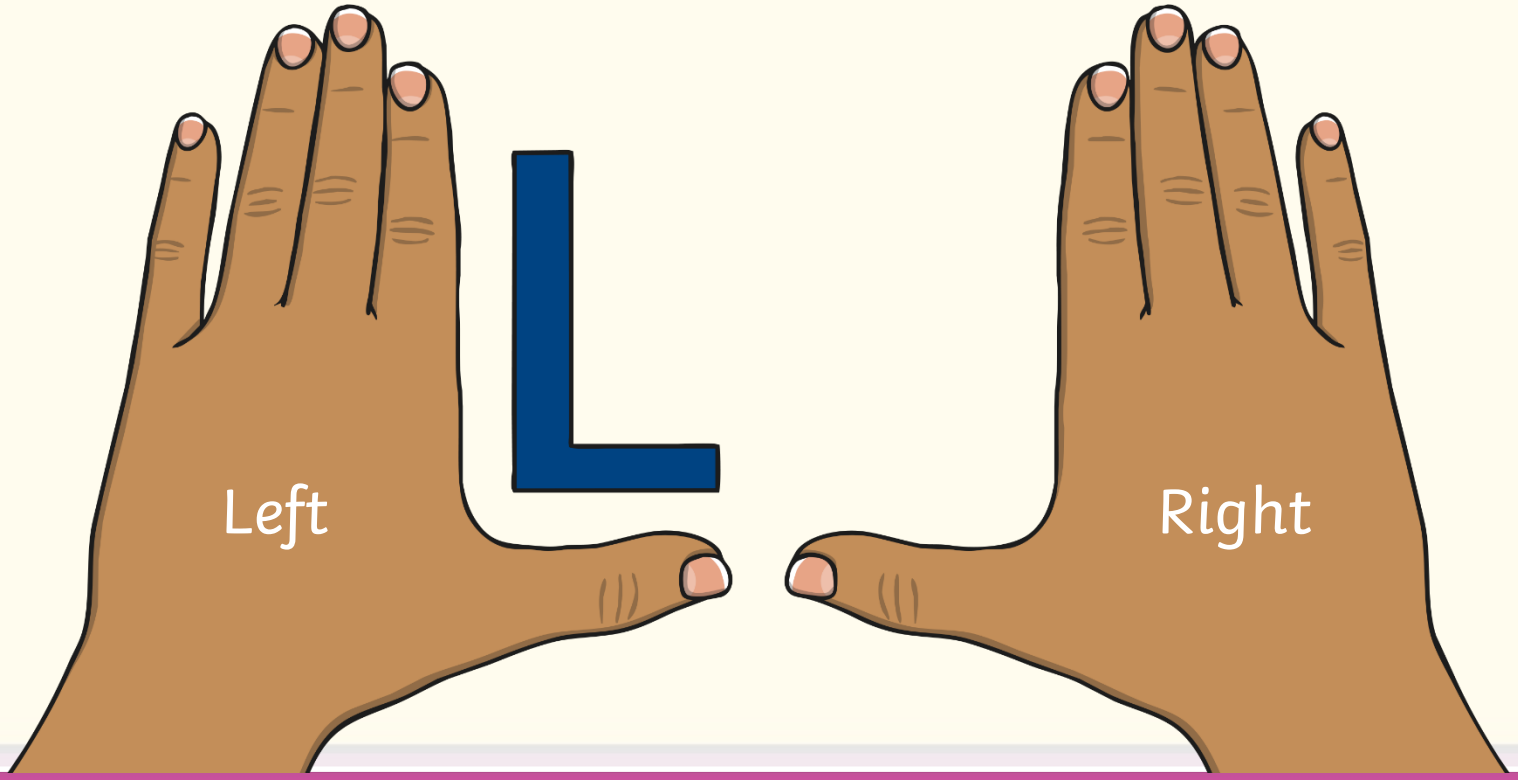

The hand that makes an ‘L’ shape is your left hand.

twinkl.com

Put your right hand in the air!

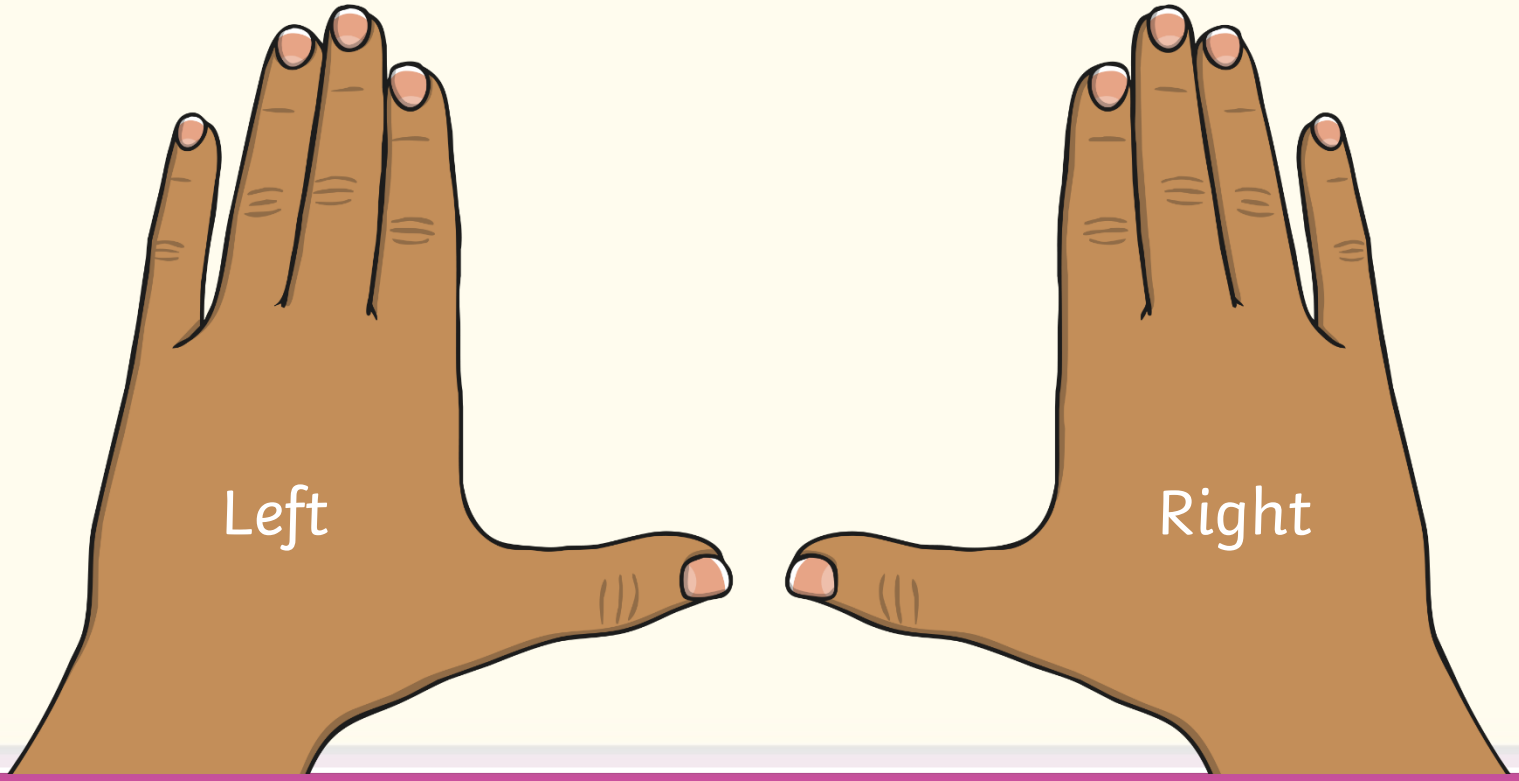

The hand that does not make an ‘L’ shape is your right hand.

twinkl.com

Making turns - clockwise

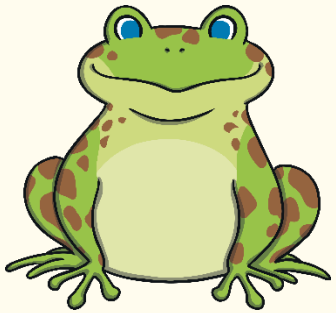

We call this one whole turn or a full turn.

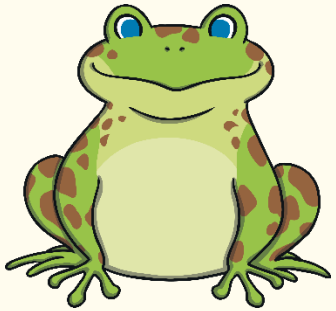

If the frog turns to the **right**, it is turning **clockwise.**

twinkl.com

Making turns – anti-clockwise

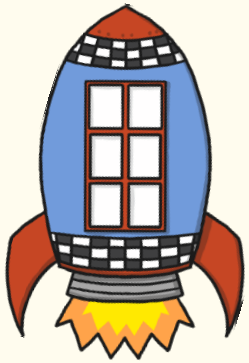

Anti means the opposite of.

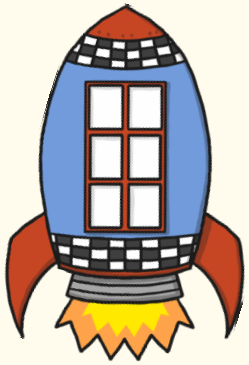

If the rocket turns to the **left**, it is turning **anti-clockwise.**

twinkl.com

Making turns – a quarter turn clockwise

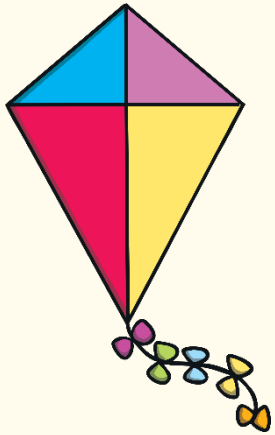

A quarter means there are 4 equal parts.

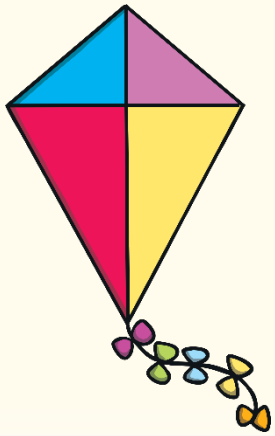

The kite might turn part of the whole turn.
The kite will turn **a quarter** of the whole turn **clockwise.**

twinkl.com

Making turns – a quarter turn anti-clockwise

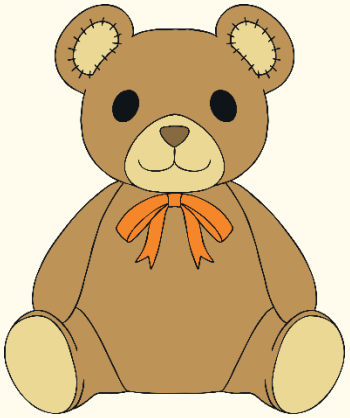

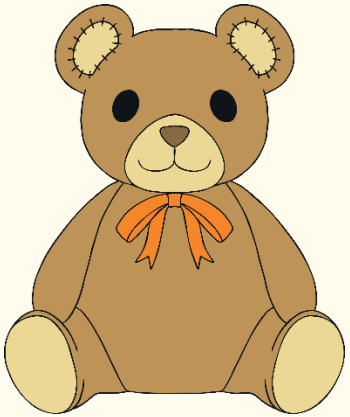

The bear turns 1 of the 4 equal parts.

The bear might turn part of the whole turn.
The bear will turn **a quarter** of the whole turn **anti-clockwise.**

twinkl.com

Making turns – a half turn clockwise

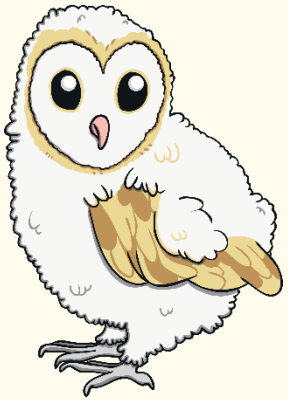

A half means there ae 2 equal parts.

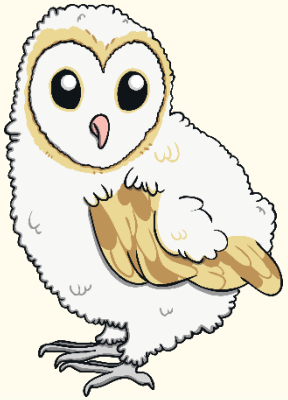

The owl might turn part of the whole turn.
The owl will turn **half** of the whole turn **clockwise.**

twinkl.com

Making turns – a half turn anti-clockwise

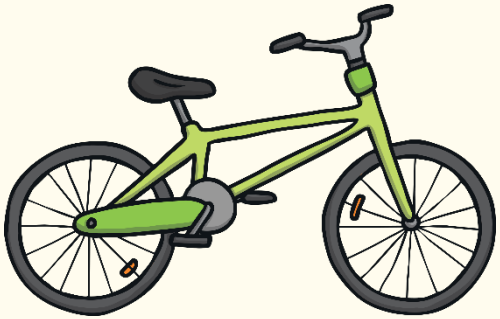

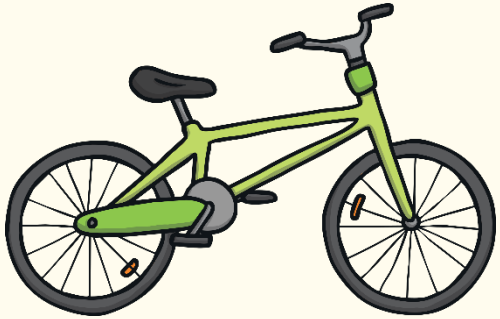

Remember, turning left is anti-clockwise. Turning right is clockwise

The bike might turn part of the whole turn.
The bike will turn **half** of the whole turn **anti-clockwise.**

twinkl.com

Here is a robot.

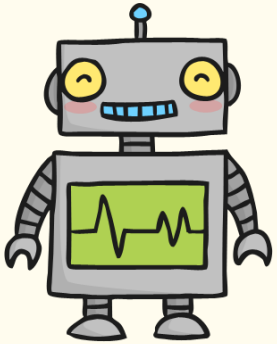

The robot has rotated 1 whole turn anticlockwise.
Which picture shows the robot now?

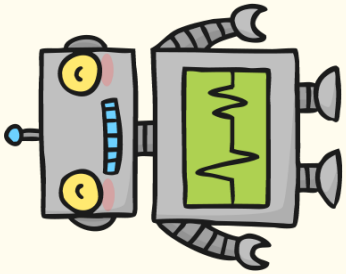

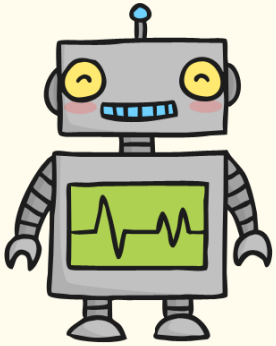

answer

twinkl.com

Here is a toy boat.

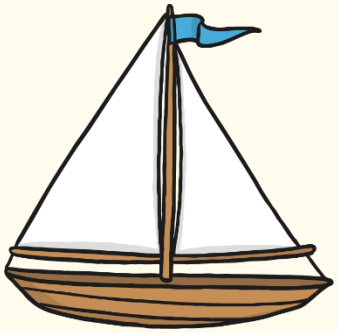

The boat has rotated a half turn clockwise.
Which picture shows the boat now?

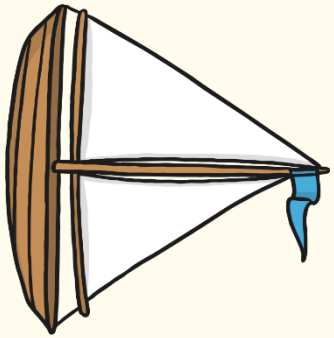

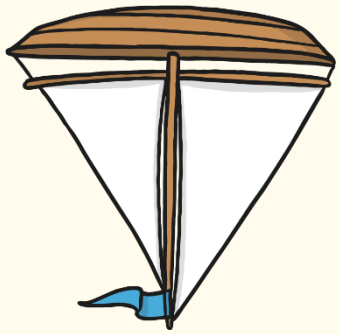

answer

twinkl.com

How far has the fish rotated?

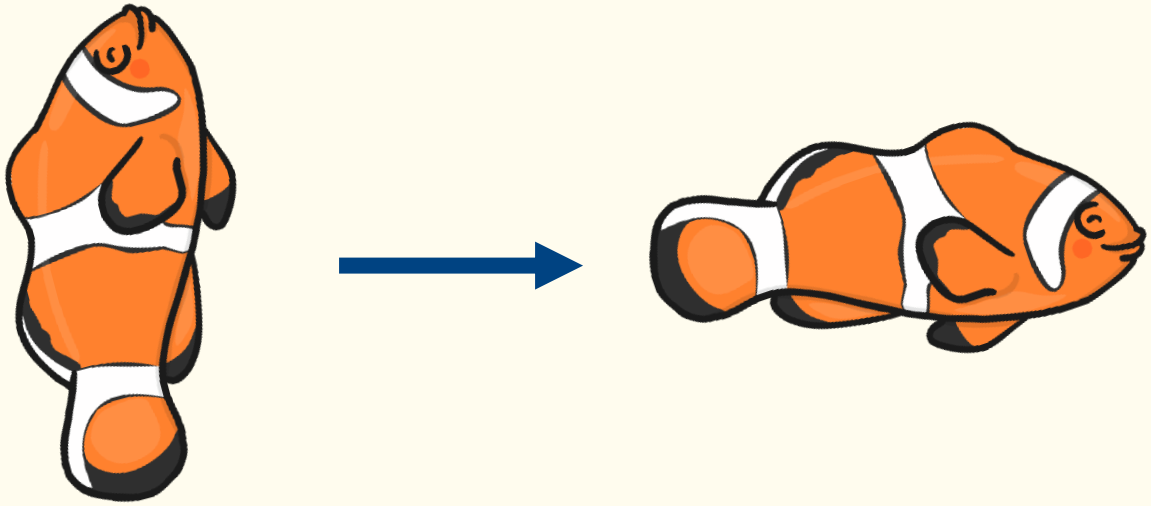

answer

one quarter turn clockwise

twinkl.com

How far has the ladybird rotated?

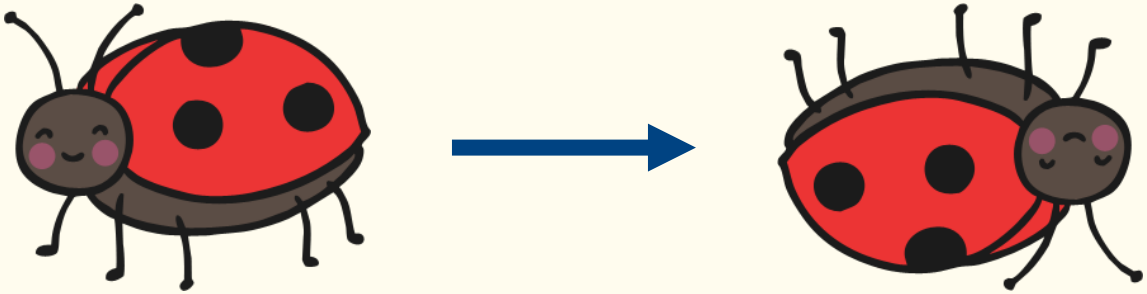

one half turn anticlockwise
or
one half turn clockwise

answer

twinkl.com

Draw the next three shapes in the sequence.

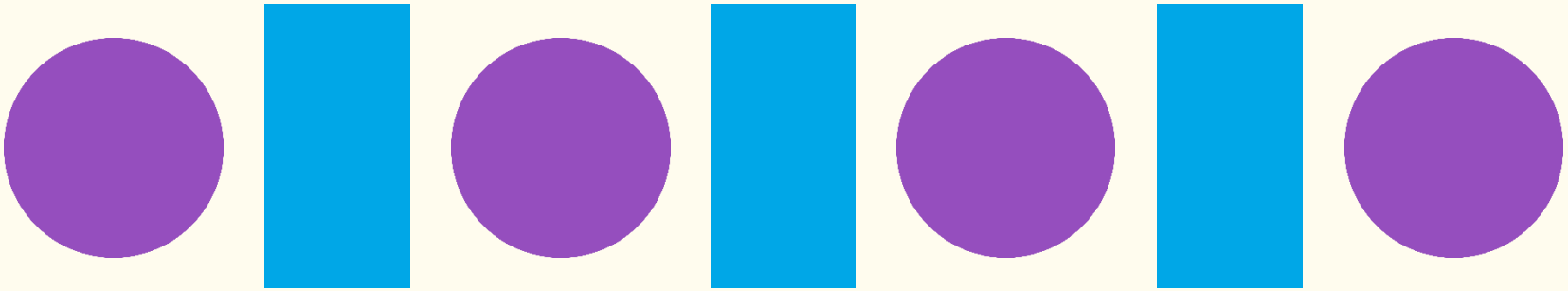

answer

twinkl.com

Draw the next three shapes in the sequence.

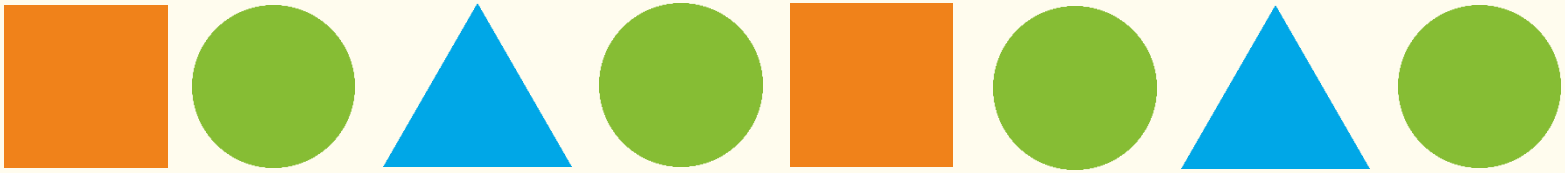

answer

twinkl.com

Bee-Bot wants to buy a newspaper

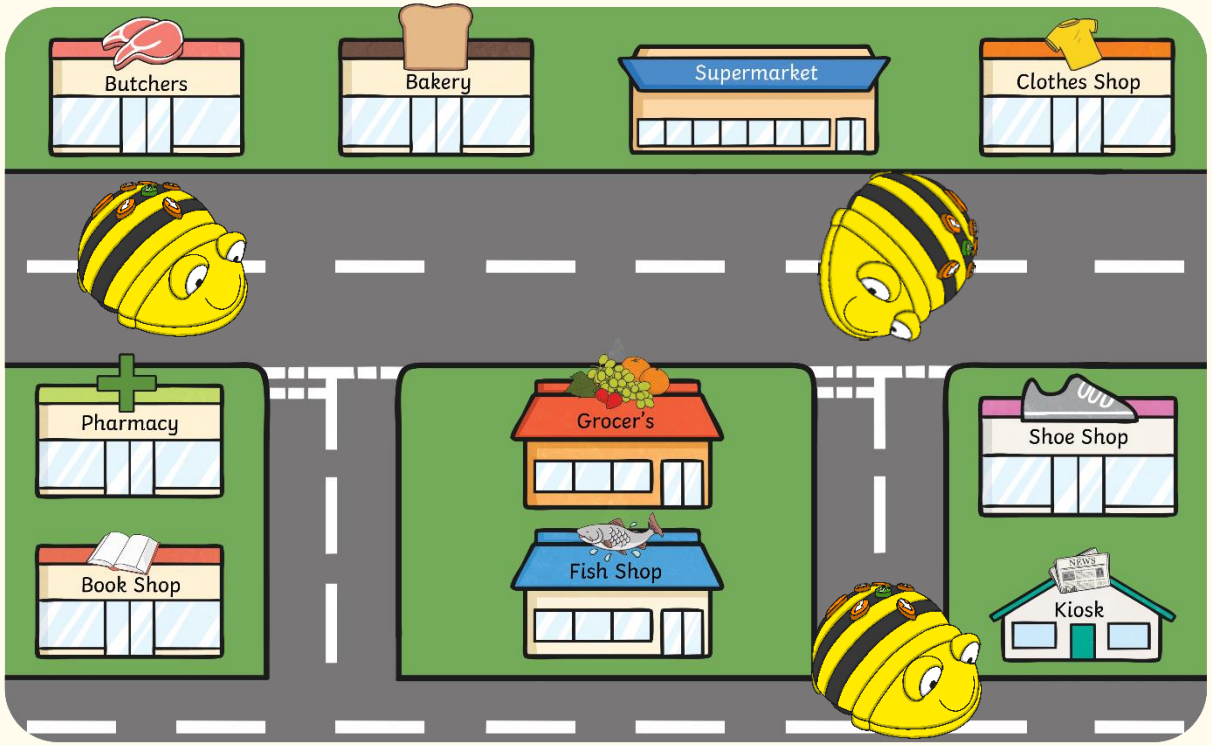

How should he get to the Kiosk?

answer

Go straight ahead, then turn right. Go straight ahead again, then turn left. Continue straight ahead. The Kiosk is on your left.

twinkl.com

Bee-Bot wants to buy some meat. How should he get to the Butcher's?

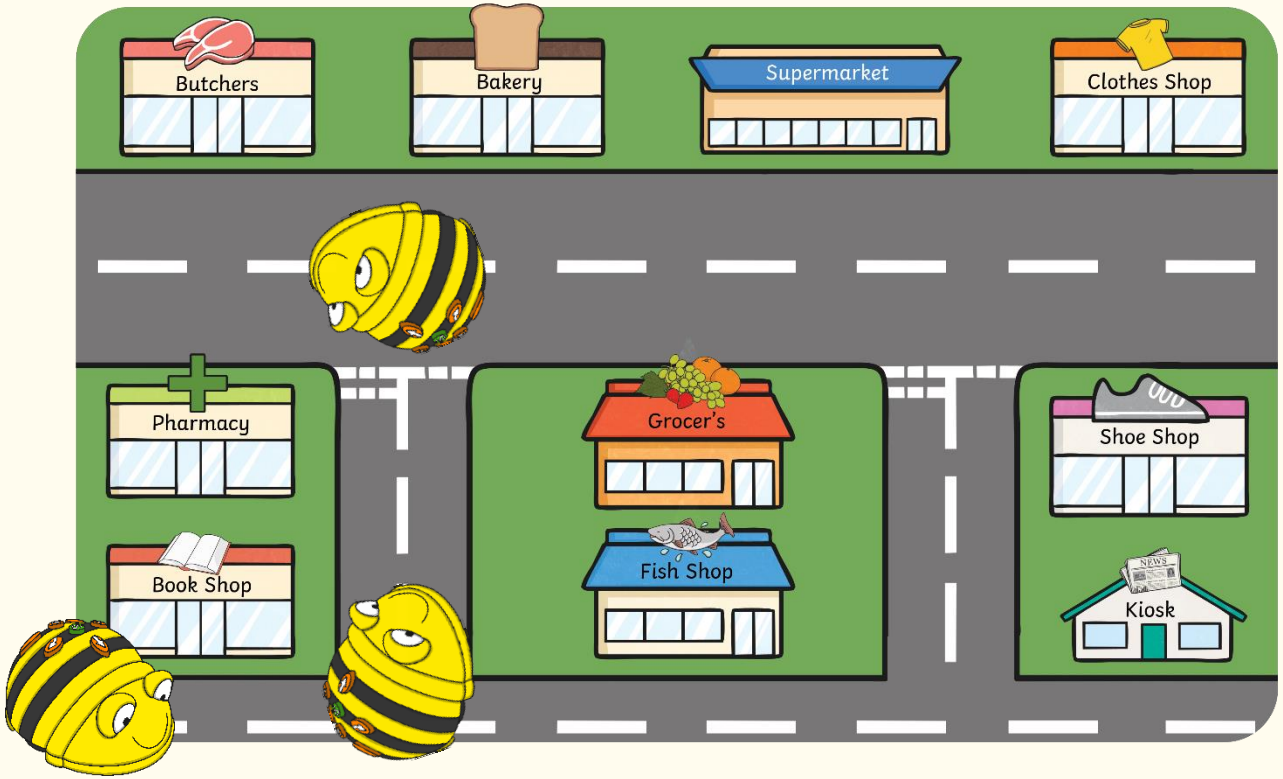

answer

Go straight ahead, then turn left. Go straight ahead again, then turn left. Continue straight ahead. The Butchers is on your right.

twinkl.com

Selma was facing North.
She did a three-quarter turn in a clockwise direction.
Which way is she facing now?

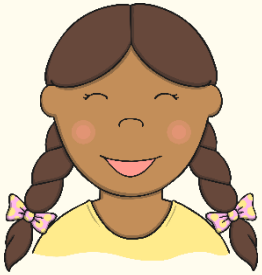

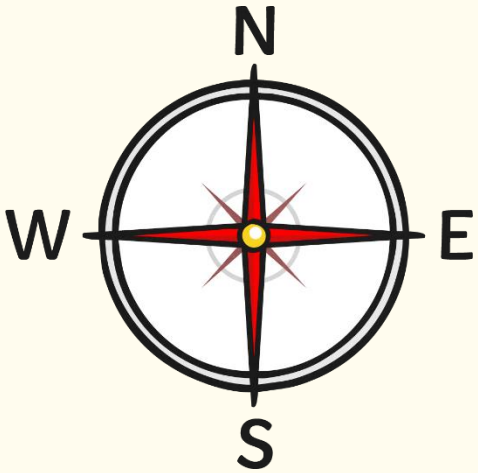

answer

Selma is facing West.

twinkl.com

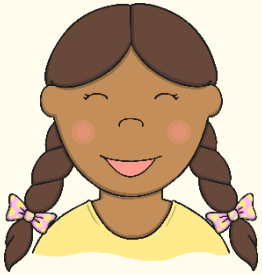

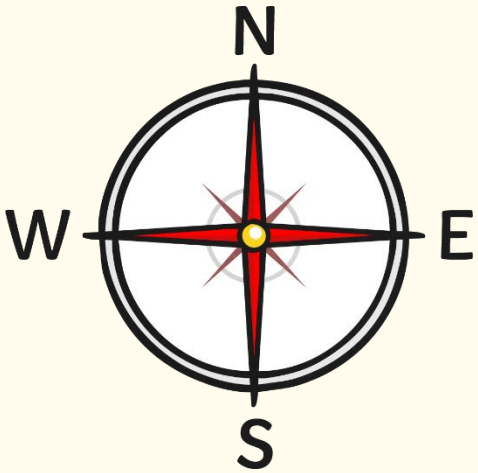

Selma was facing North.
She turned 90 degrees clockwise.
Which way is she facing now?

answer

Selma is facing East.

twinkl.com

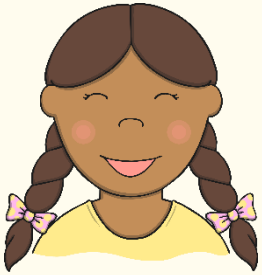

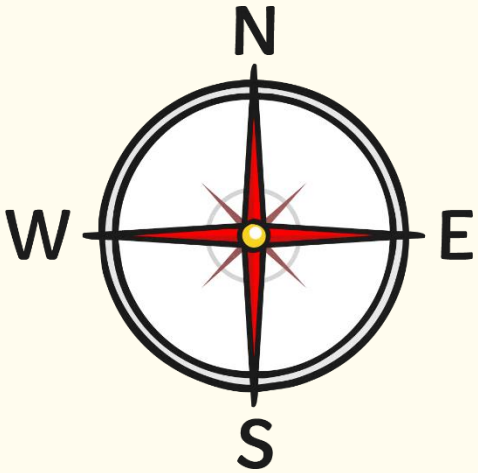

Selma was facing North.
She turned 90 degrees anticlockwise.
Which way is she facing now?

answer

Selma is facing West.

twinkl.com

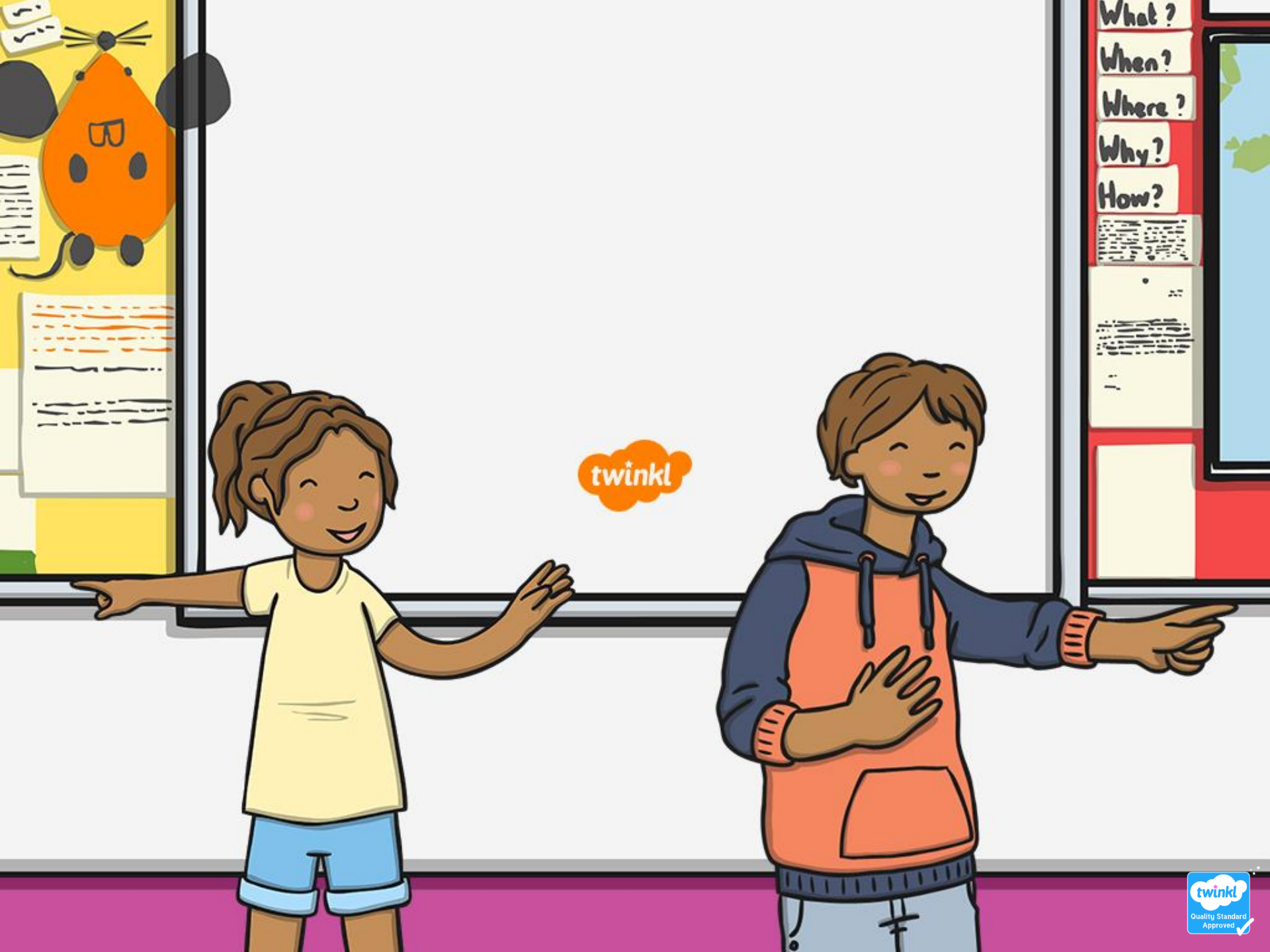

twinkl
Quality Standard
Approved