Number Bonds

The Story of 7

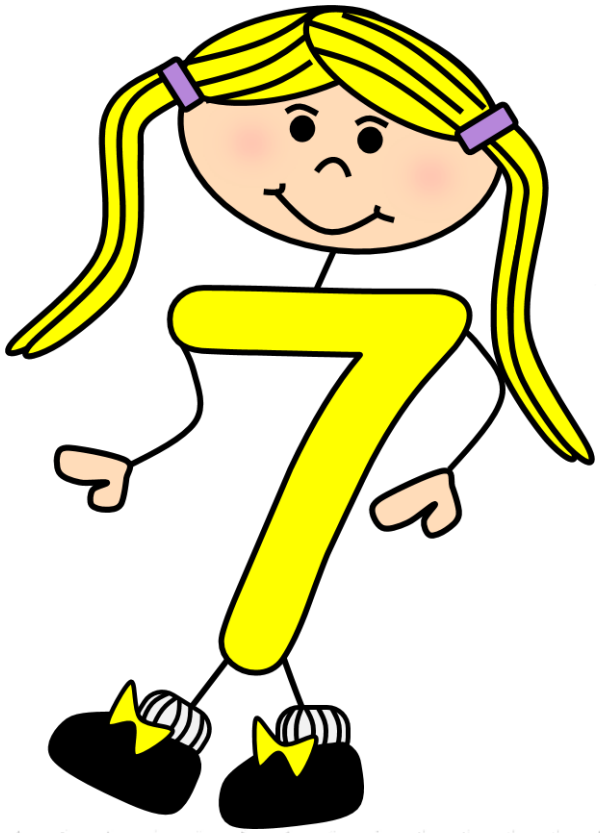

Teacher of PRIMARY

What are we learning?

Today we are going to look at the number bonds for 7.

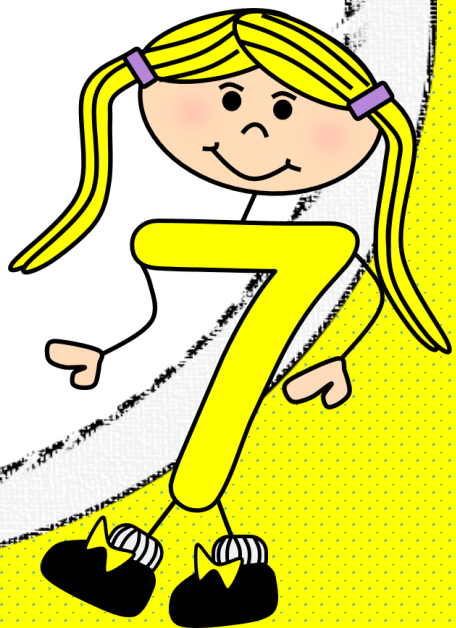

What is a number bond?

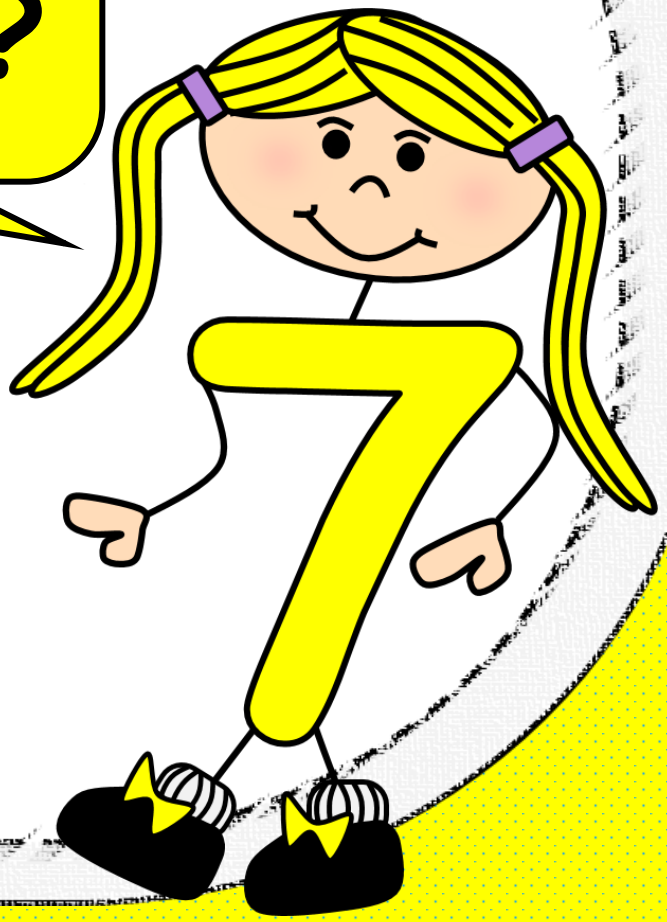

A number bond is a pair of numbers that add up to another number…

4 + 3 = 7

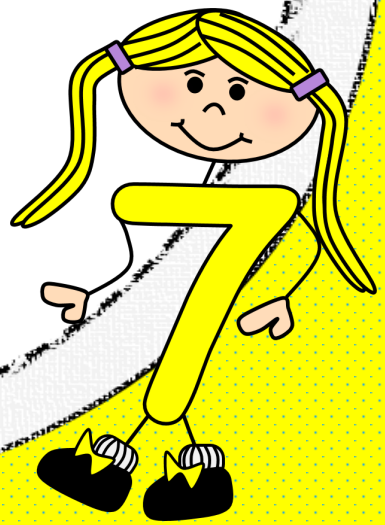

This sum is one of the number bonds for 7.

The Story of 7

Number bonds for 7 are all the different ways you make 7 when adding two numbers together. Let's take a closer look at all the number bonds for 7.

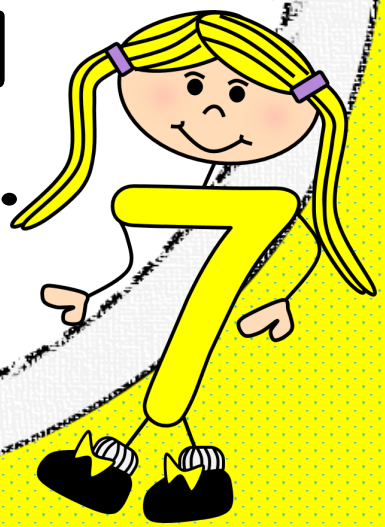

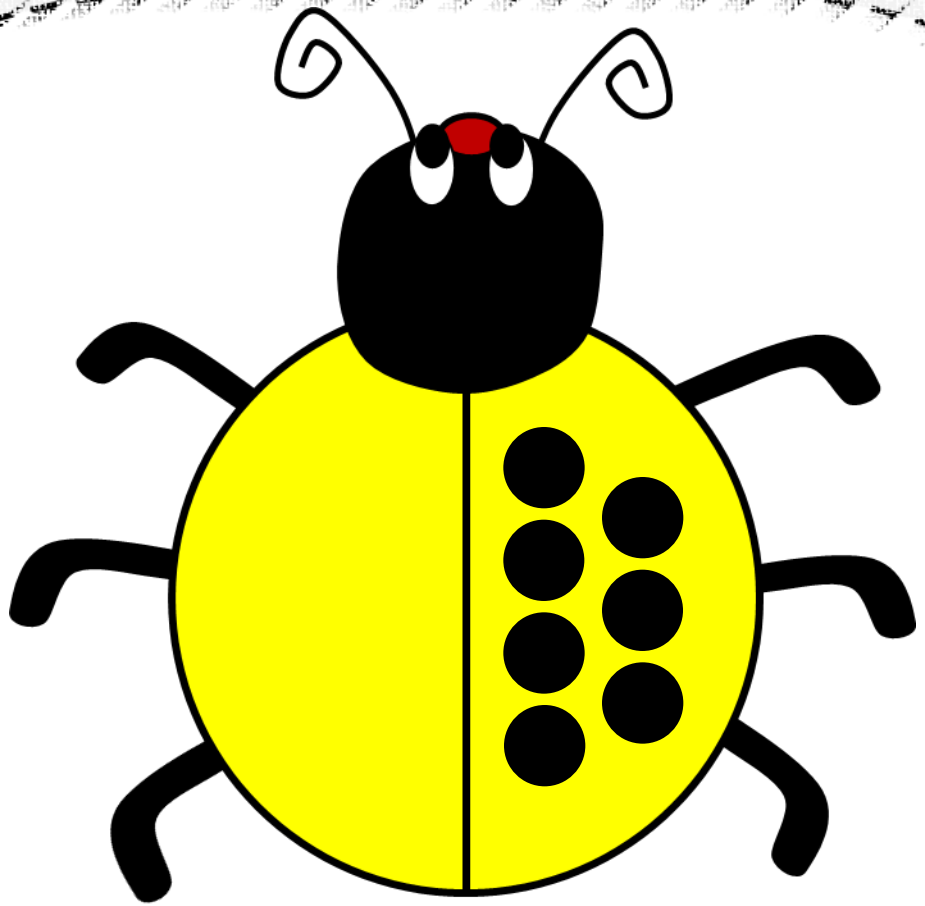

0 + 7 = 7

Teacher of Primary

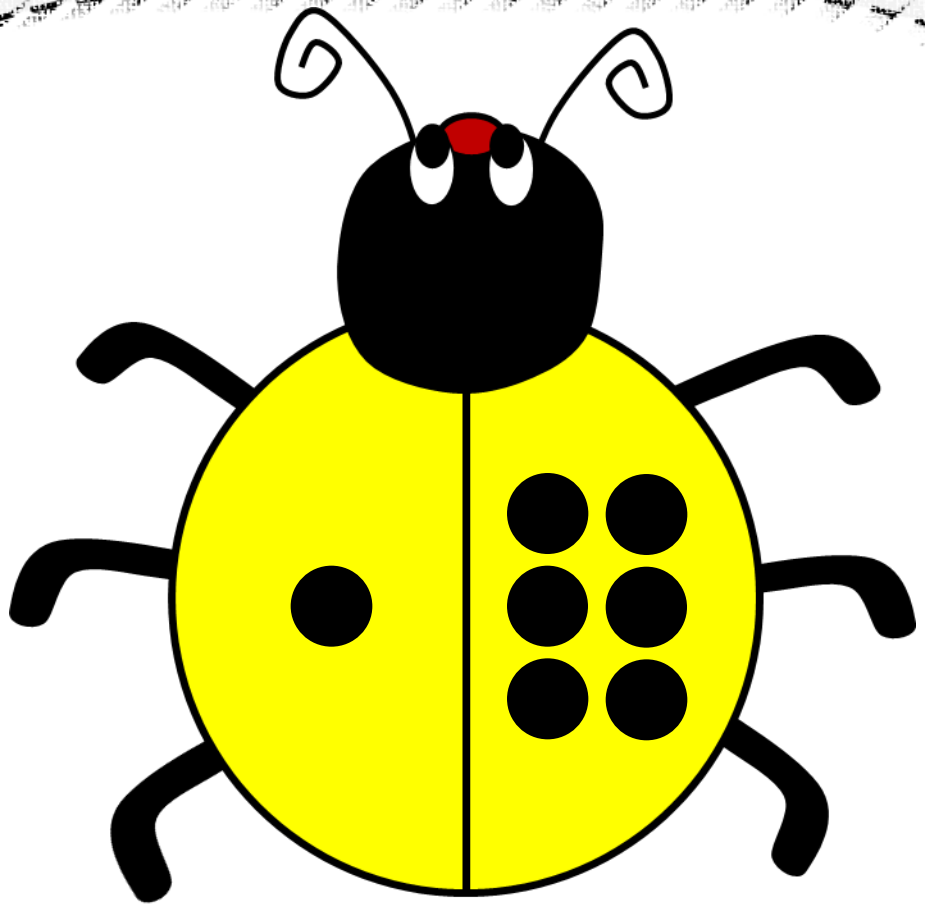

1 + 6 = 7

Teacher of Primary

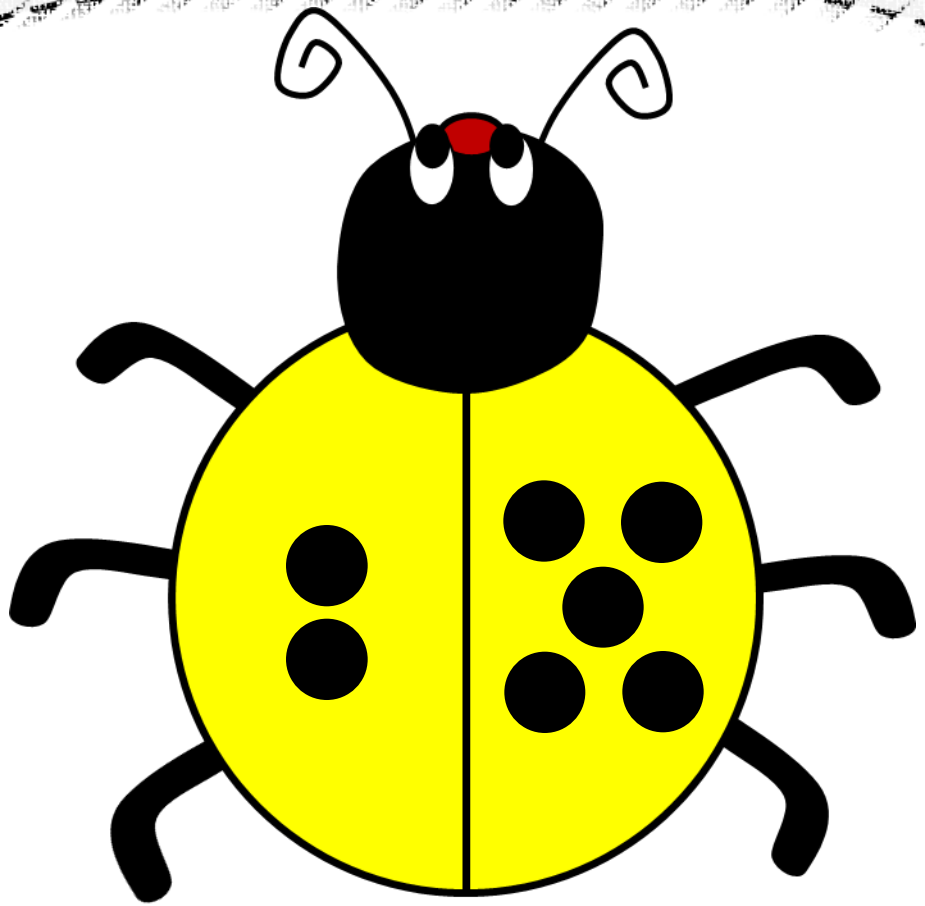

2 + 5 = 7

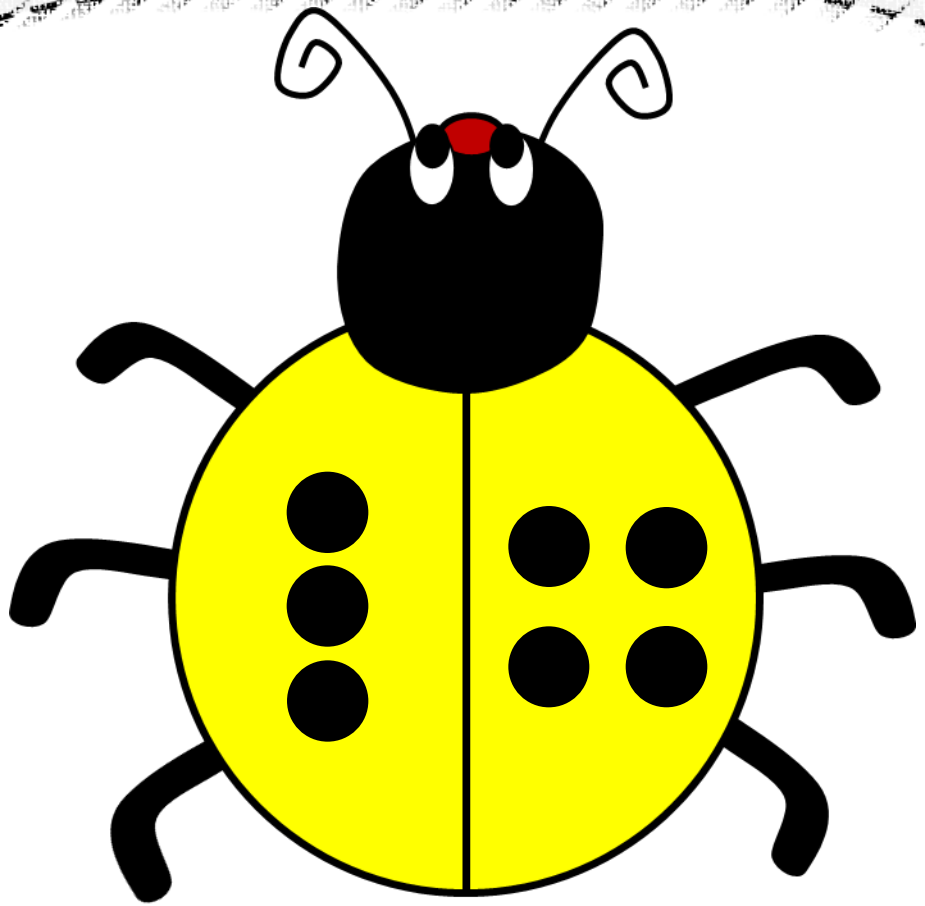

3 + 4 = 7

Teacher of Primary

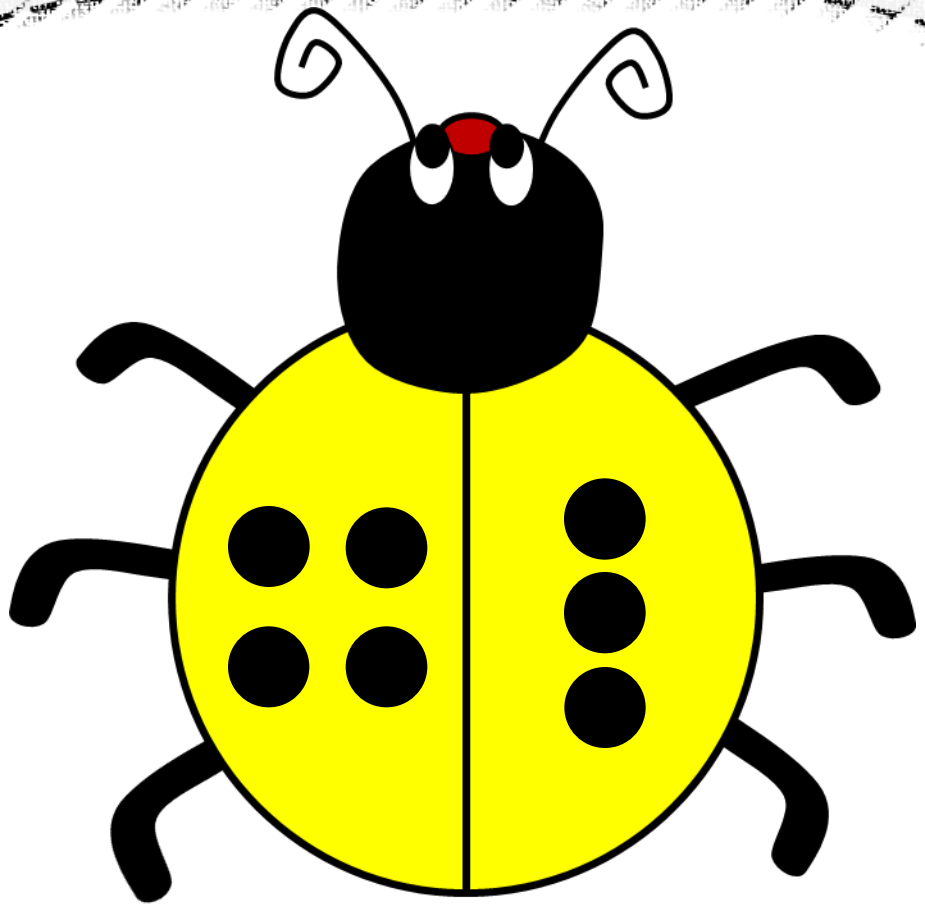

4 + 3 = 7

Teacher of Primary

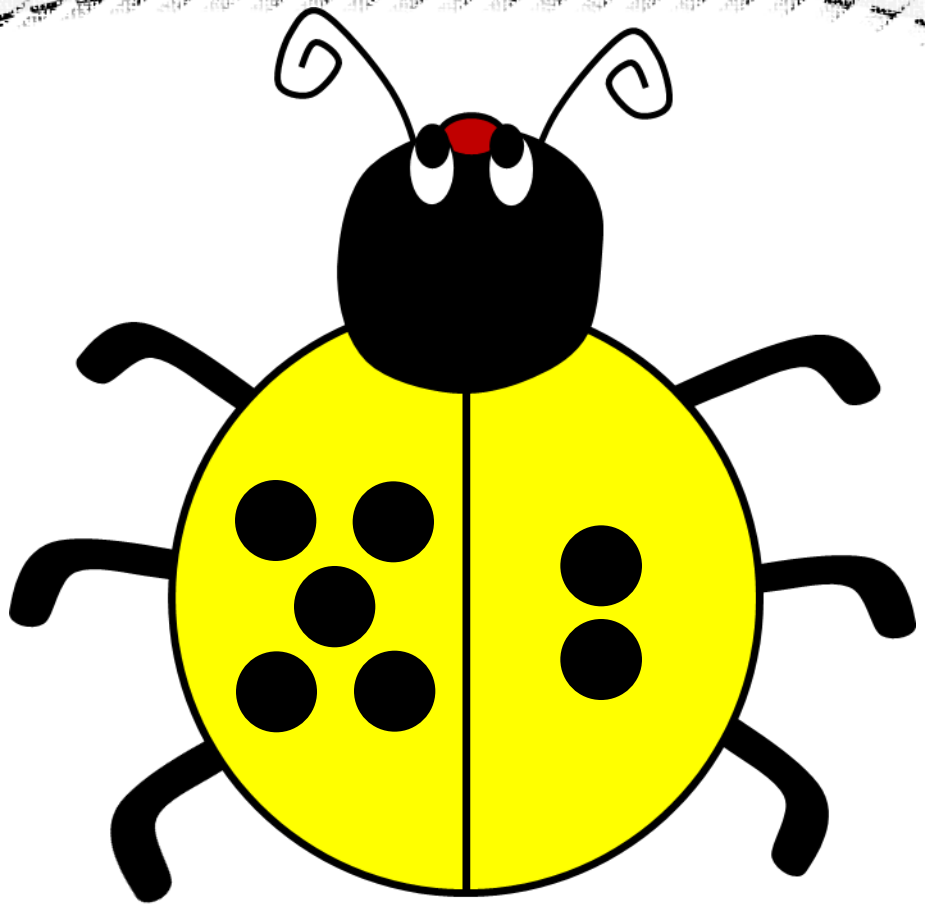

5 + 2 = 7

Teacher of Primary

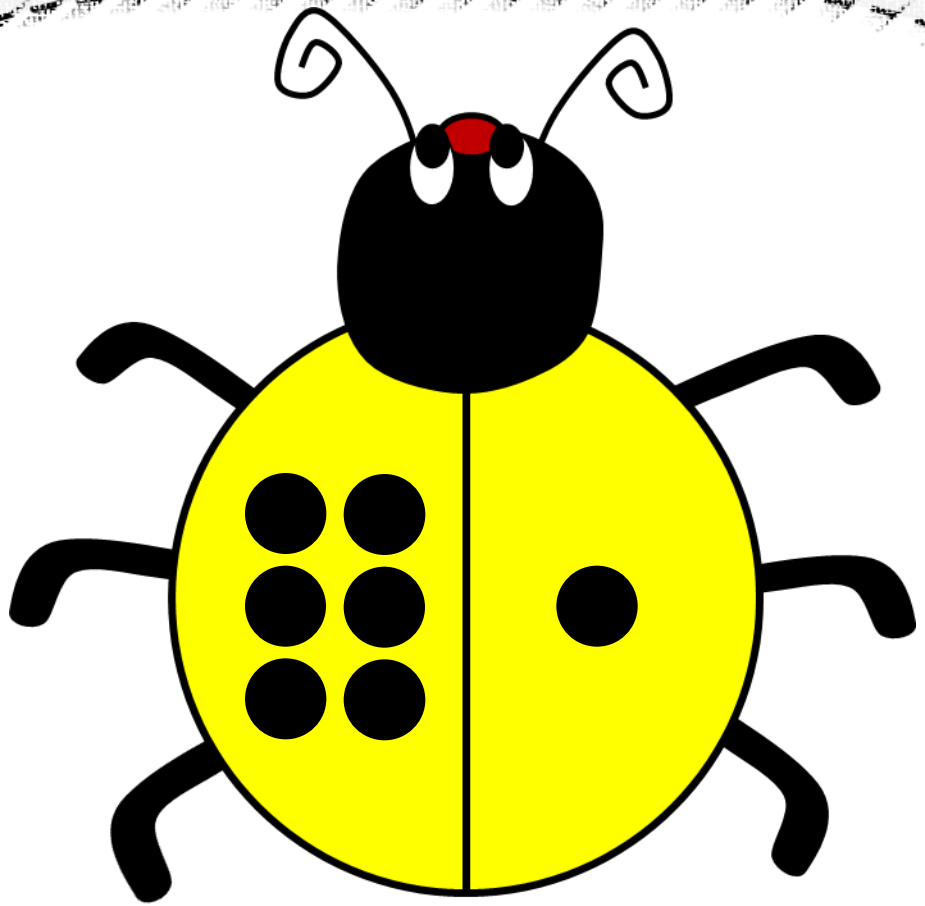

6 + 1 = 7

Teacher of Primary

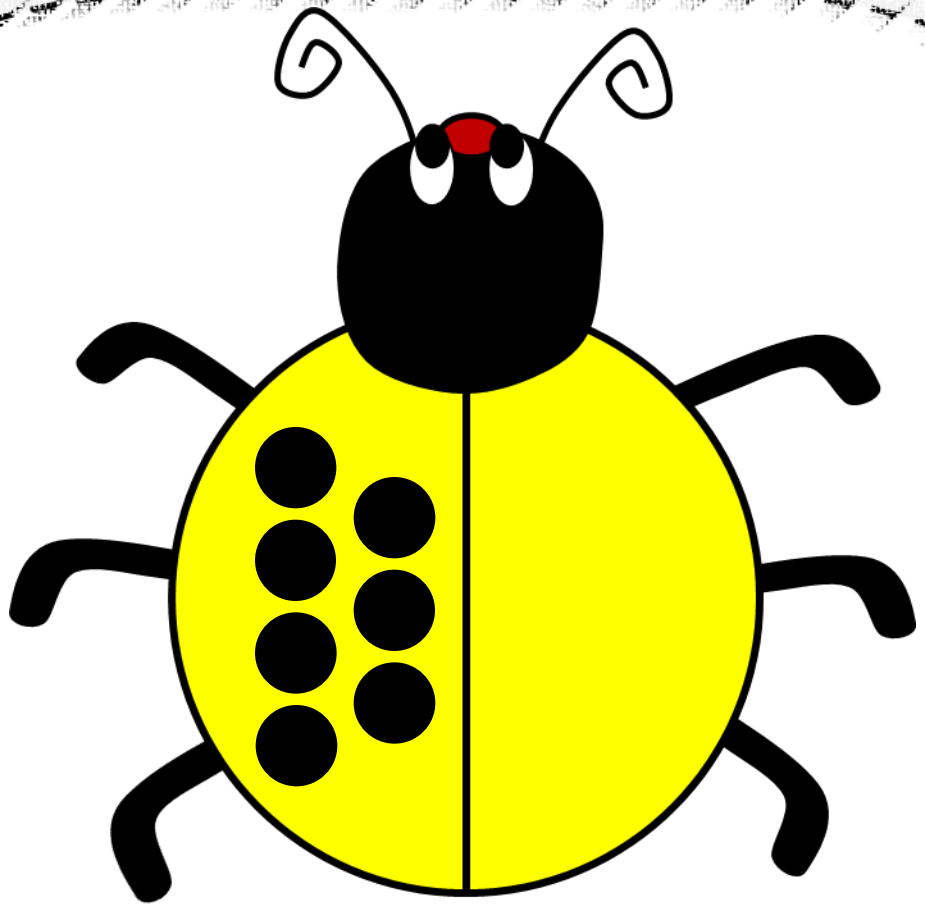

$$7 + 0 = 7$$

Teacher of Primary

The Story of 7

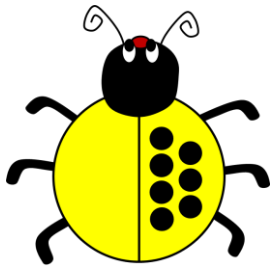

0 + 7 = 7

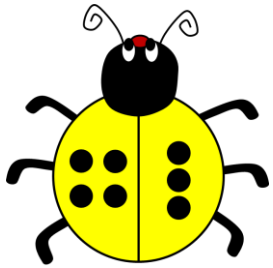

4 + 3 = 7

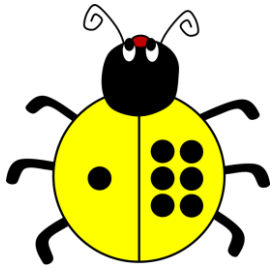

1 + 6 = 7

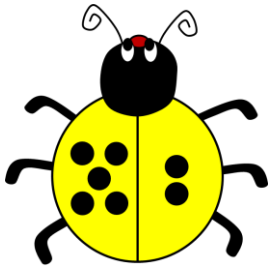

5 + 2 = 7

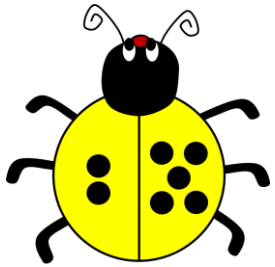

2 + 5 = 7

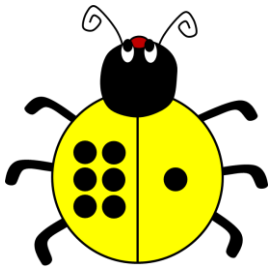

6 + 1 = 7

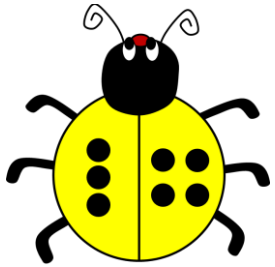

3 + 4 = 7

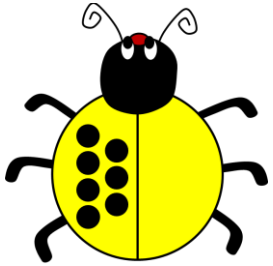

7 + 0 = 7

Can you tell the story of 7?

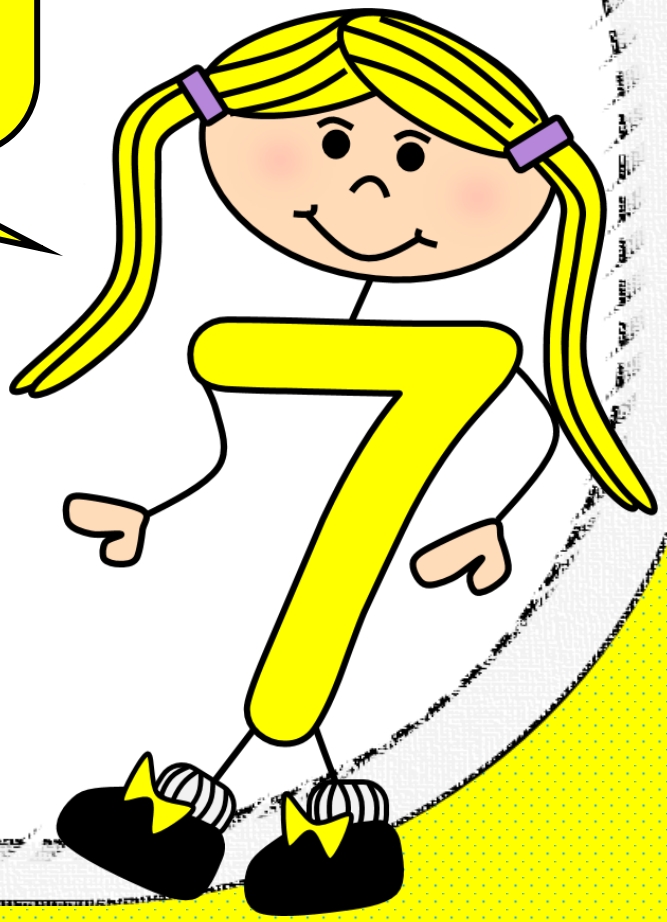

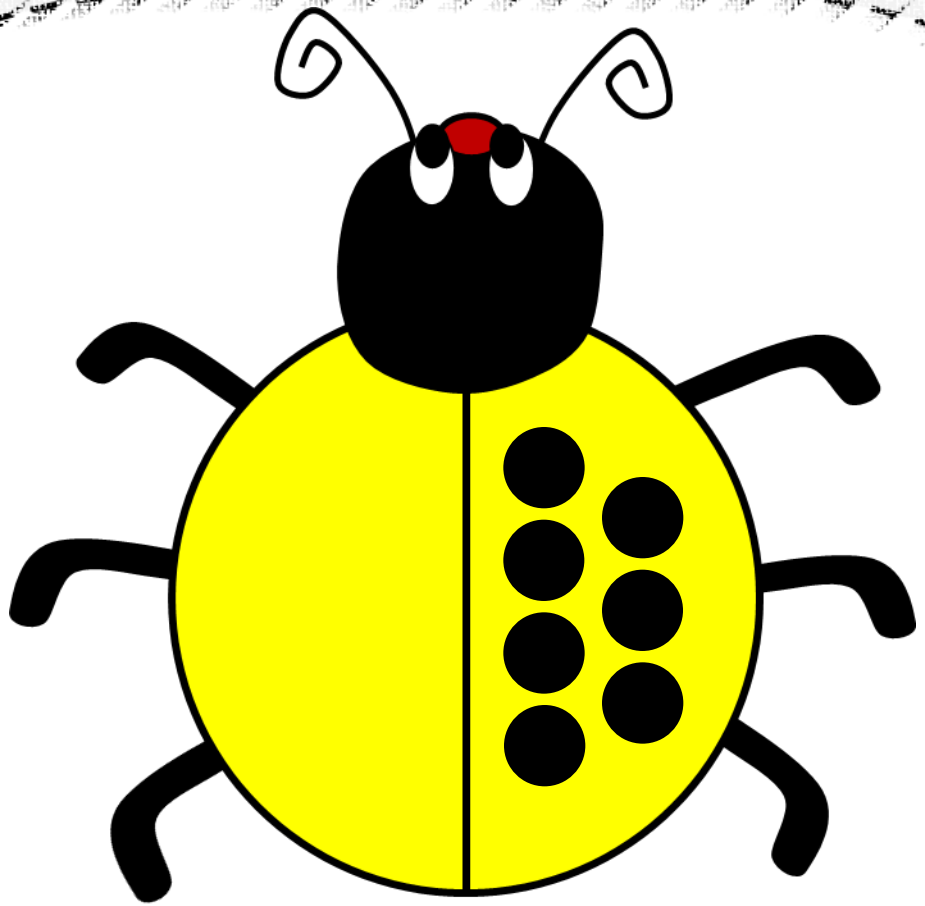

0 + Click here = 7

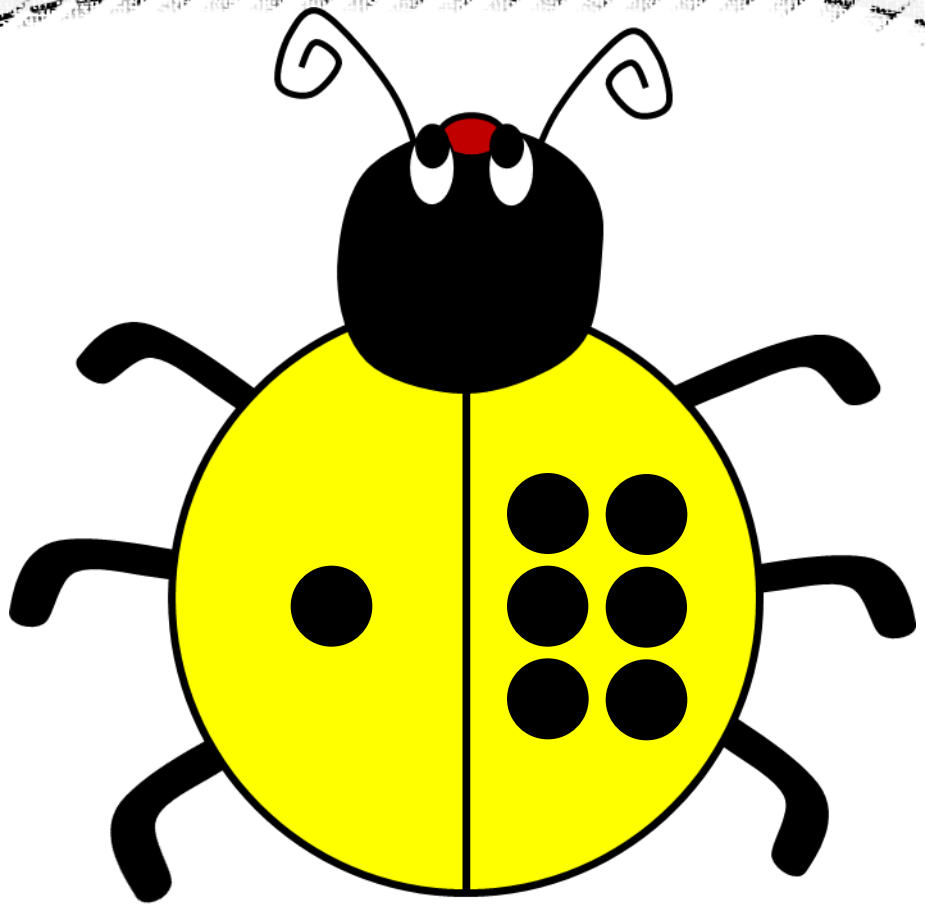

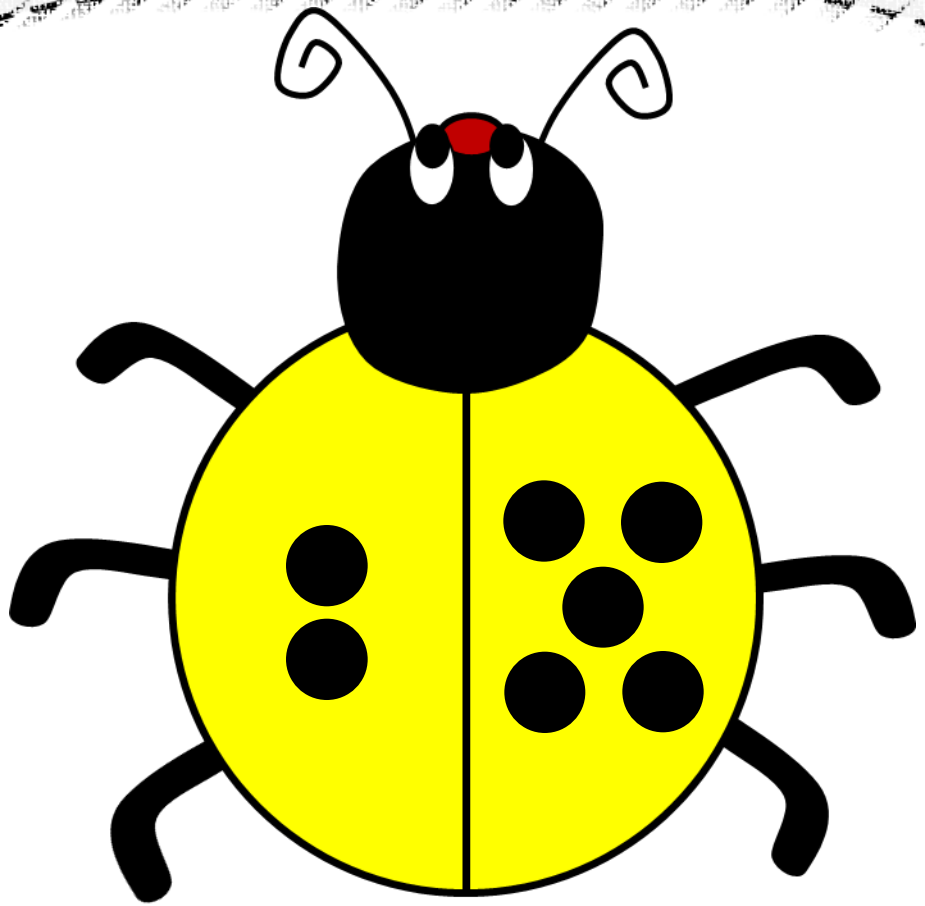

Click here

+ 6 = 7

2 + Click here = 7

Teacher of Primary

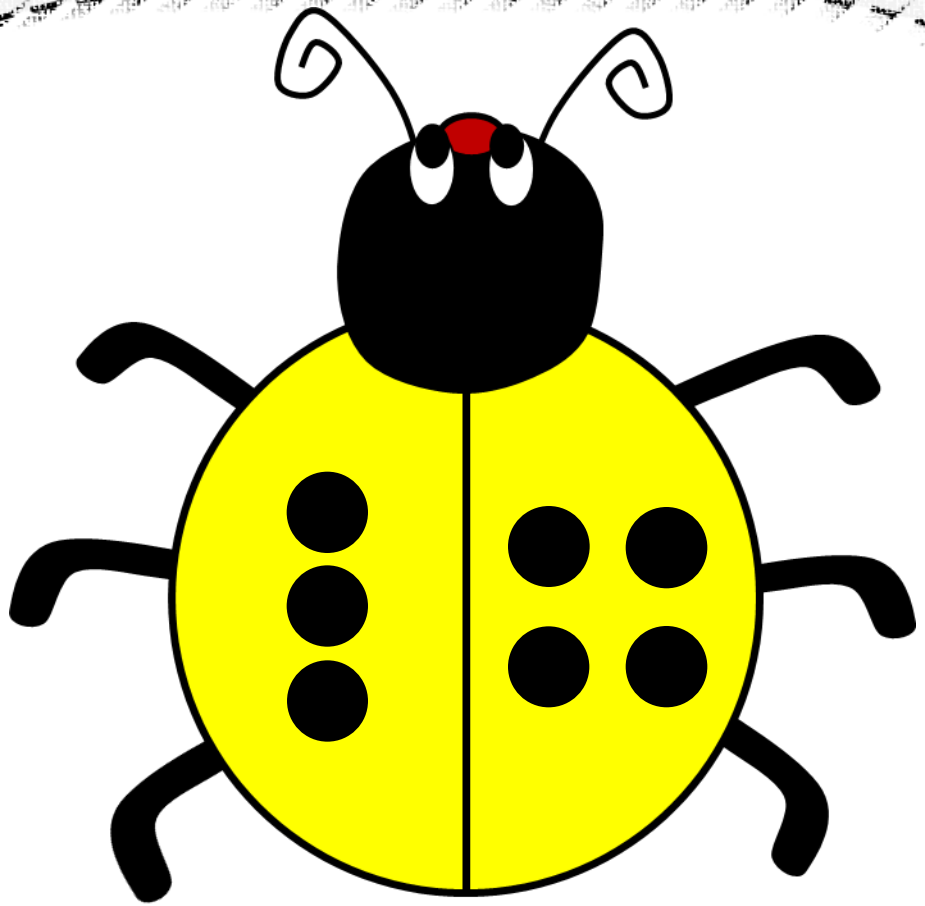

Click here

+ 4 = 7

Teacher of Primary

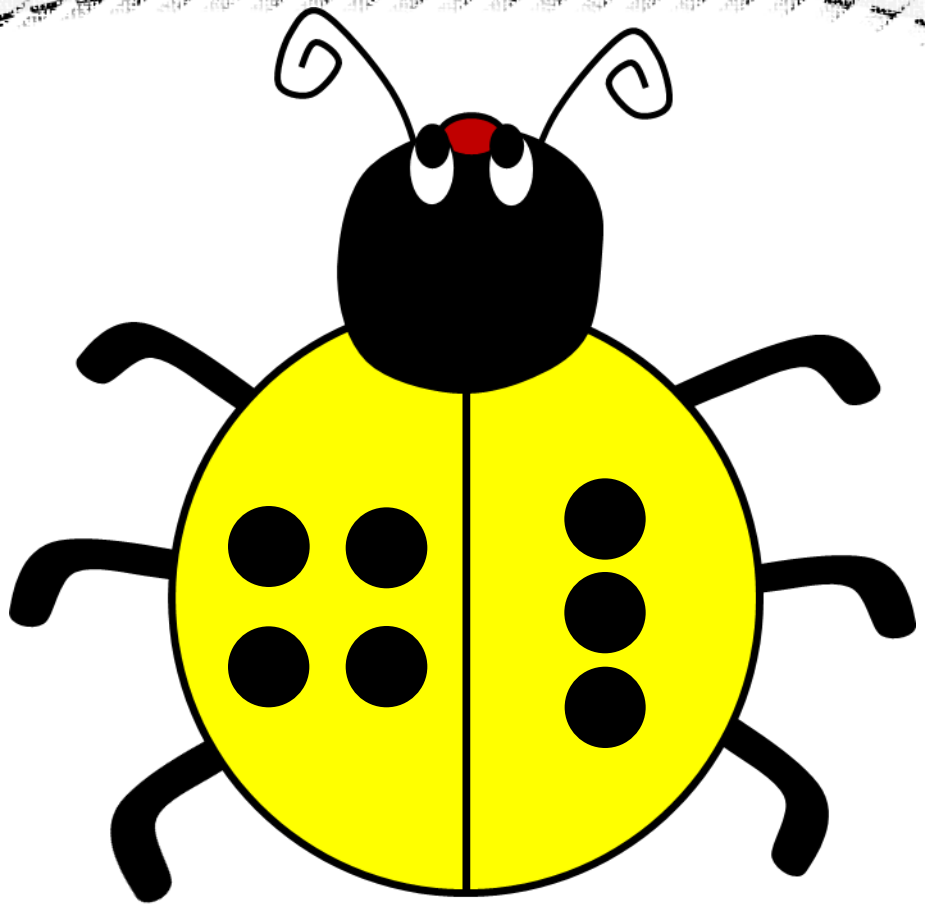

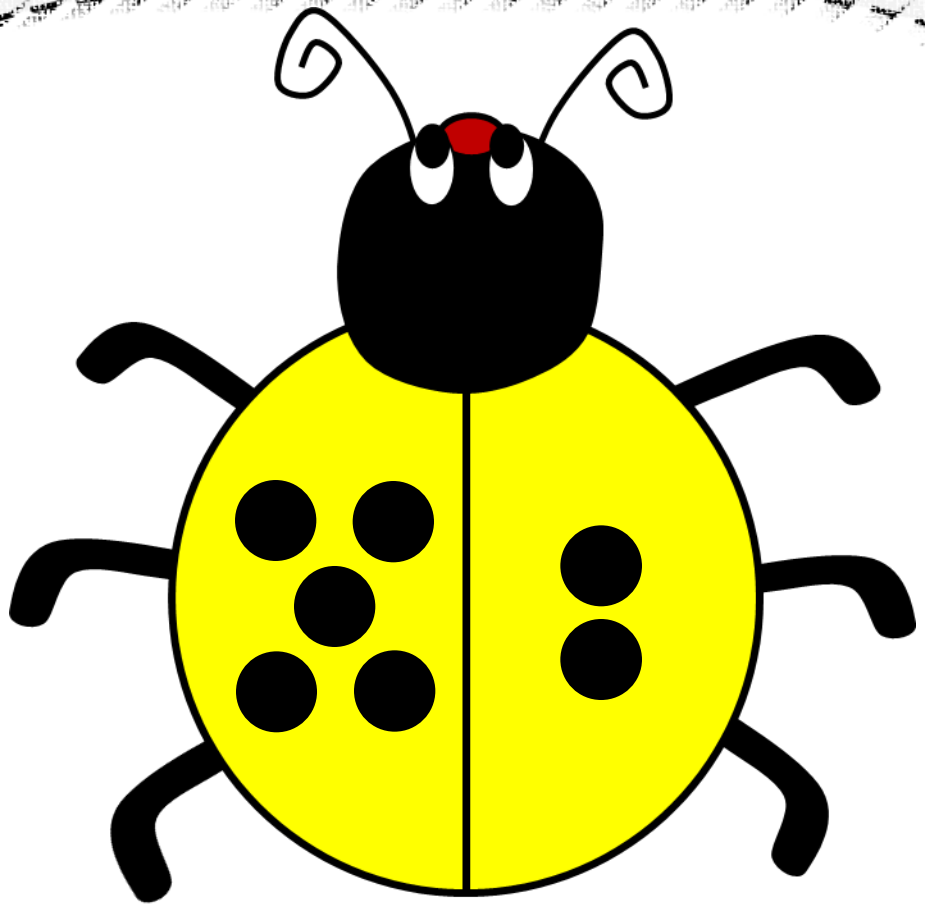

Click here

+ 3 = 7

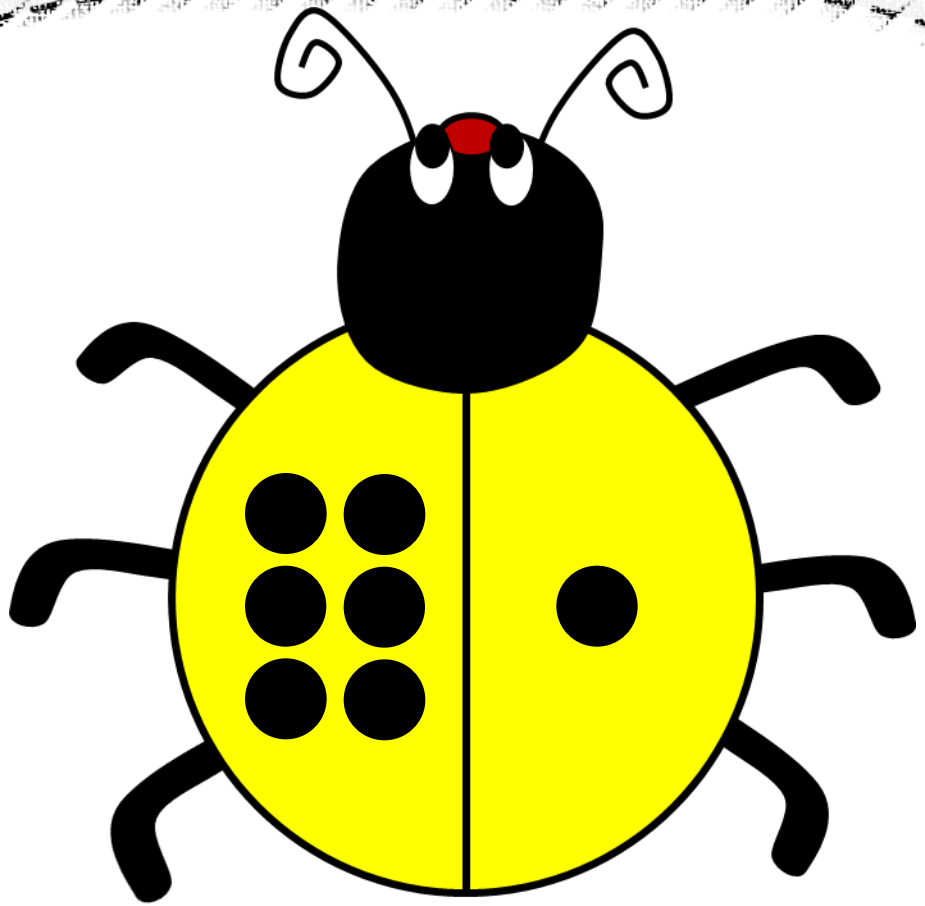

5 + Click here = 7

Teacher of Primary

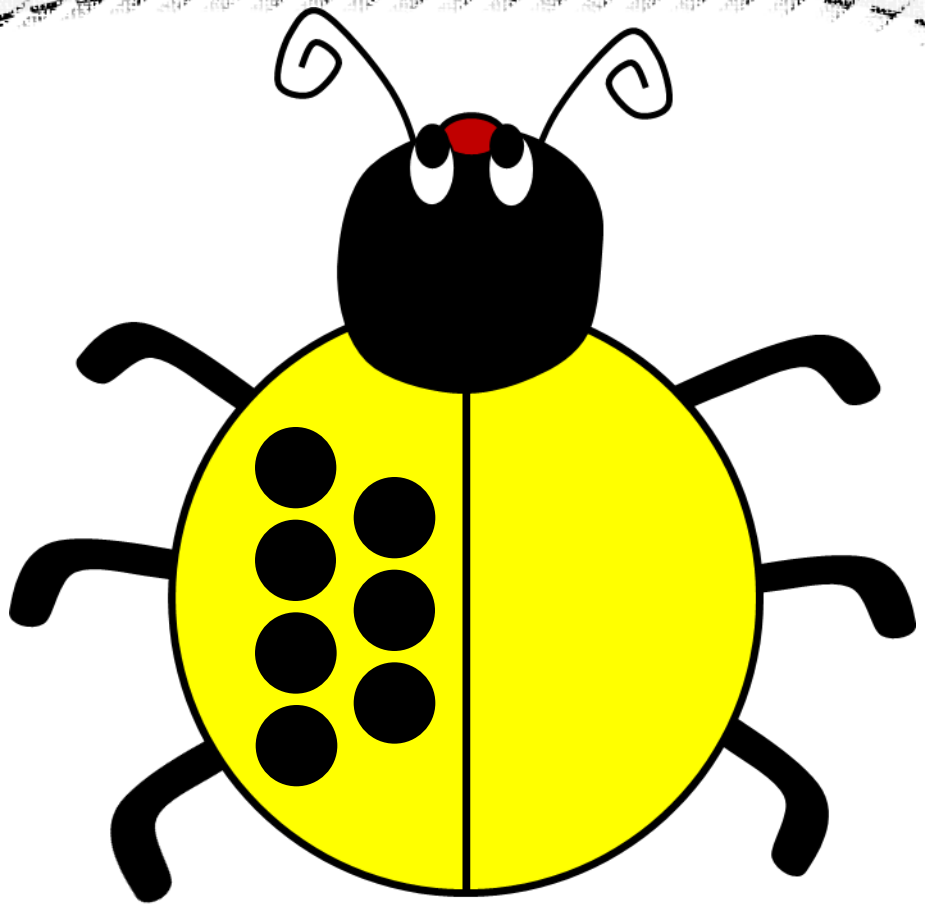

Click here

+ 1 = 7

7 + Click here = 7

Teacher of Primary

Quick Fire Round

Answer the quick fire questions on the following slides. You have 5 seconds to name the missing number in the addition sum before you are timed out. Good luck!

Time Out!

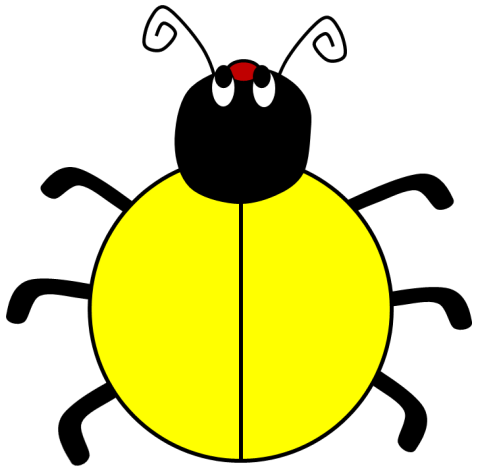

0 + □ = 7

Click here

Teacher of Primary

Time Out!

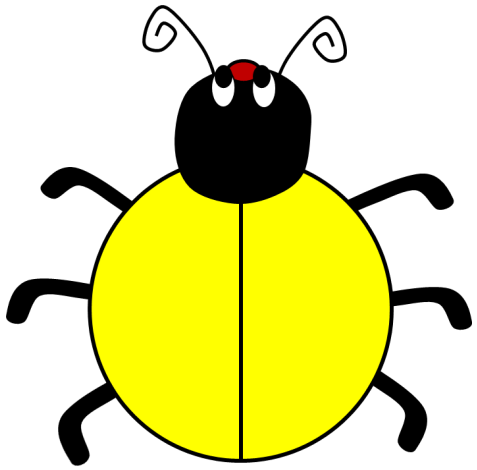

$$2 + \square = 7$$

Click here

Time Out!

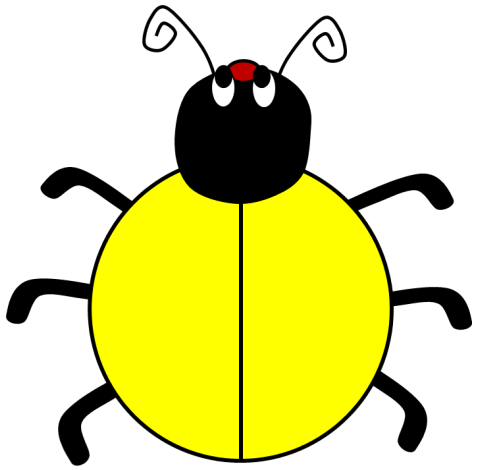

$$6 + \square = 7$$

Click here

Time Out!

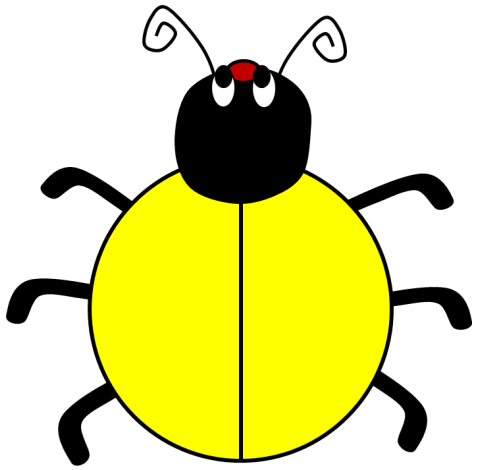

$$4 + \square = 7$$

Click here

Time Out!

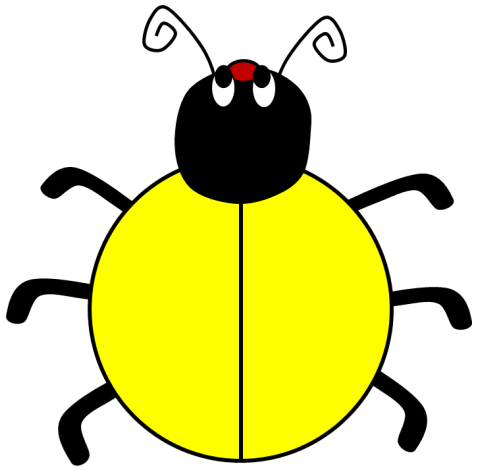

$$1 + \square = 7$$

Click here

Time Out!

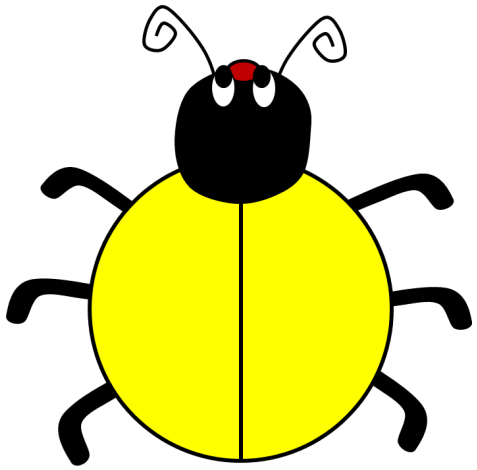

$5 + \square = 7$

Click here

Time Out!

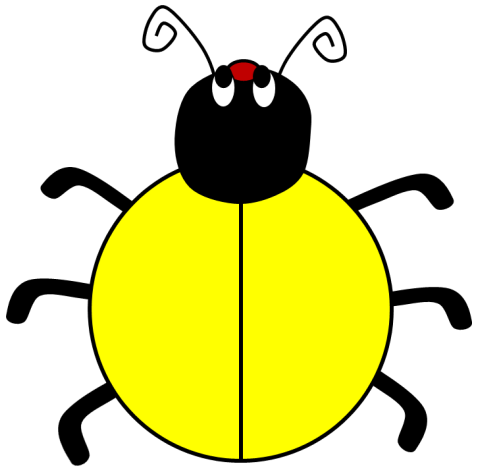

$$7 + \square = 7$$

Click here

Time Out!

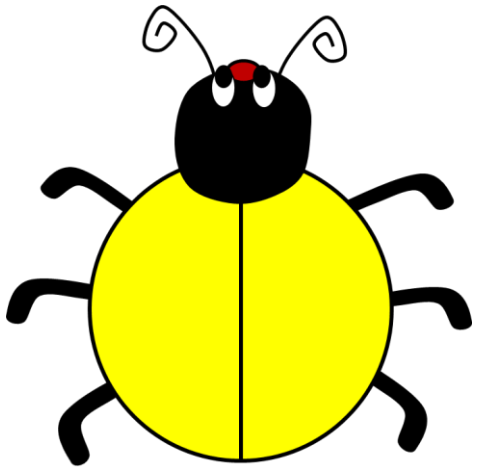

$$3 + \square = 7$$

Click here

Number Bonds for 7 Worksheet

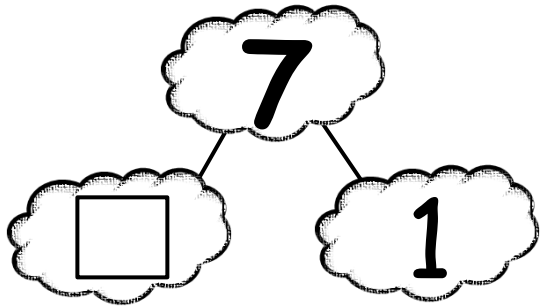

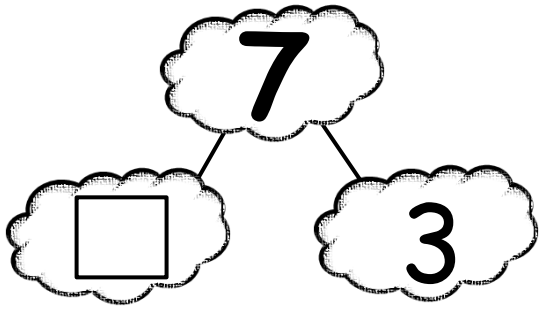

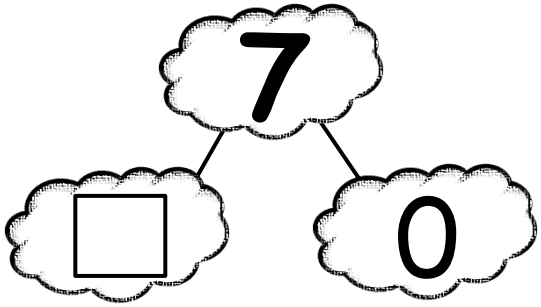

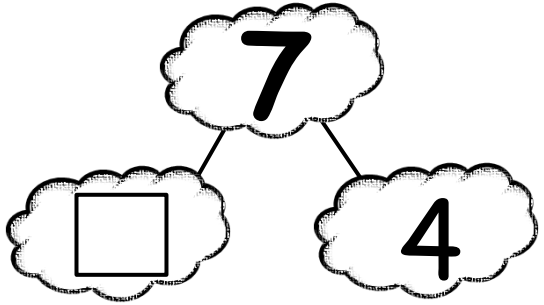

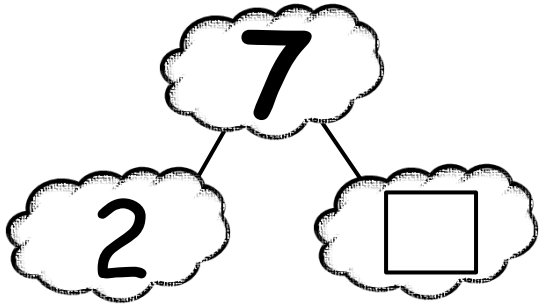

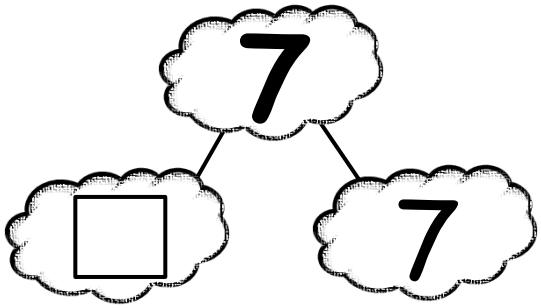

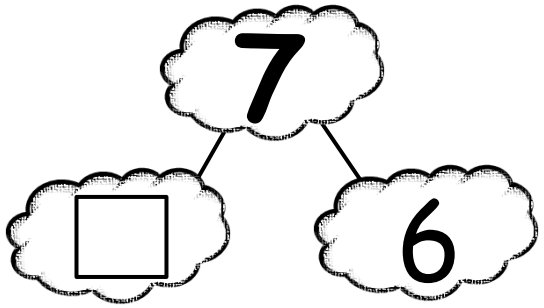

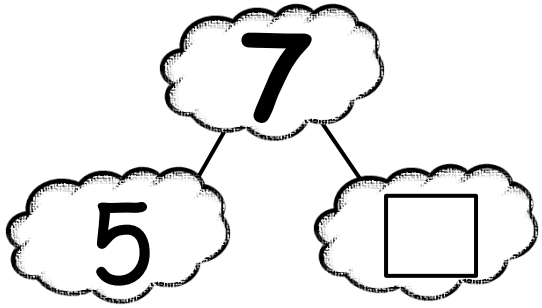

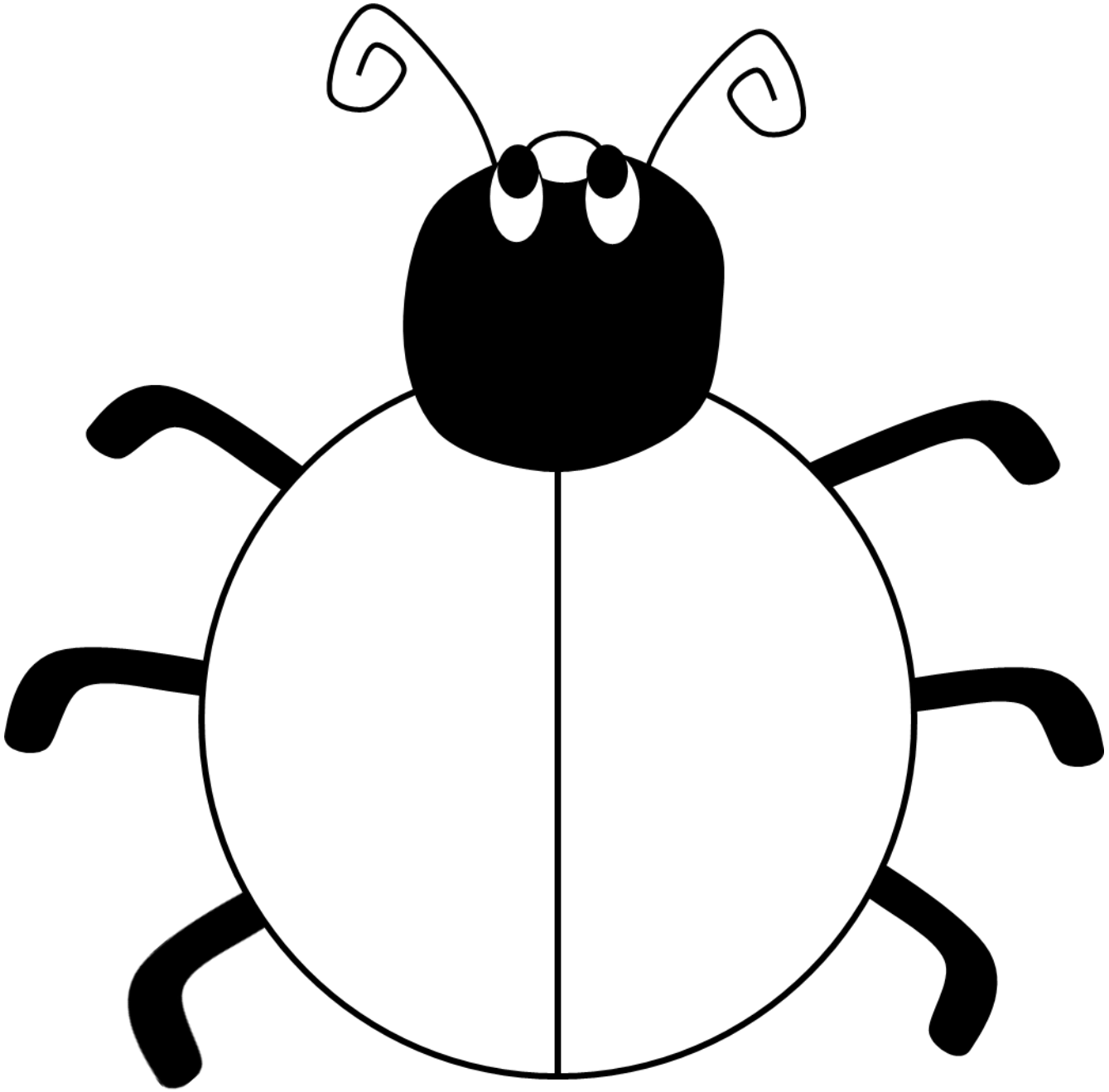

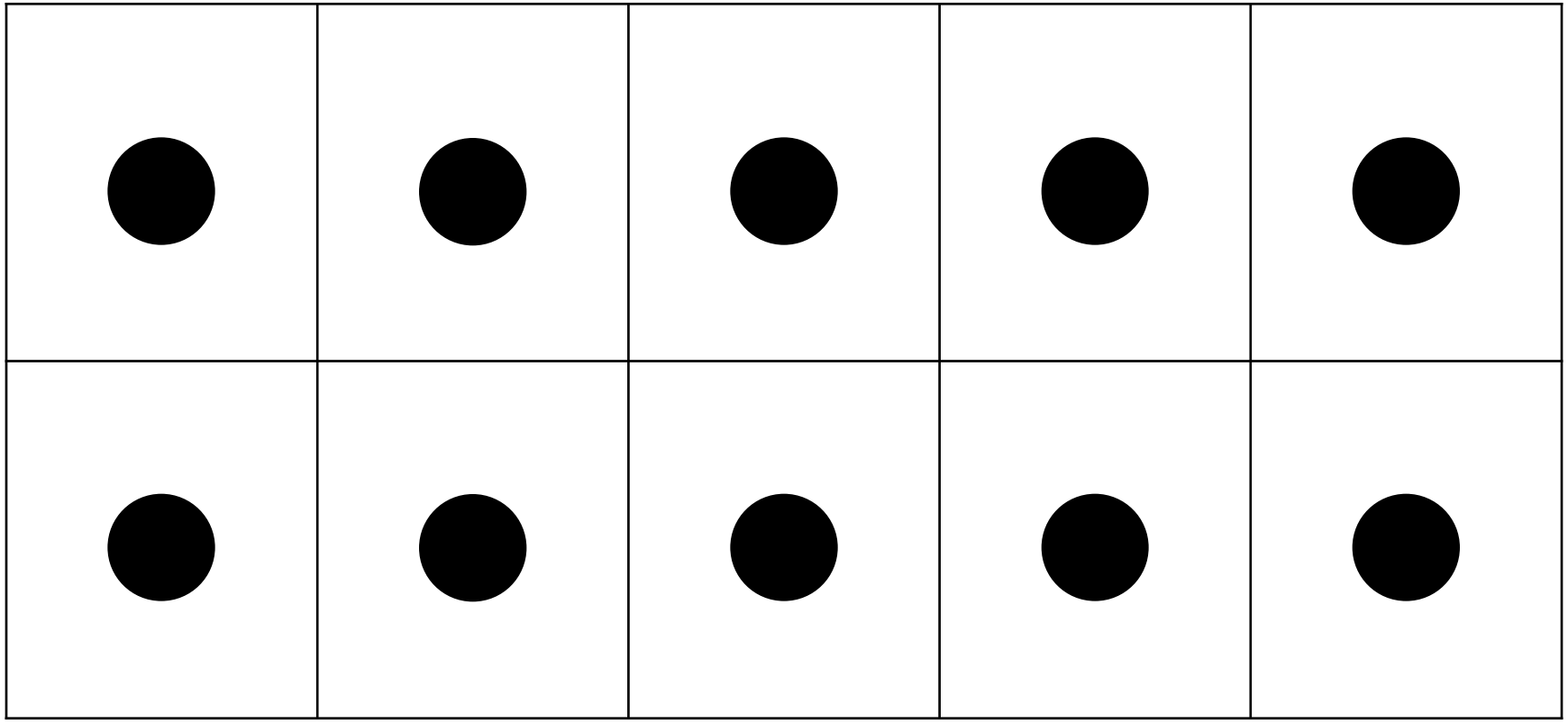

Complete the number bonds for 7 by filling in the missing numbers.

The Story of 7

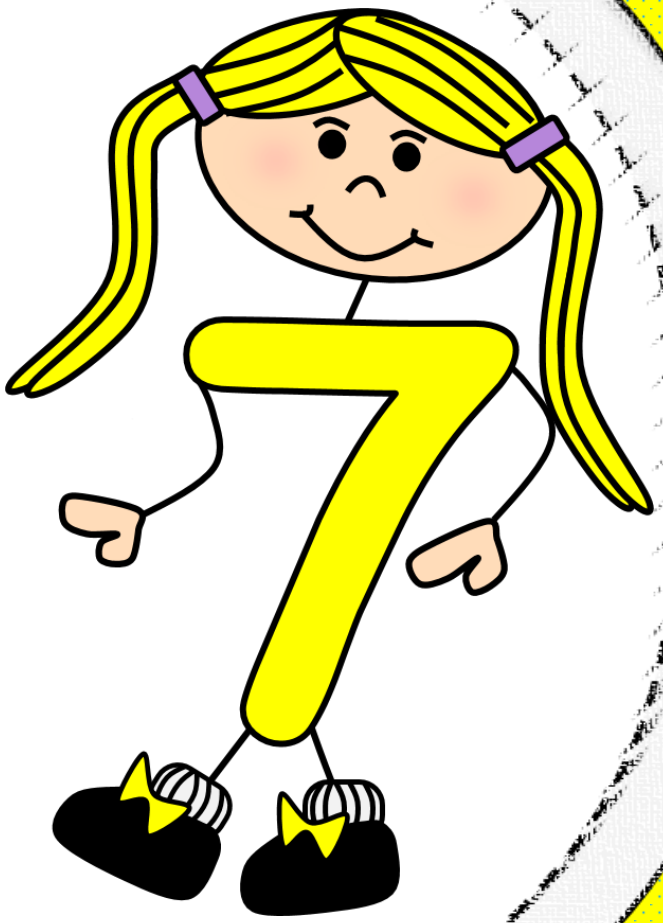

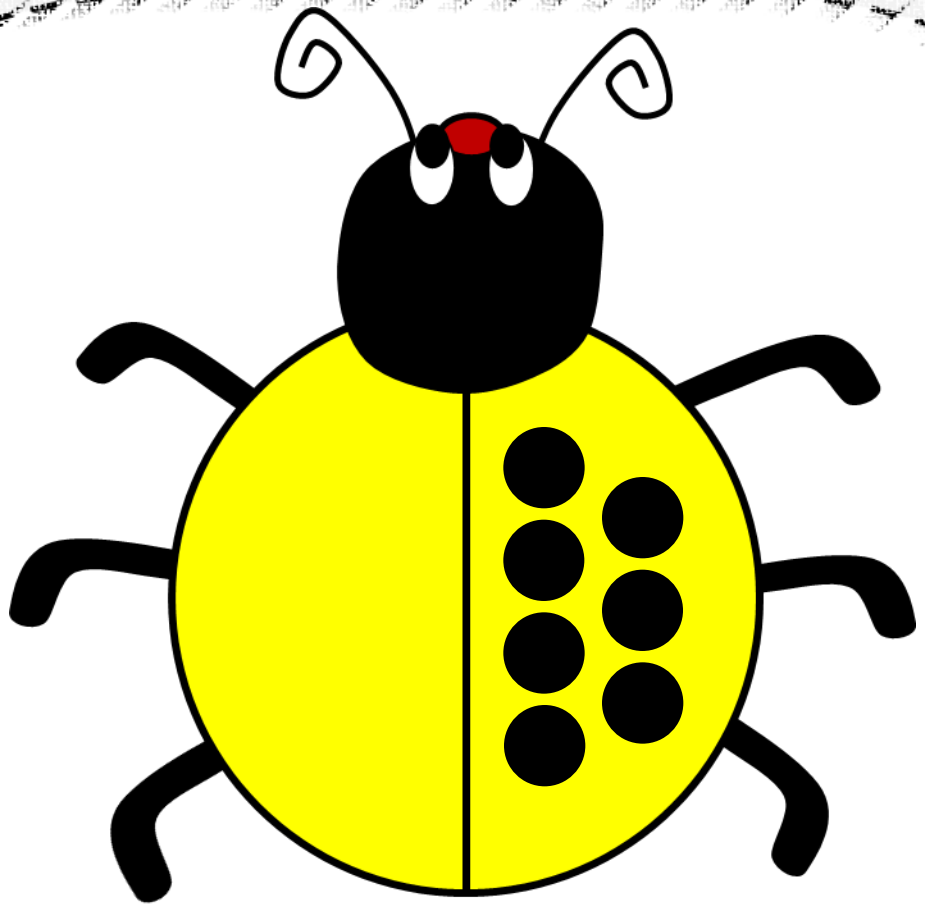

0 + 7 = 7

Teacher of Primary

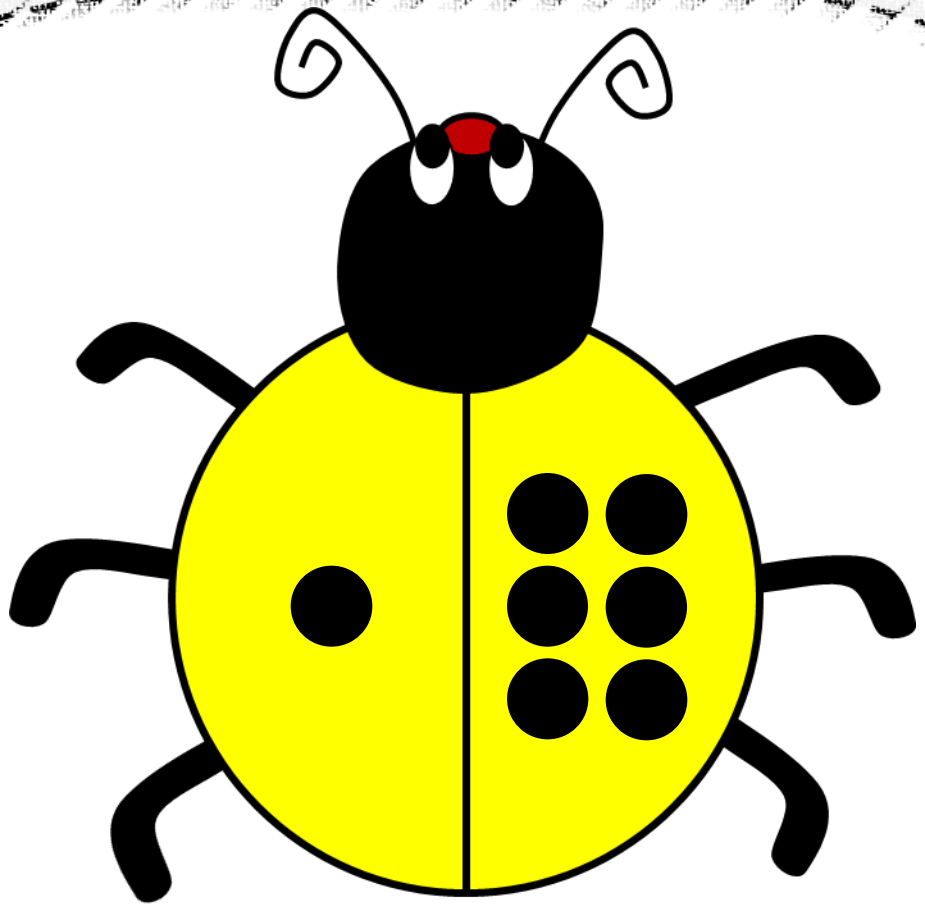

1 + 6 = 7

Teacher of Primary

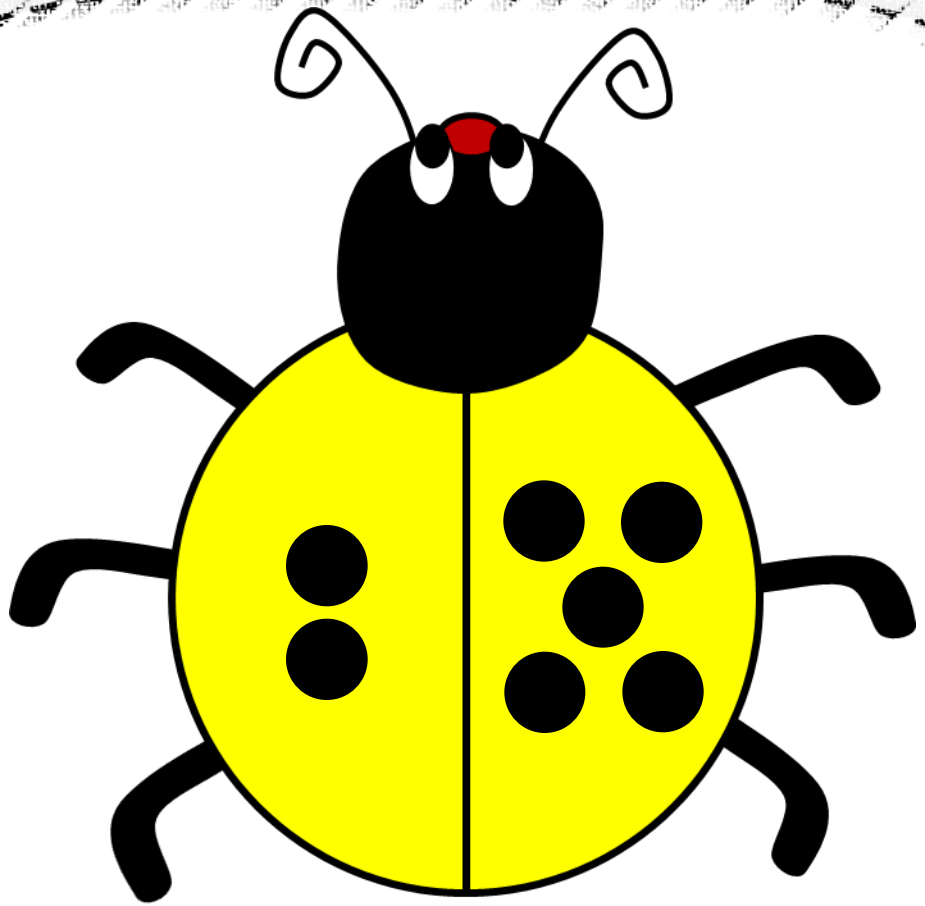

2 + 5 = 7

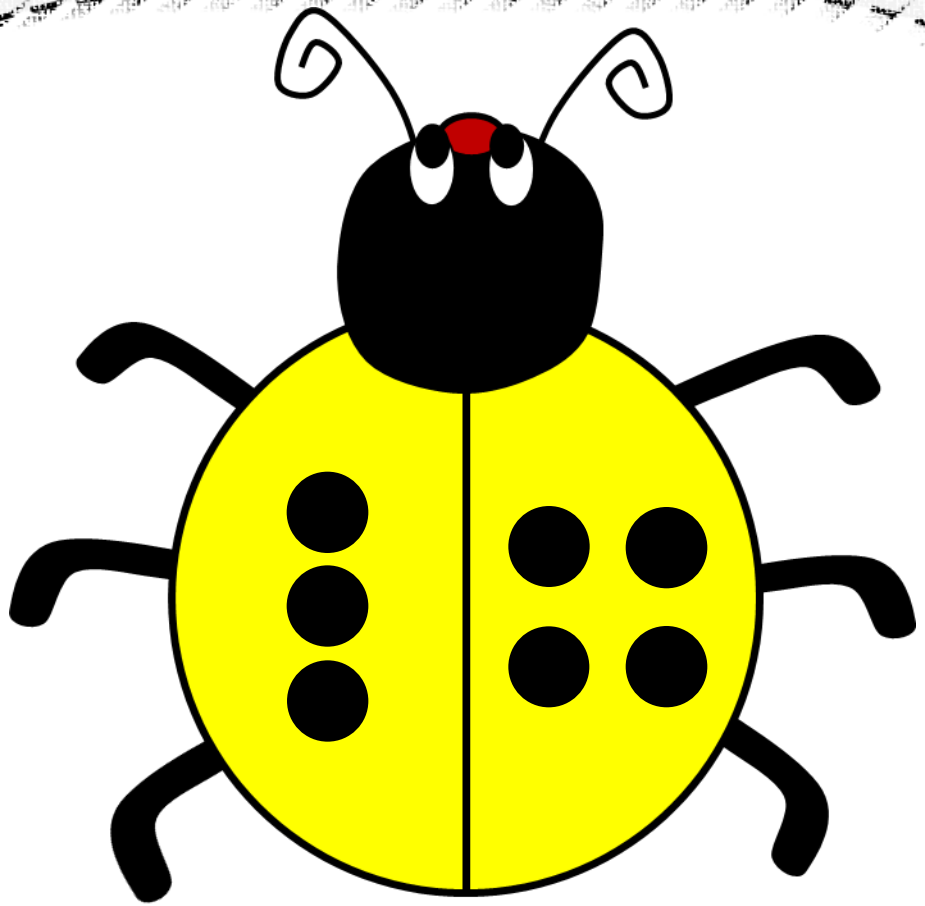

3 + 4 = 7

Teacher of Primary

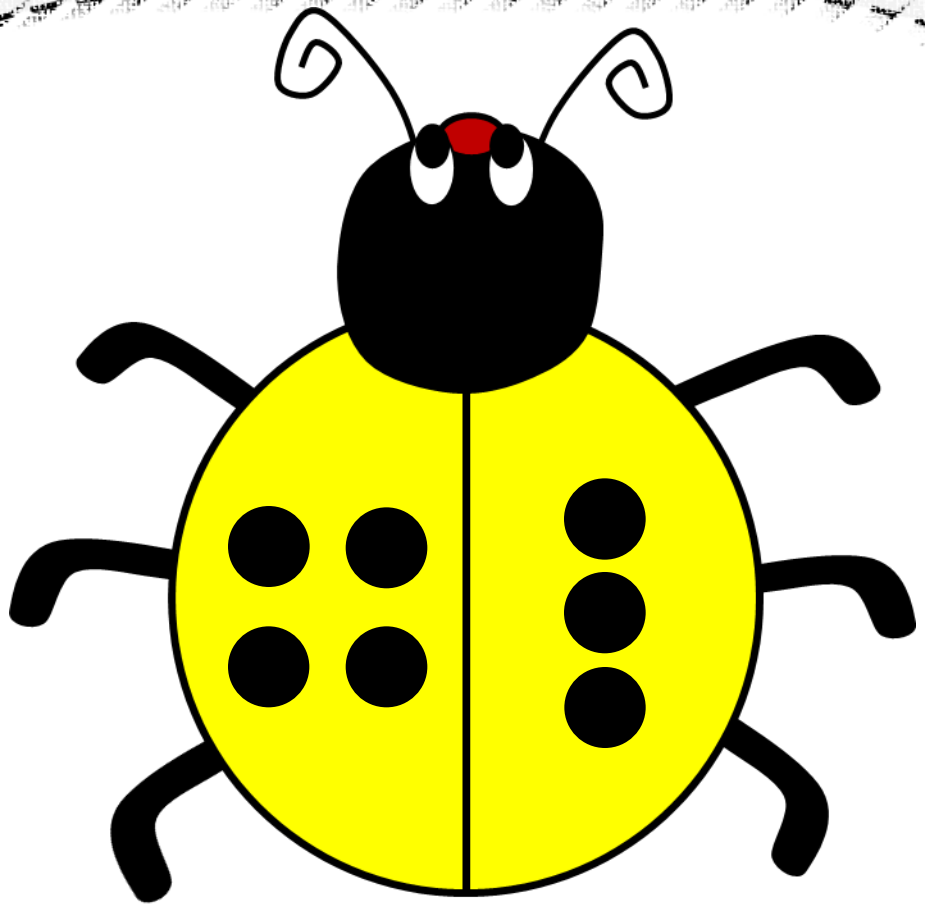

4 + 3 = 7

Teacher of Primary

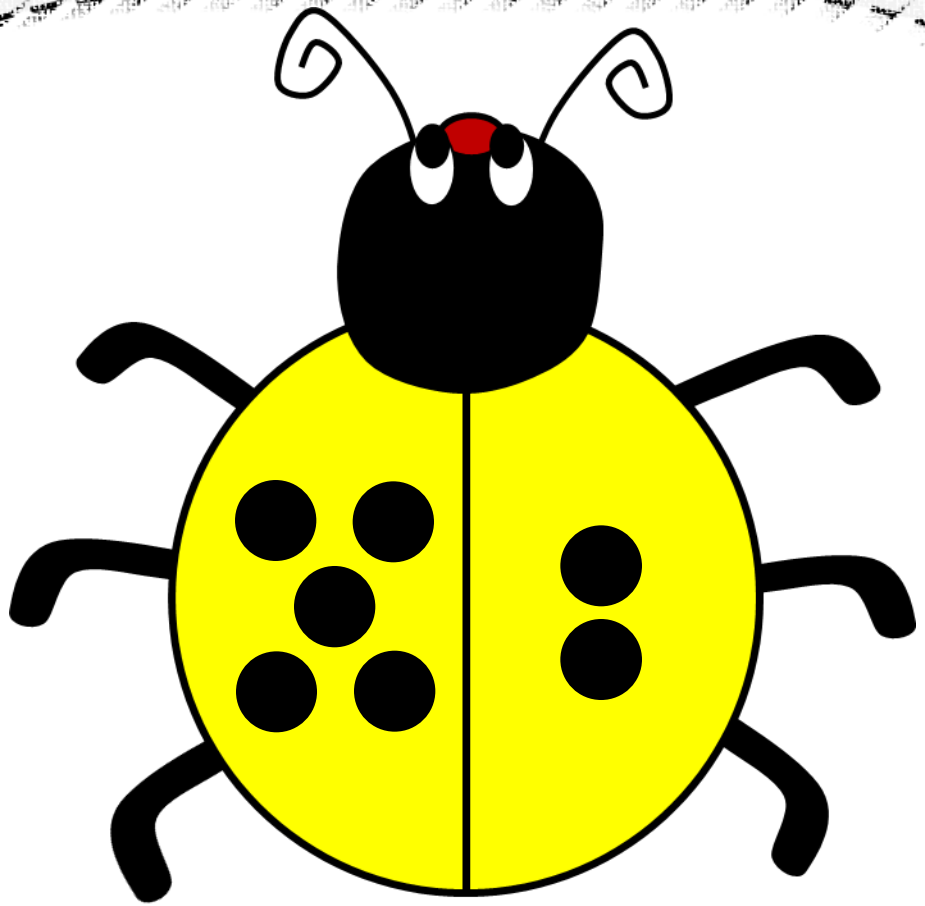

5 + 2 = 7

Teacher of Primary

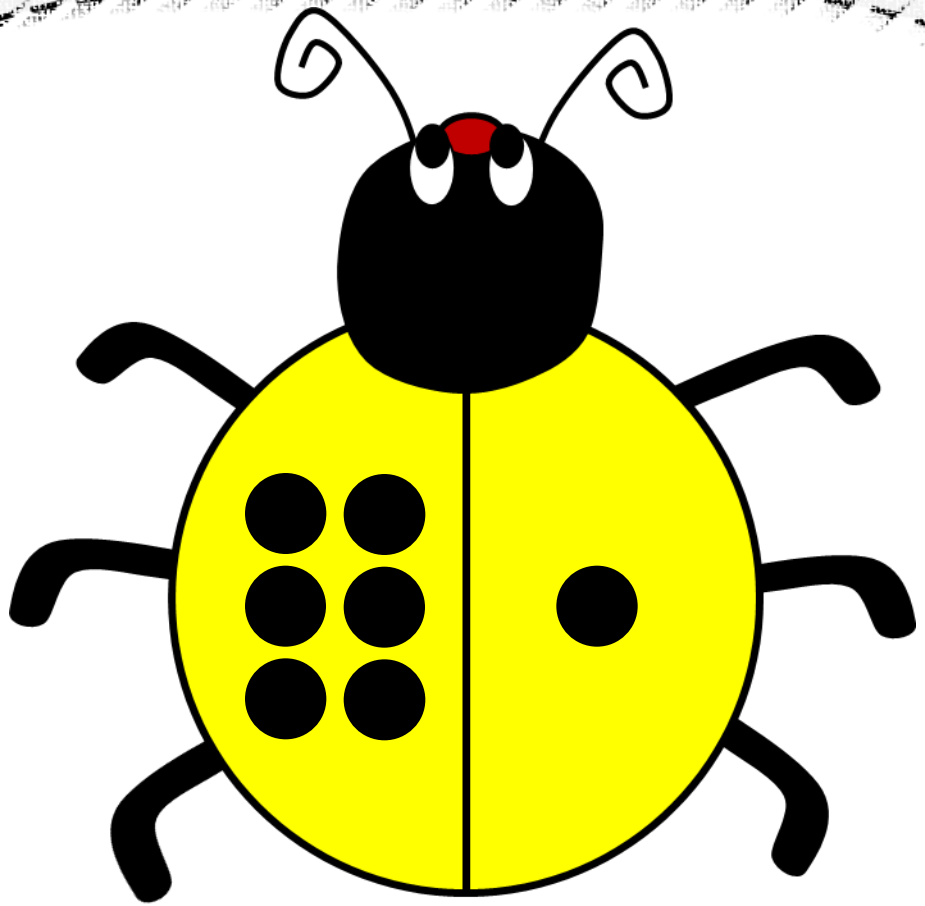

6 + 1 = 7

Teacher of Primary

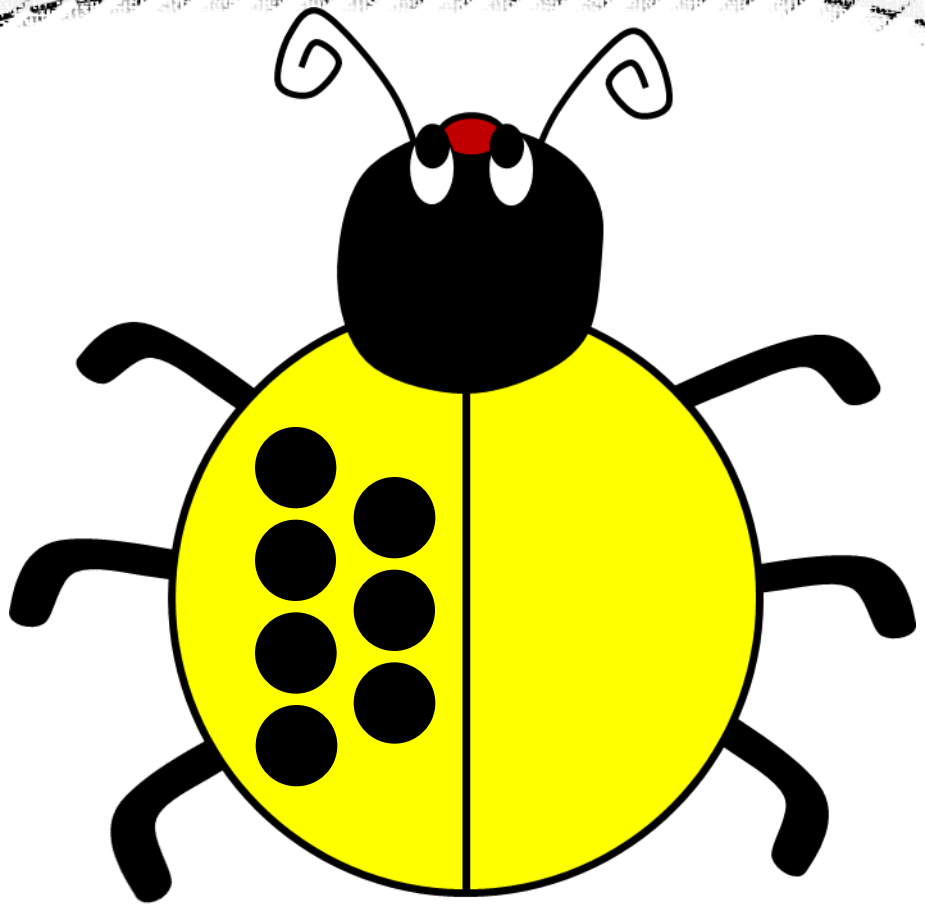

$$7 + 0 = 7$$

Teacher of Primary

Teacher of PRIMARY

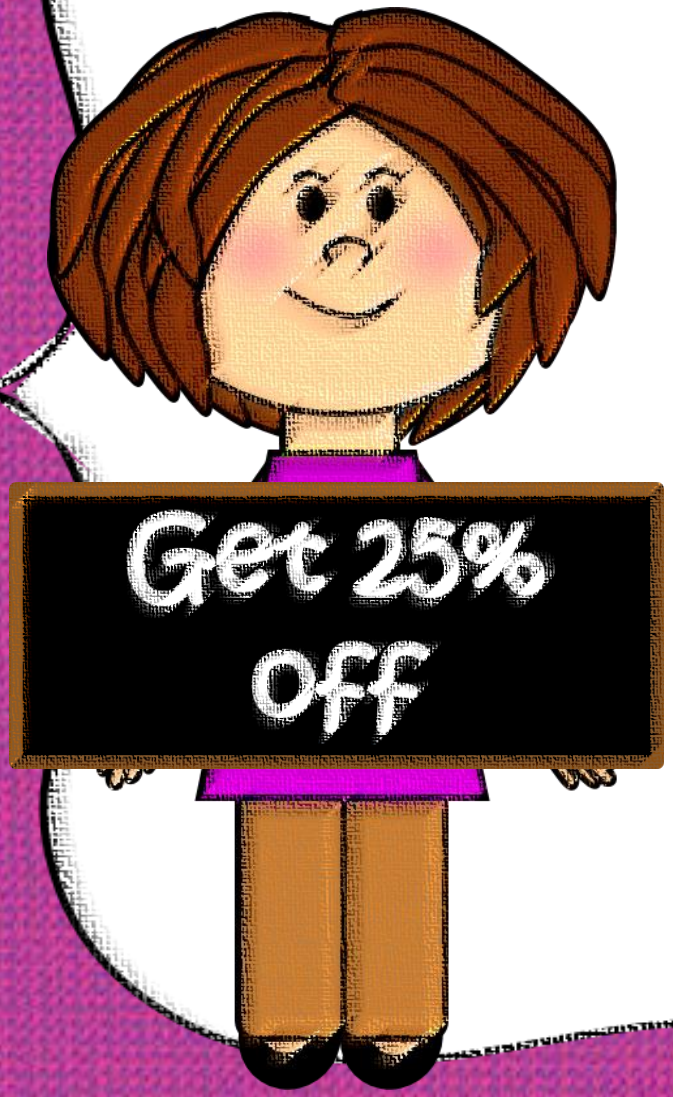

If you have enjoyed using this resource take advantage of our 25% discount on all resources by clicking on the image opposite!

The Story of 7

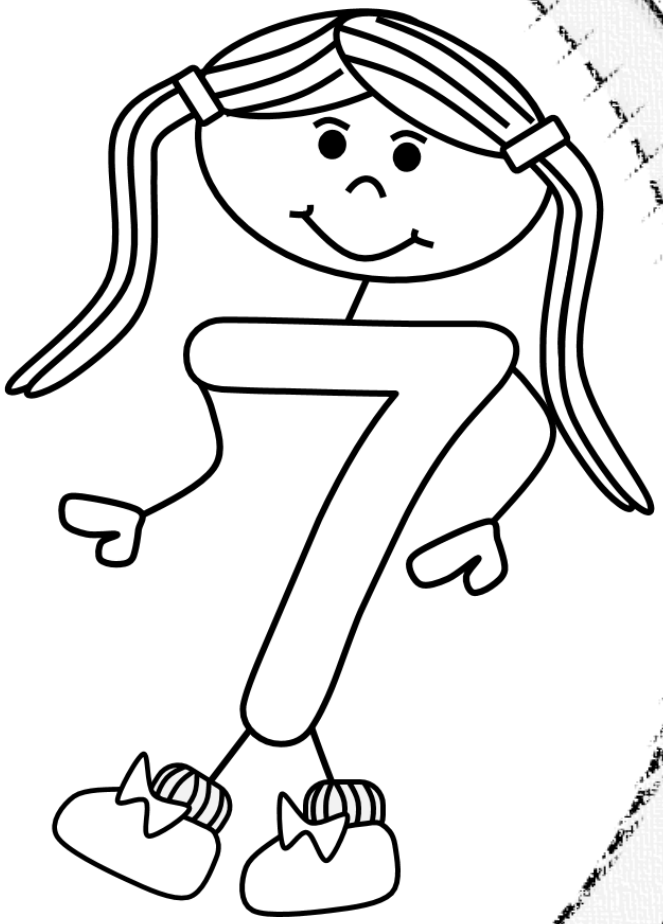

Teacher of Primary

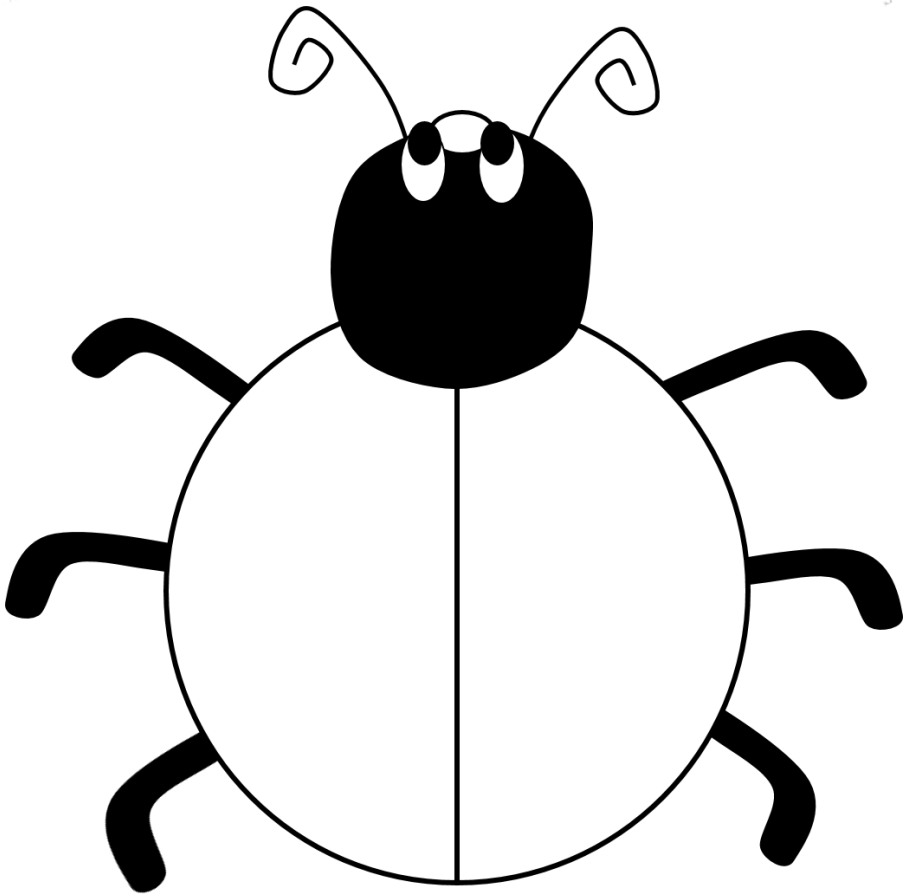

□ + □ = 7

Teacher of Primary