Number Bonds

The Story of 6

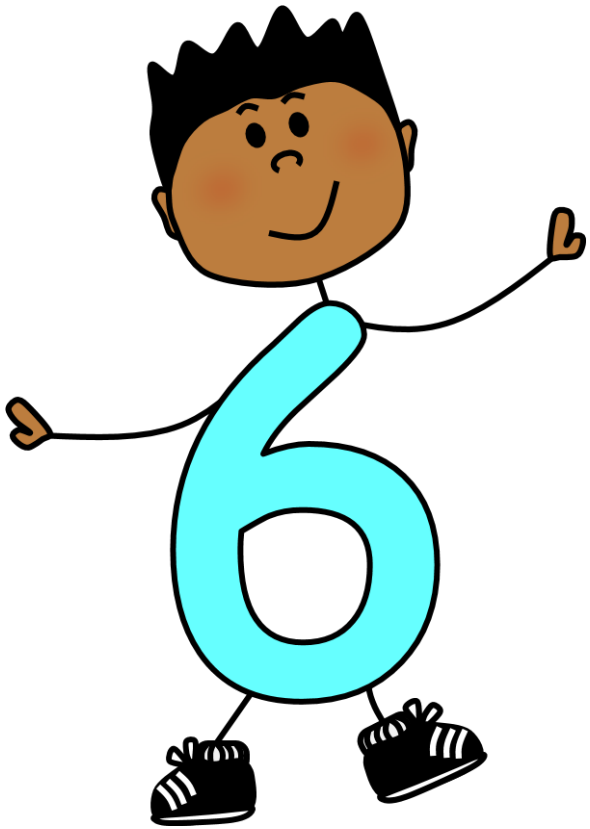

Teacher of PRIMARY

What are we learning?

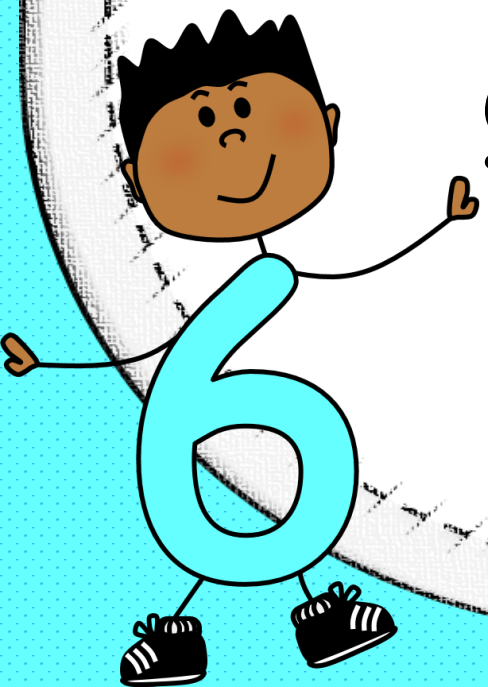

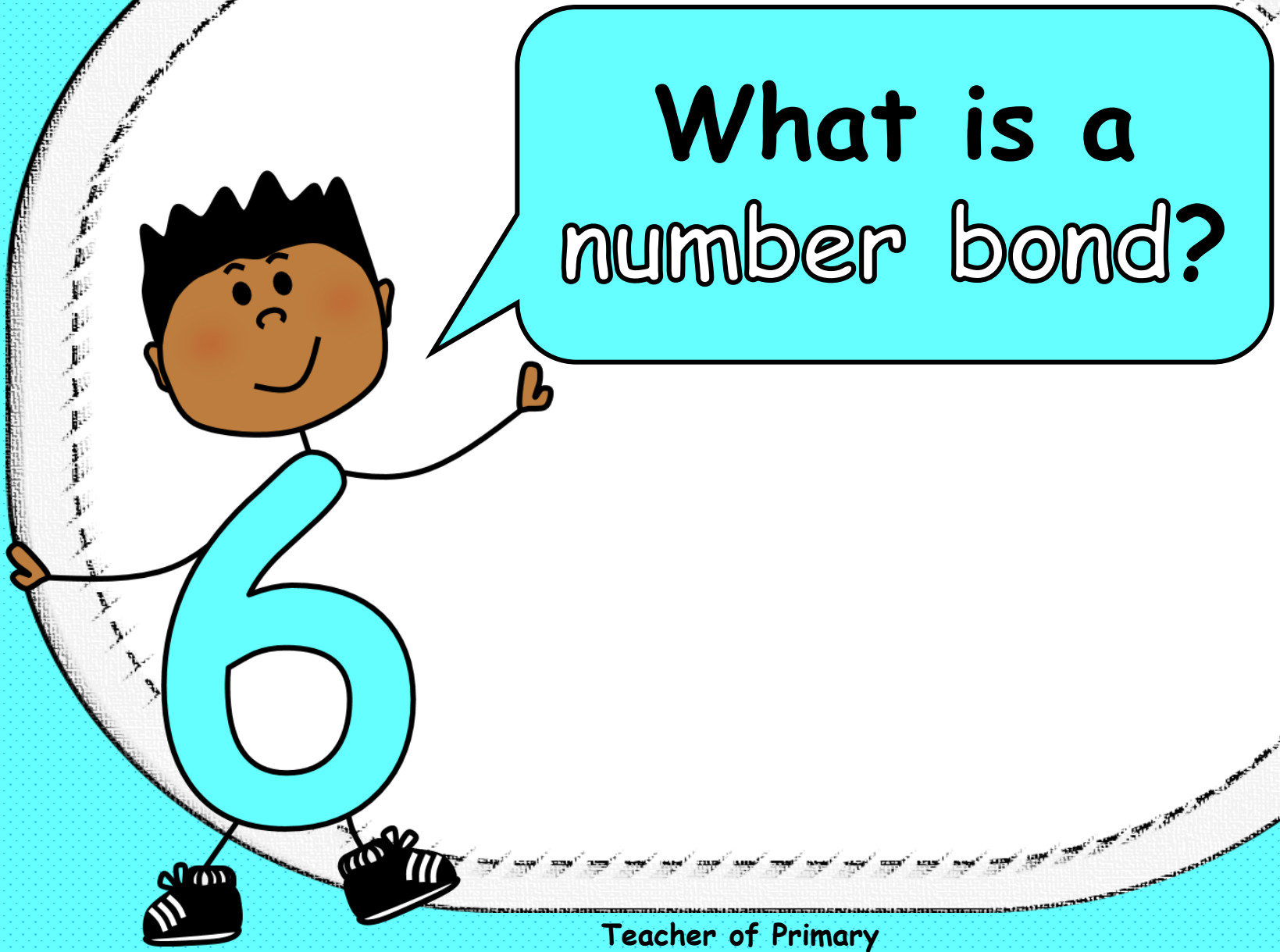

Today we are going to look at the number bonds for 6.

What is a number bond?

A number bond is a pair of numbers that add up to another number…

4 + 2 = 6

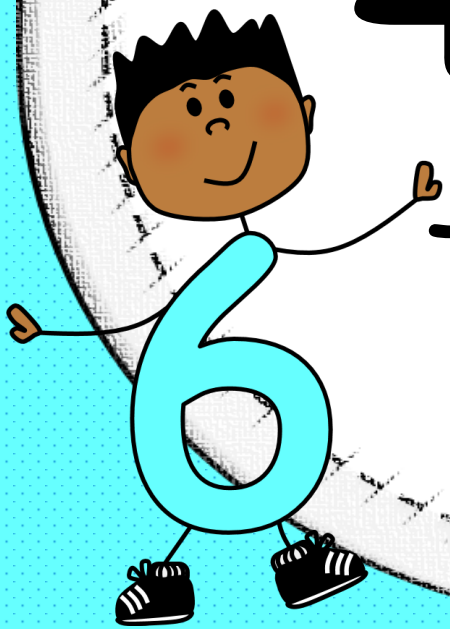

This sum is one of the number bonds for 6.

The Story of 6

Number bonds for 6 are all the different ways you make 6 when adding two numbers together. Let's take a closer look at all the number bonds for 6.

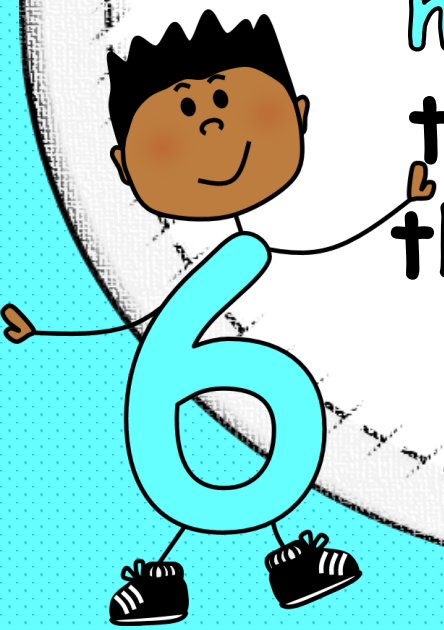

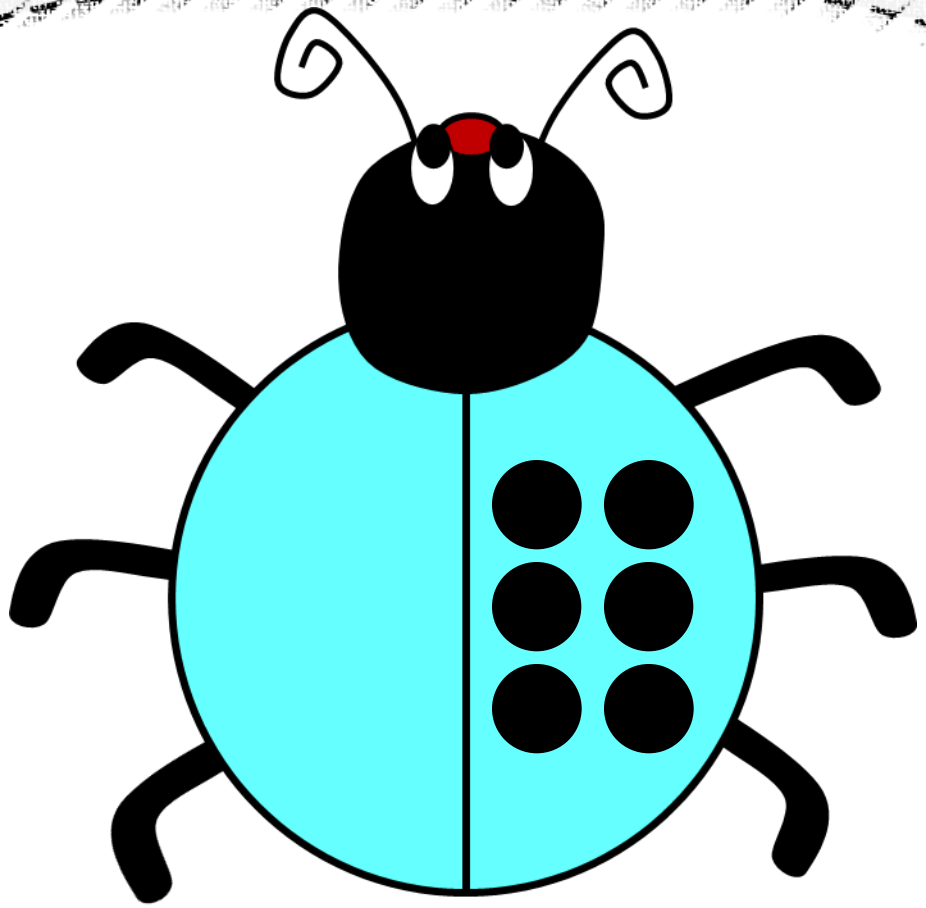

0 + 6 = 6

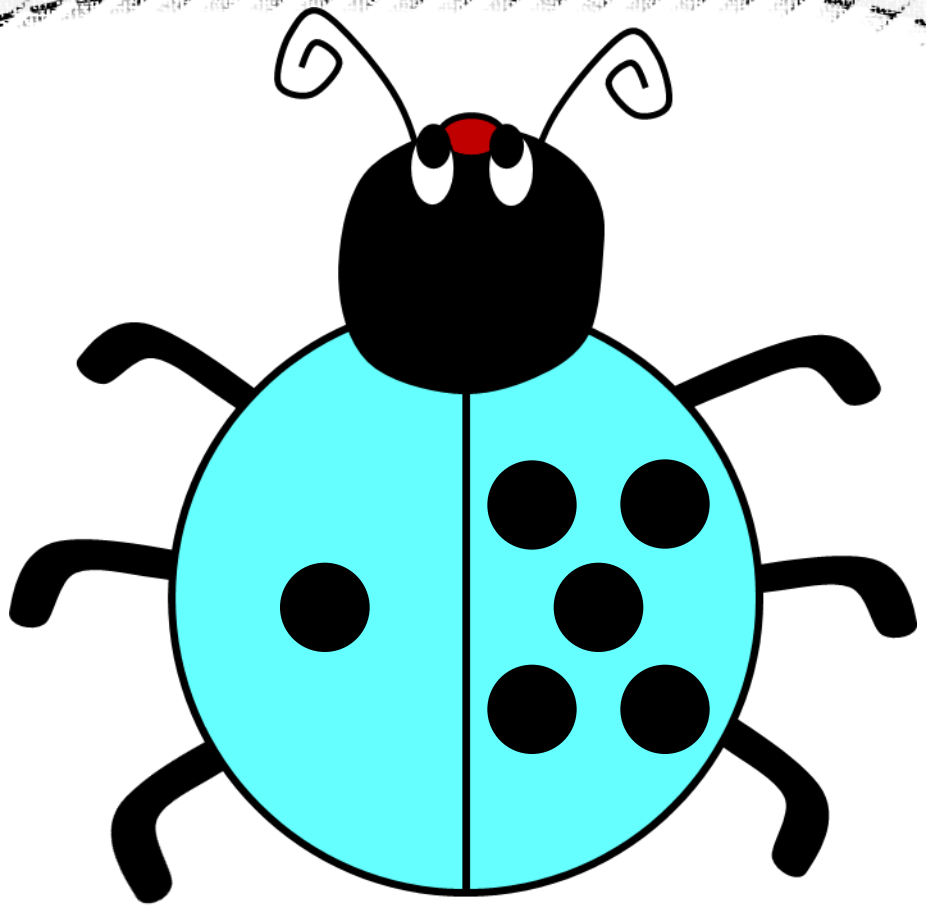

1 + 5 = 6

Teacher of Primary

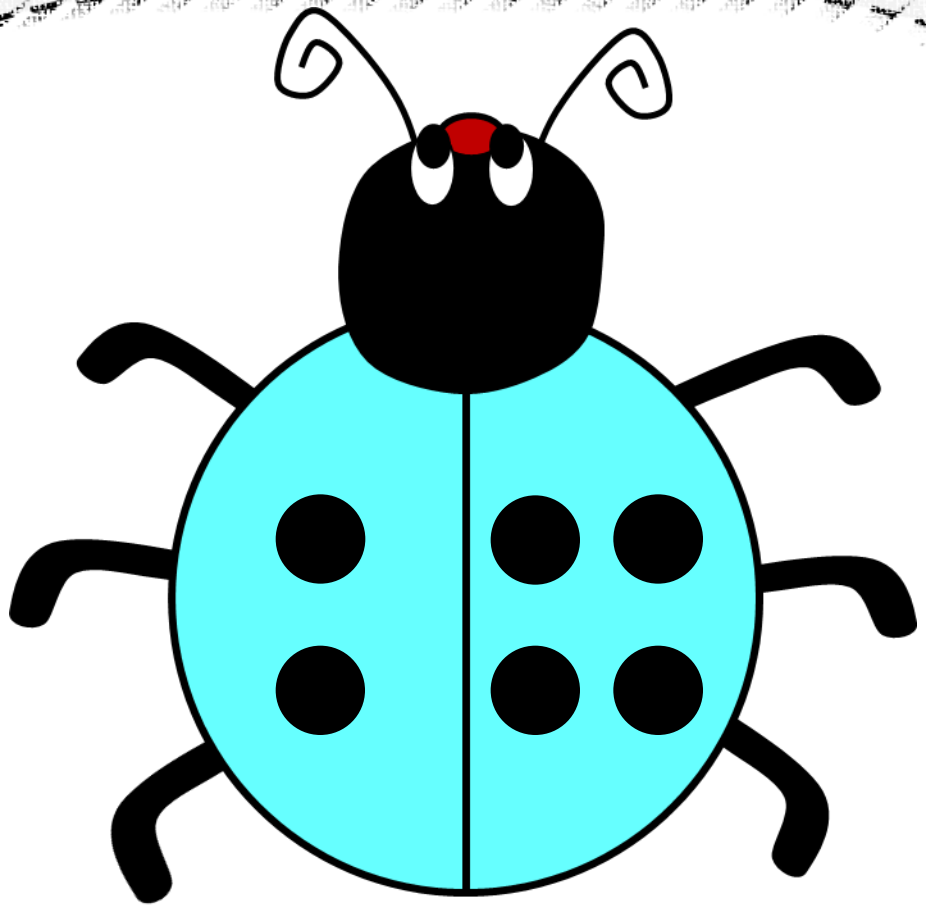

2 + 4 = 6

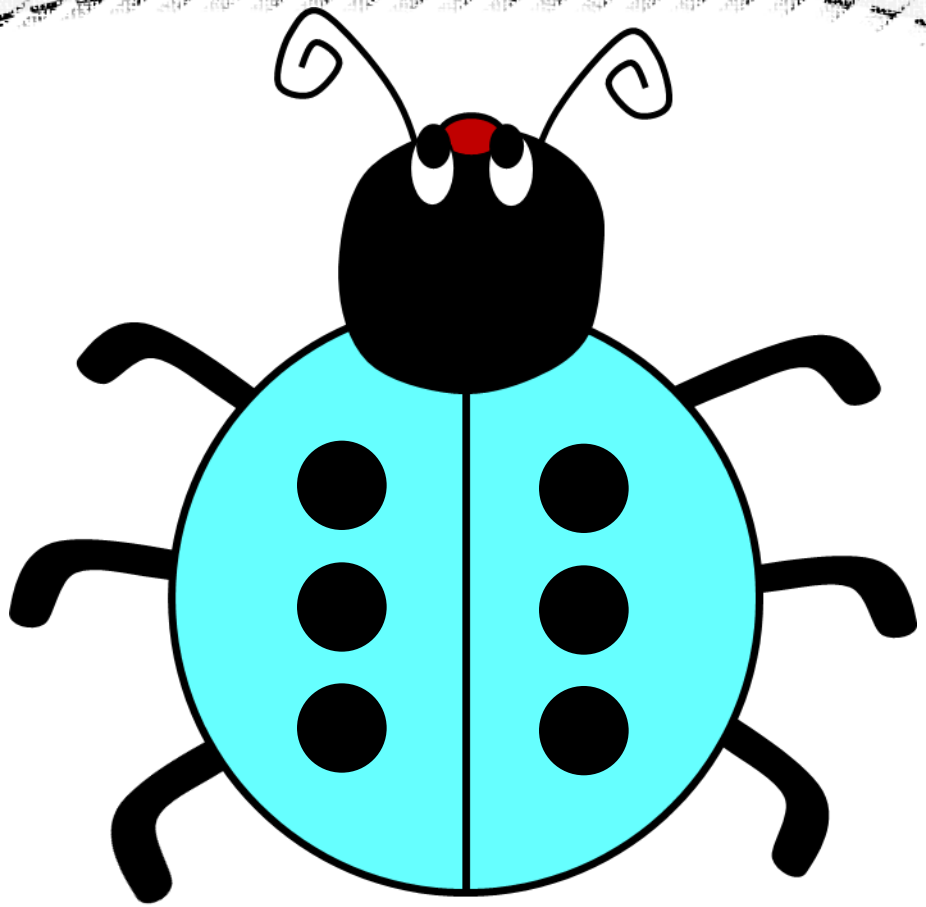

3 + 3 = 6

Teacher of Primary

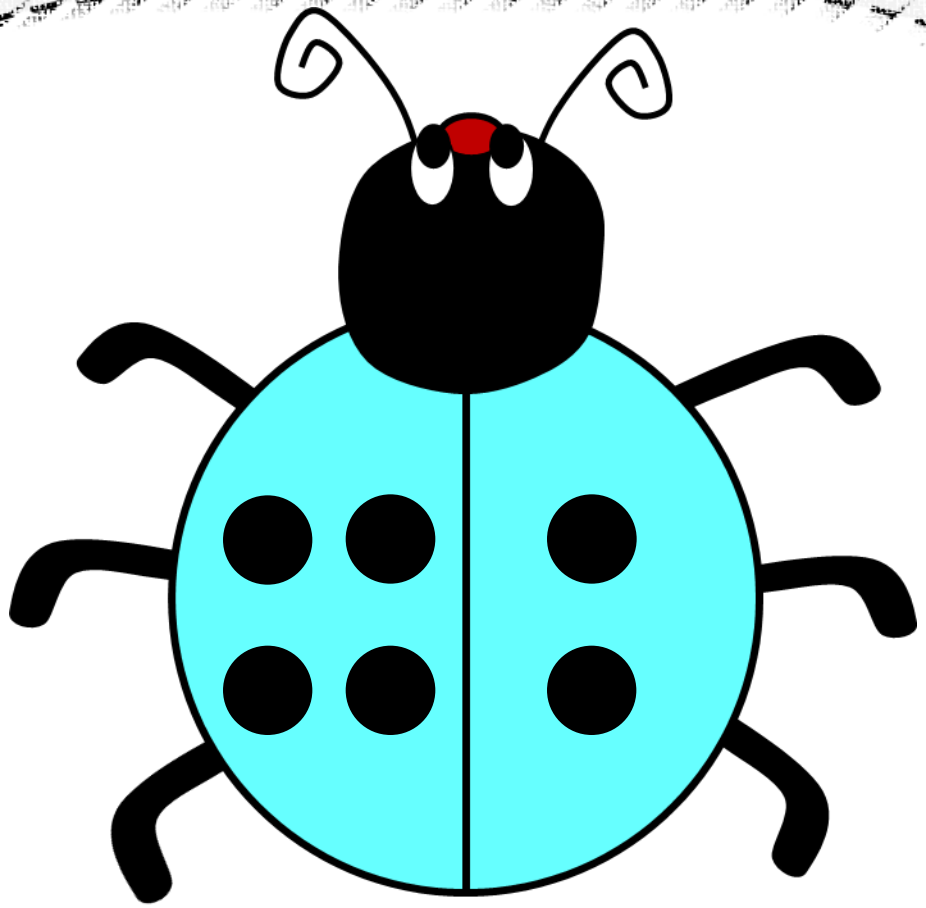

4 + 2 = 6

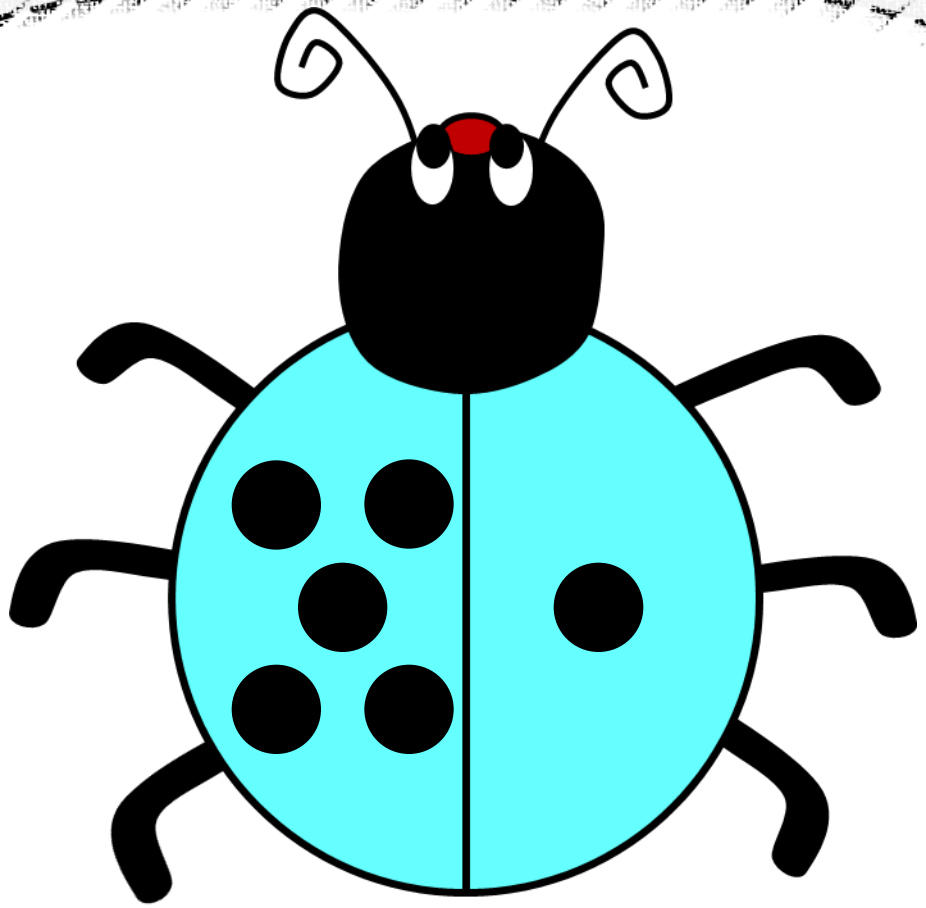

5 + 1 = 6

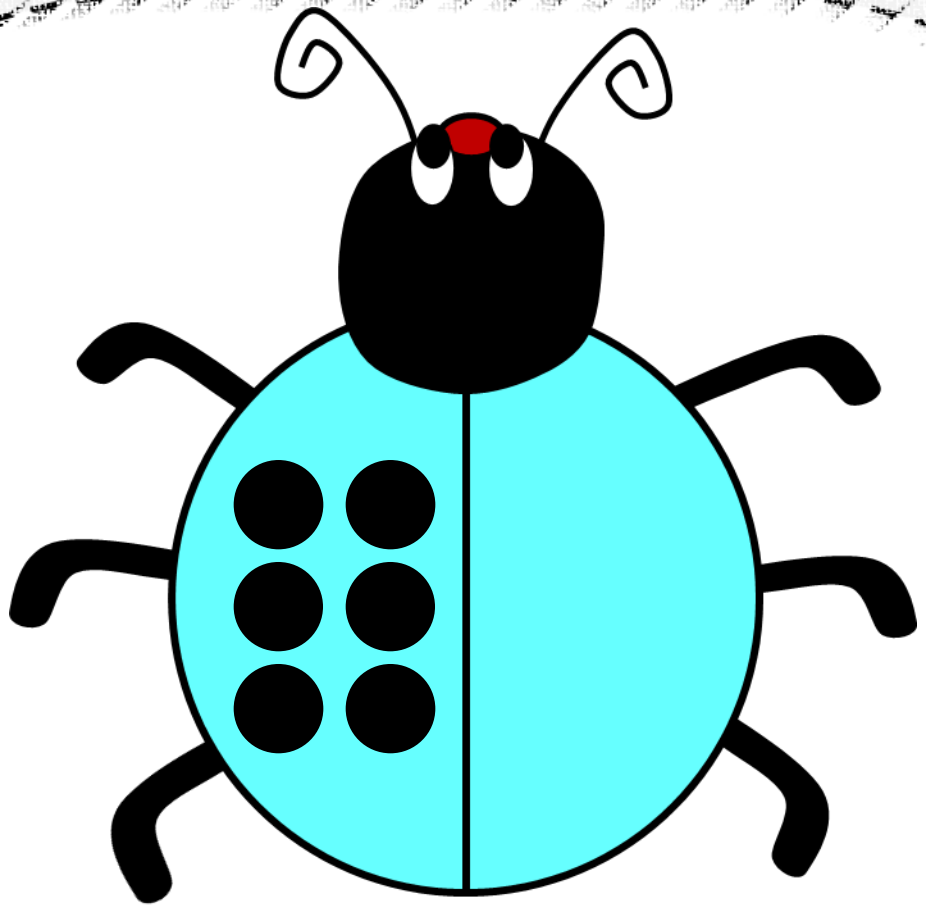

6 + 0 = 6

The Story of 6

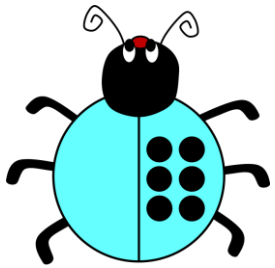

0 + 6 = 6

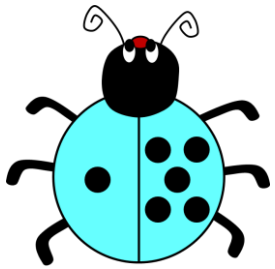

1 + 5 = 6

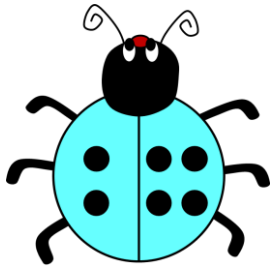

2 + 4 = 6

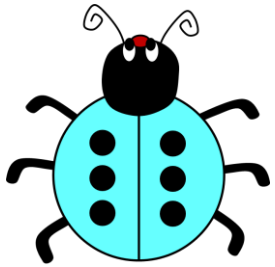

3 + 3 = 6

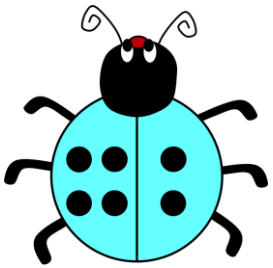

4 + 2 = 6

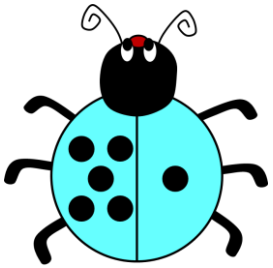

5 + 1 = 6

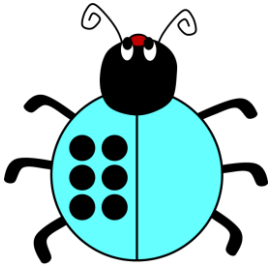

6 + 0 = 6

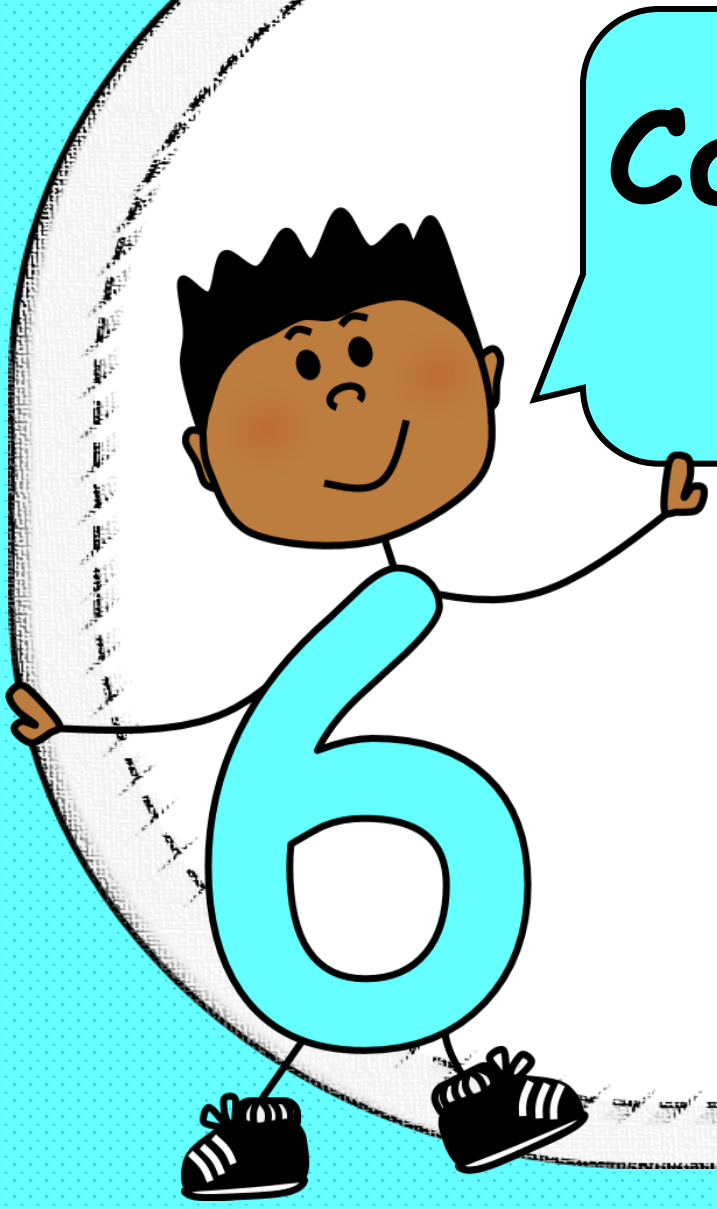

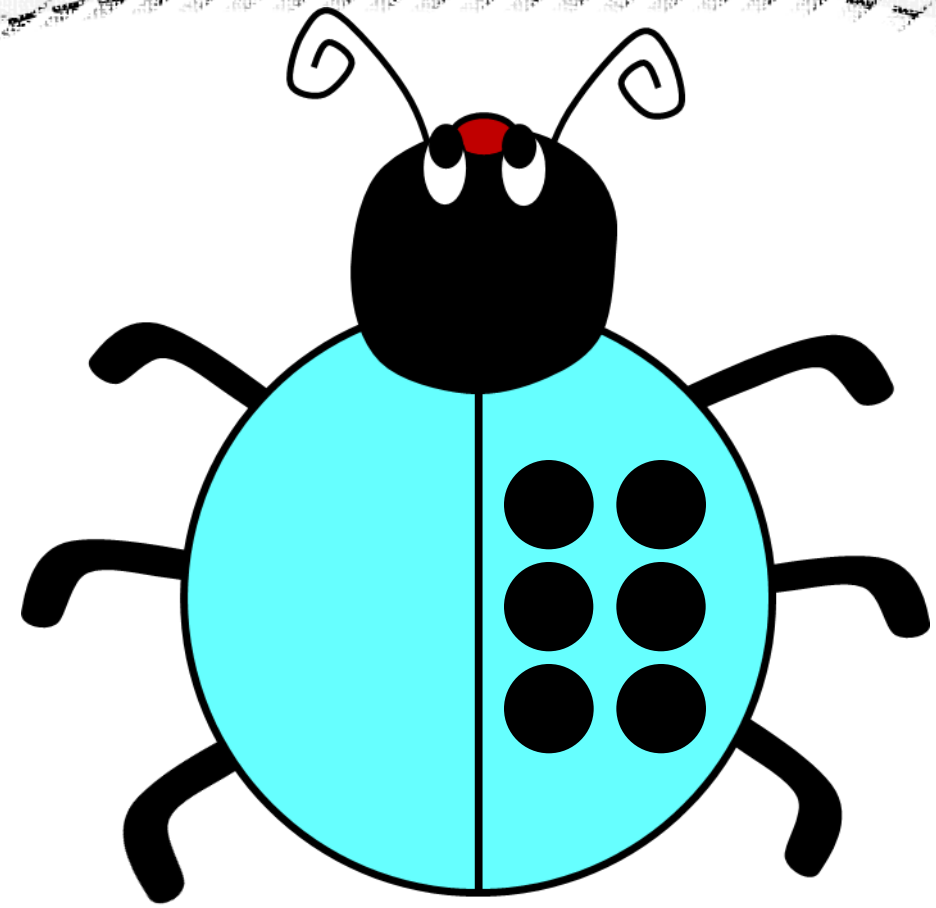

Can you tell the story of 6?

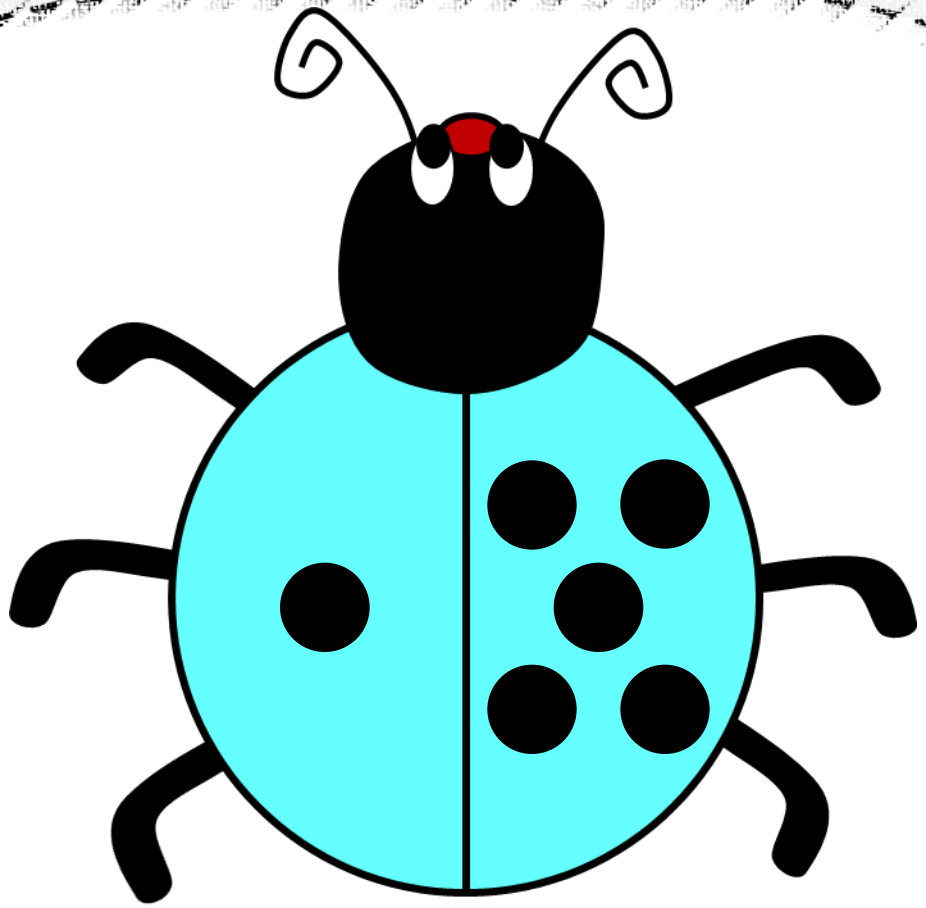

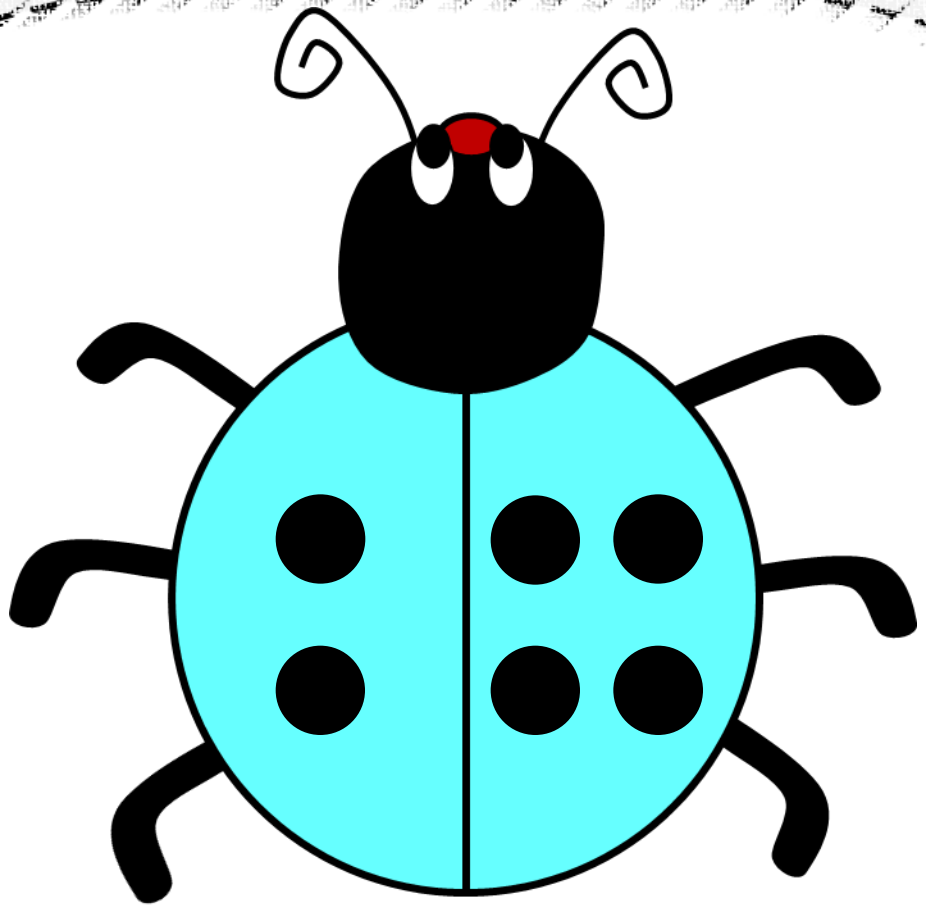

0 + Click here = 6

Teacher of Primary

Click here

+ 5 = 6

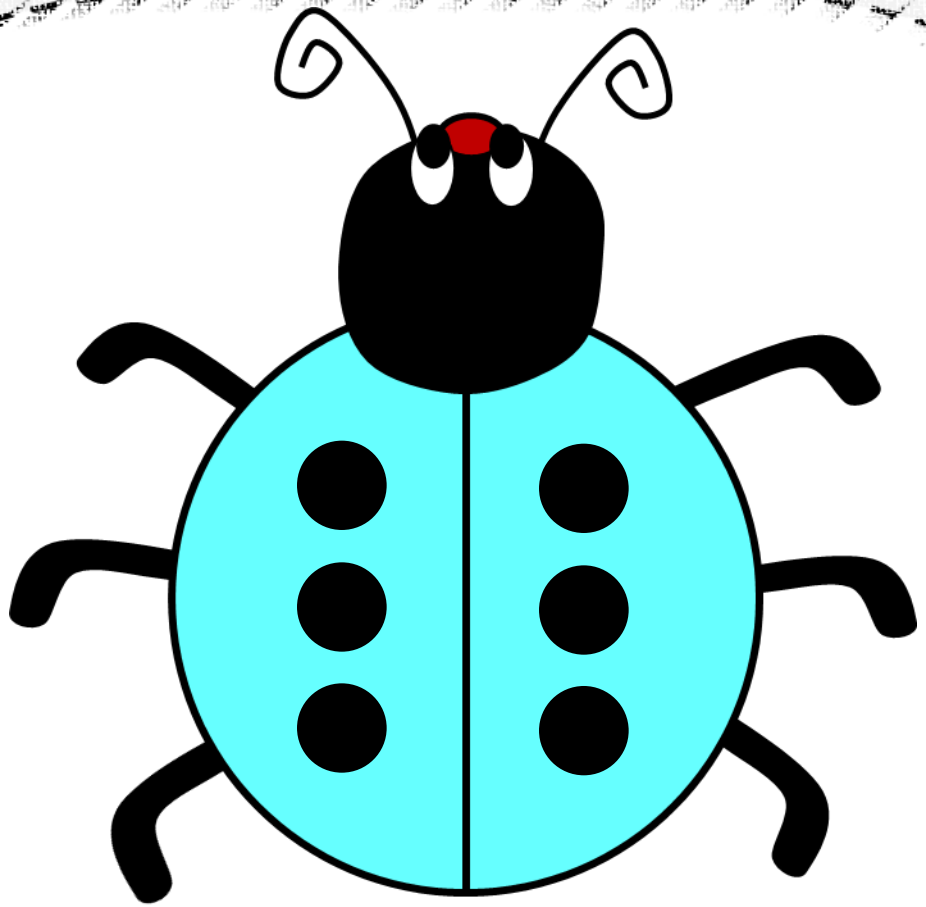

2 + Click here = 6

Teacher of Primary

Click here

+ 3 = 6

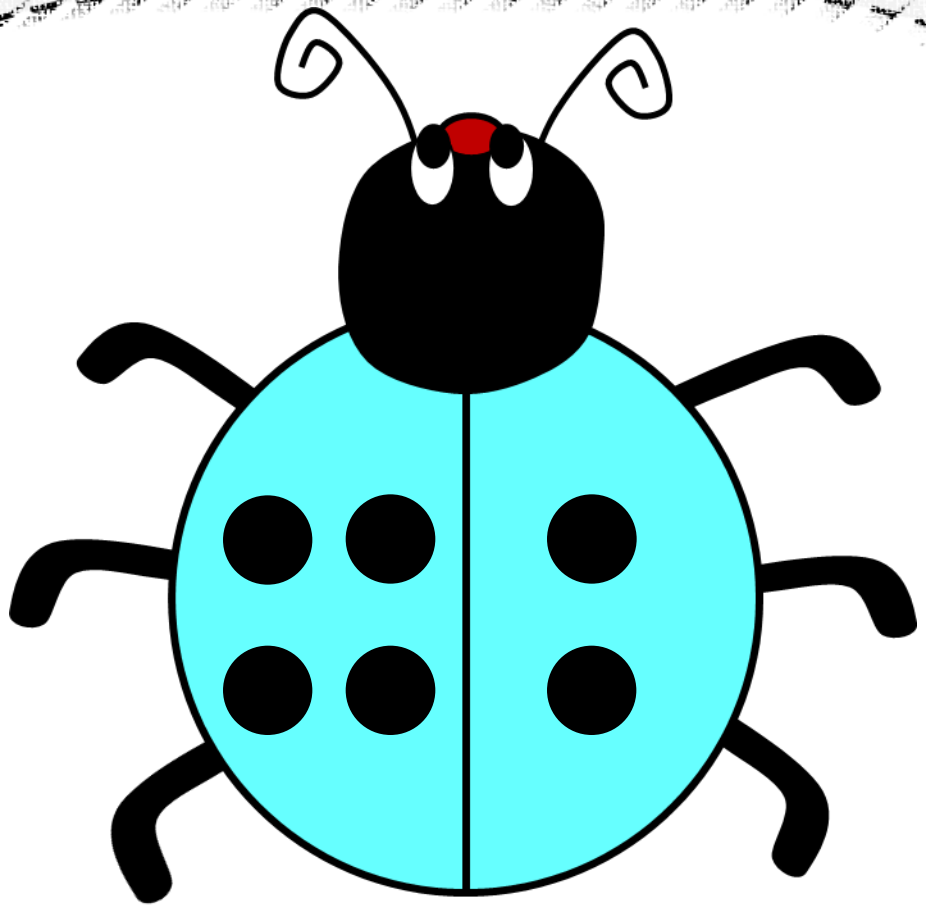

4 + Click here = 6

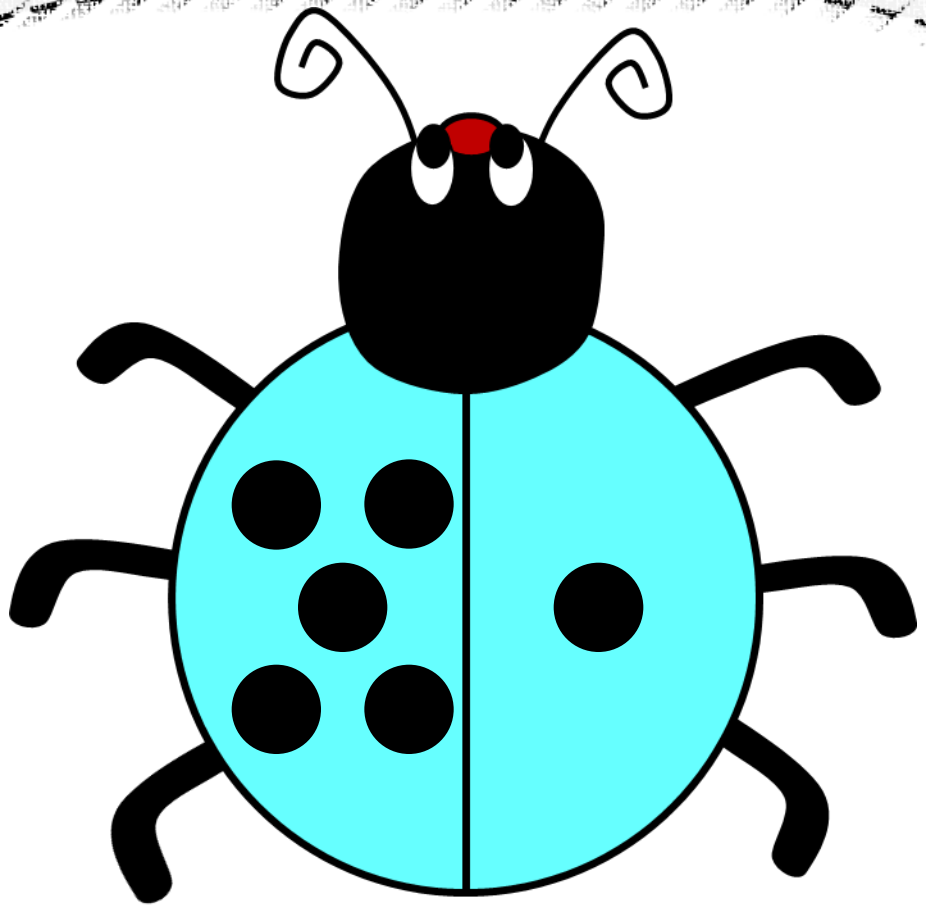

Click here

+ 1 = 6

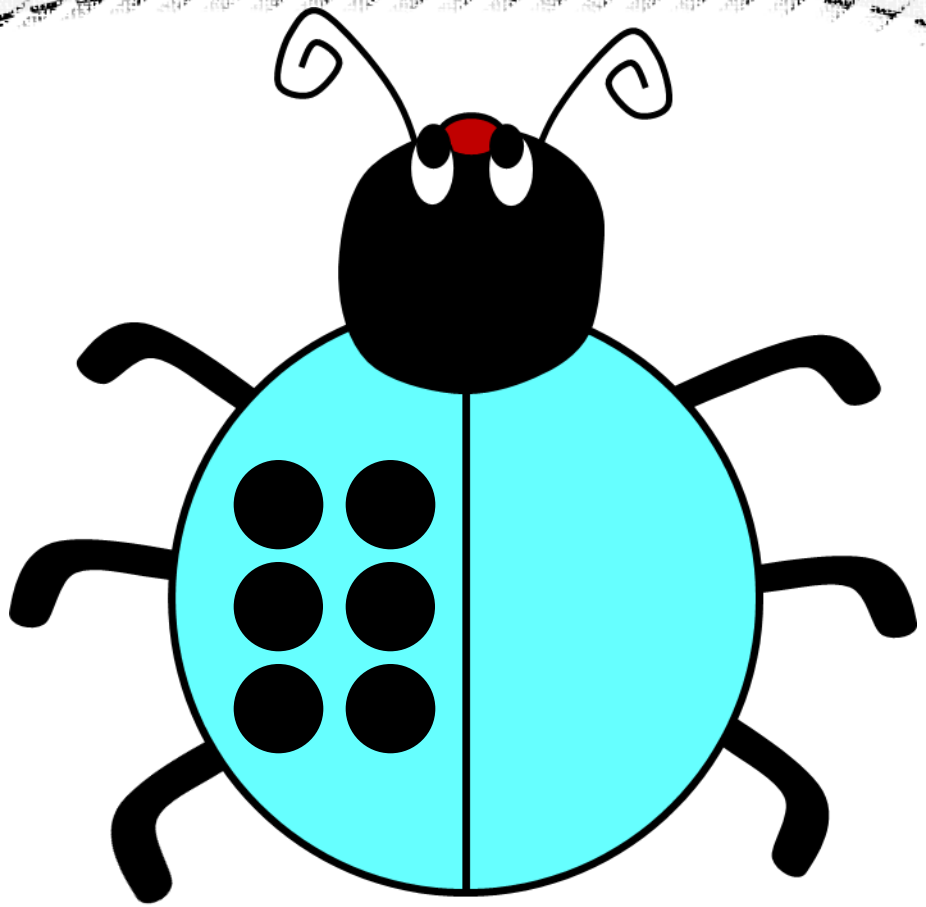

6 + Click here = 6

Quick Fire Round

Answer the quick fire questions on the following slides. You have 5 seconds to name the missing number in the addition sum before you are timed out. Good luck!

Time Out!

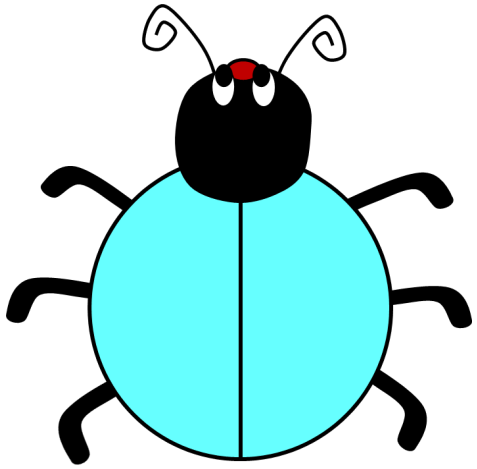

$$1 + \square = 6$$

Click here

Time Out!

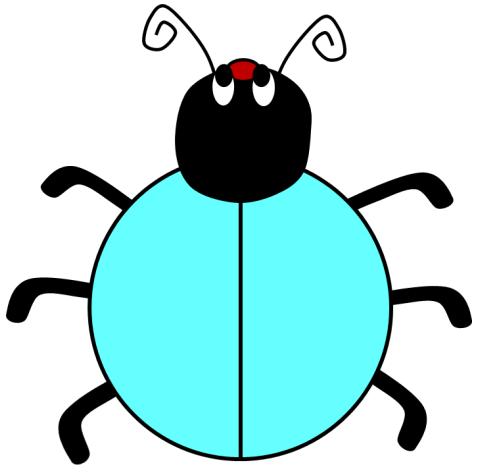

$\square + 0 = 6$

Click here

Time Out!

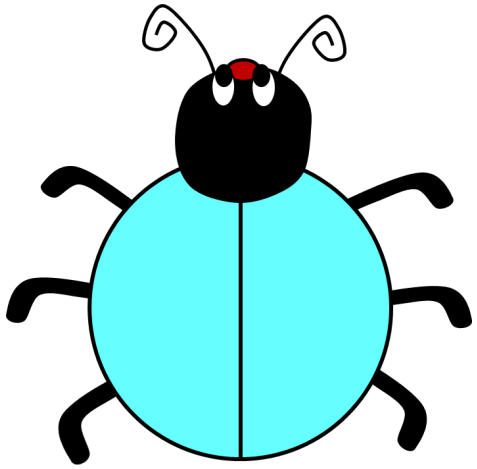

$\square + 4 = 6$

Click here

Time Out!

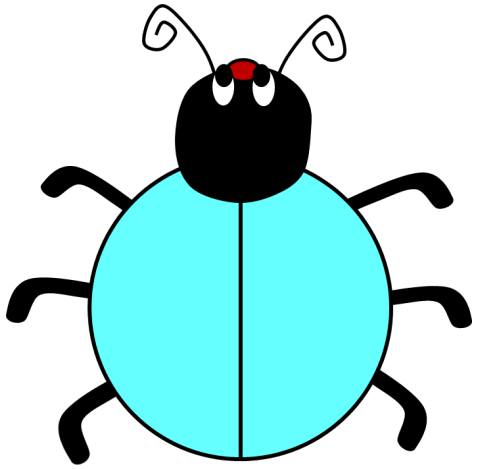

$$3 + \square = 6$$

Click here

Time Out!

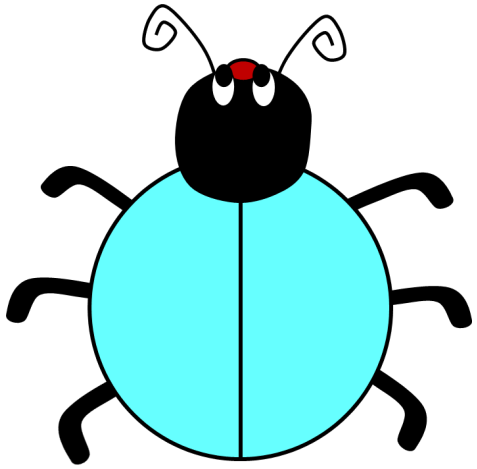

$$5 + \square = 6$$

Click here

Time Out!

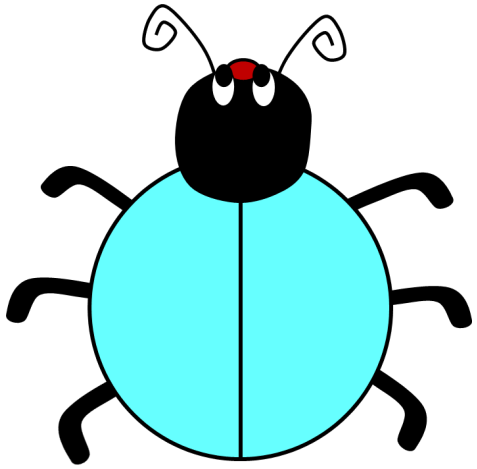

$\square + 6 = 6$

Click here

Time Out!

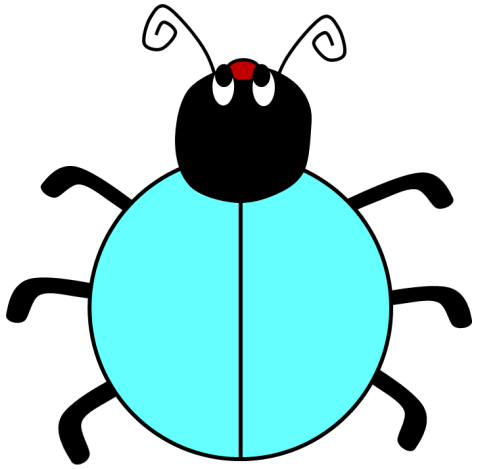

$\square + 2 = 6$

Click here

Number Bonds for 6 Worksheet

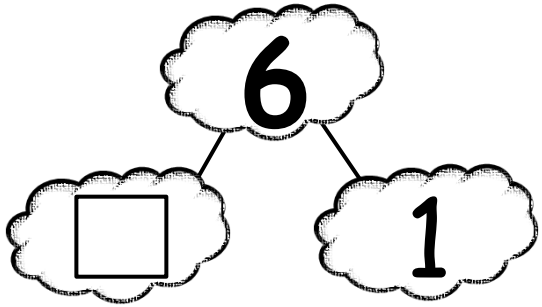

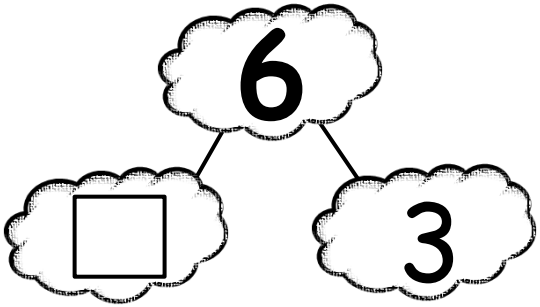

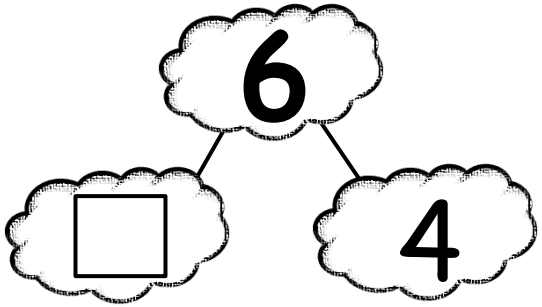

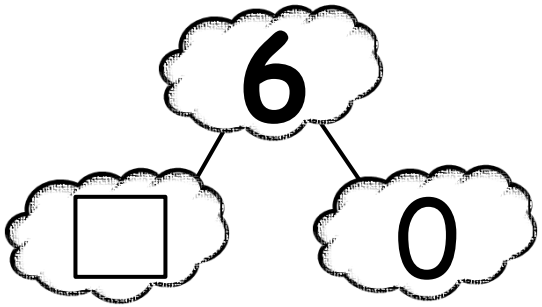

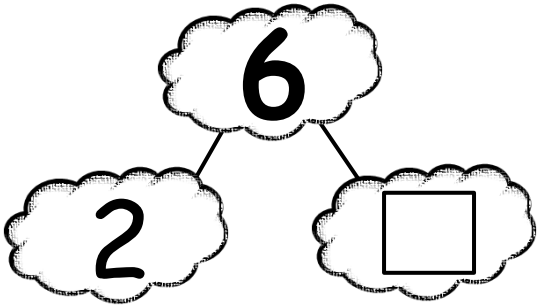

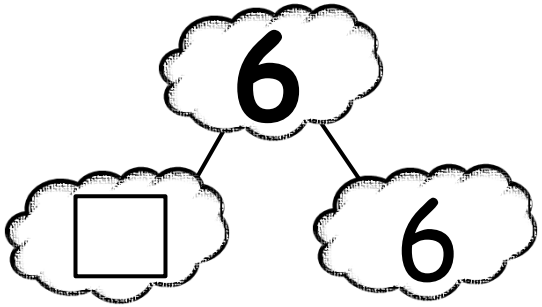

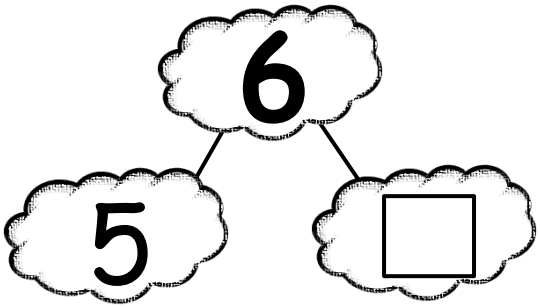

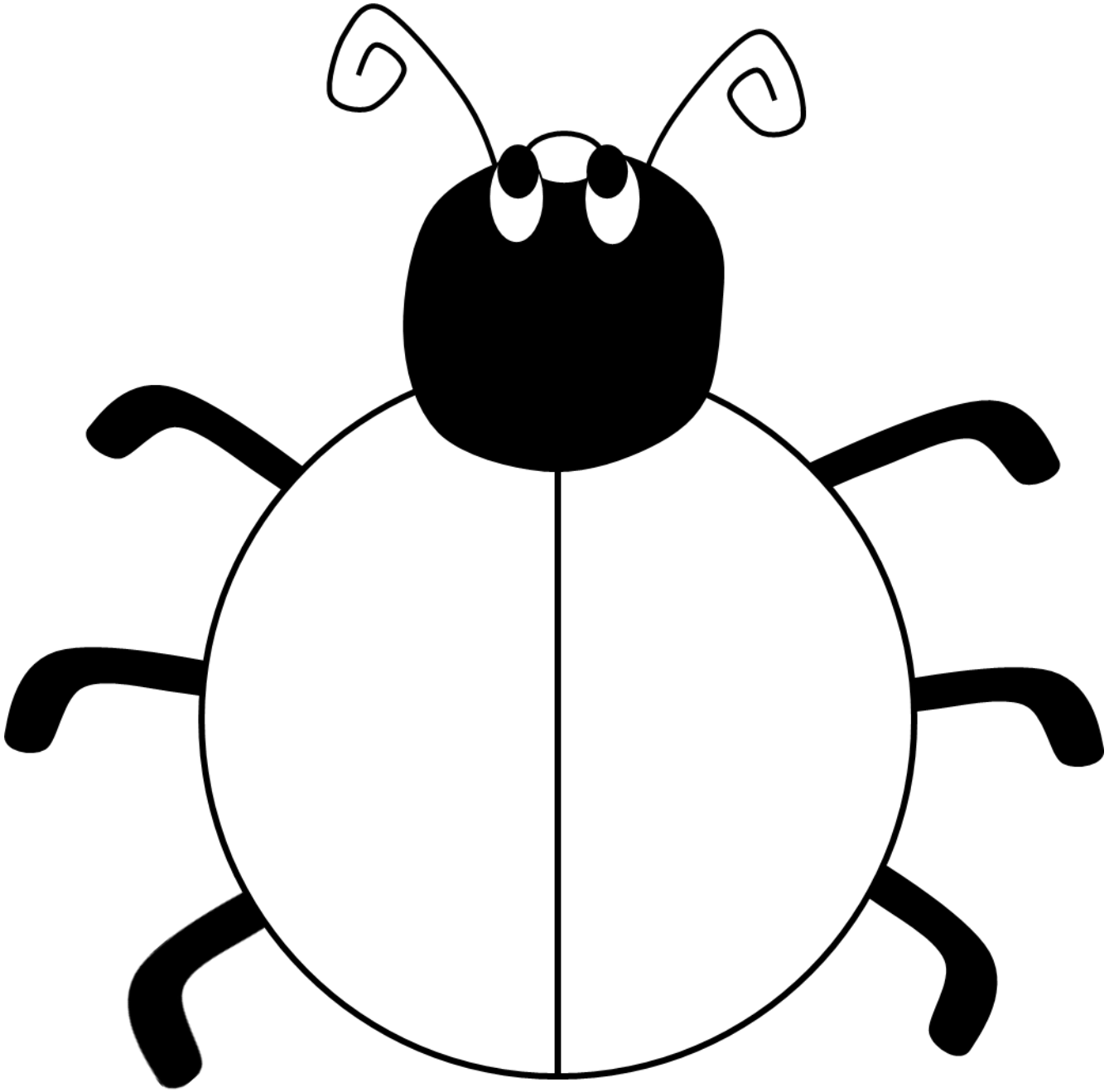

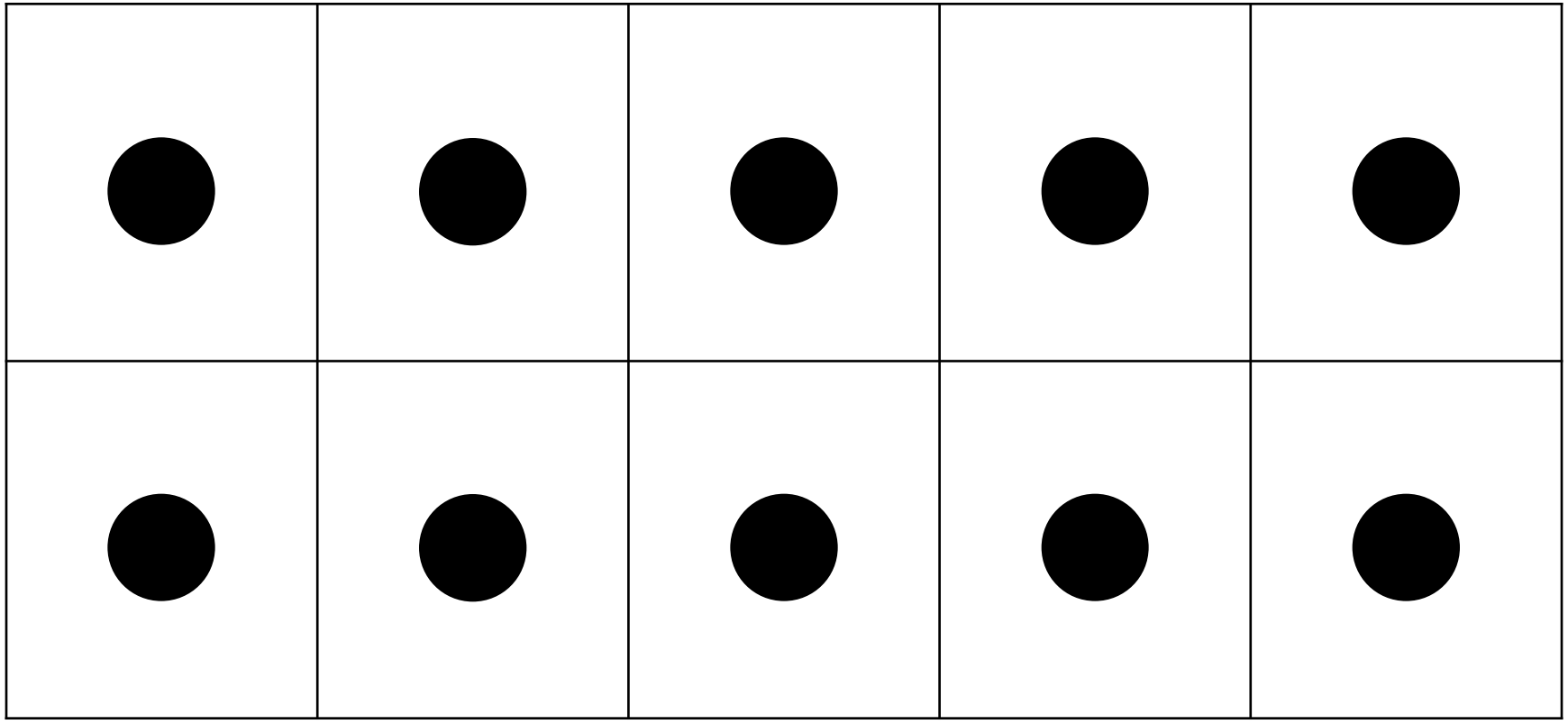

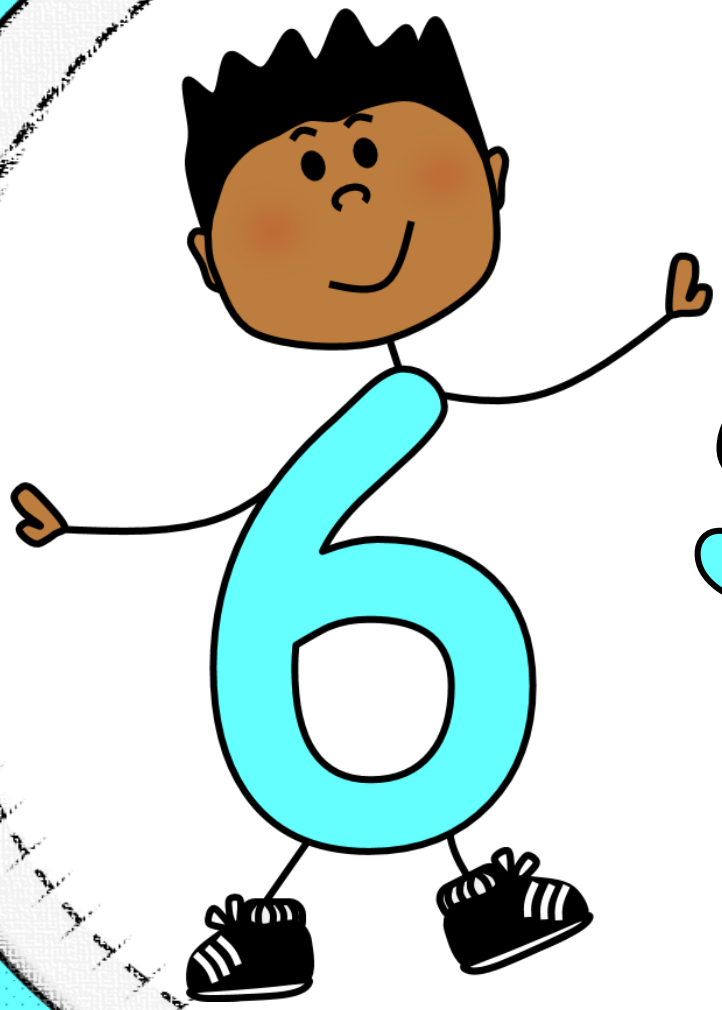

Complete the number bonds for 6 by filling in the missing numbers.

The Story of 6

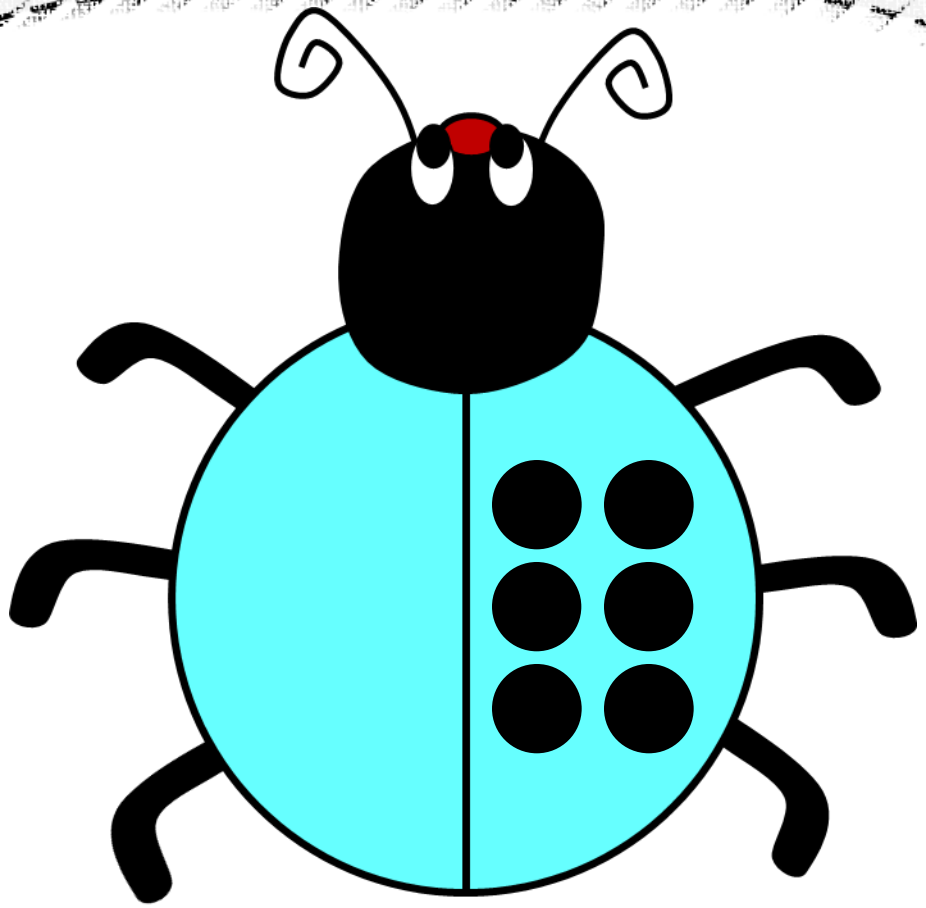

0 + 6 = 6

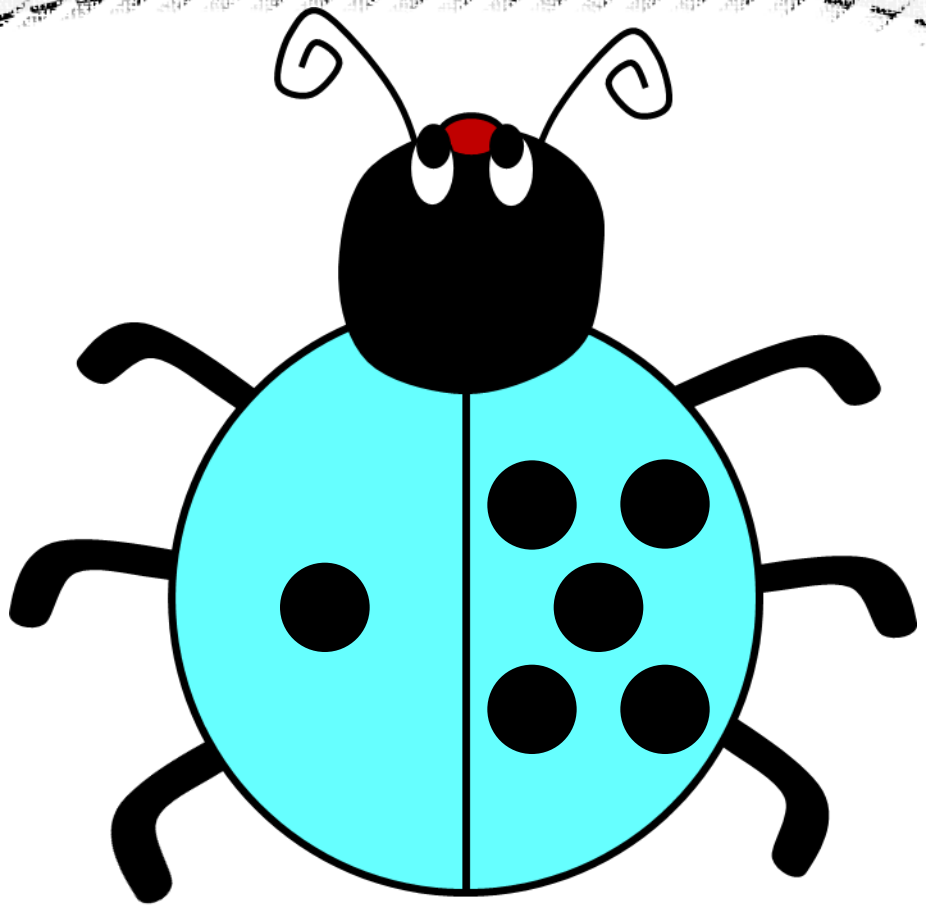

1 + 5 = 6

Teacher of Primary

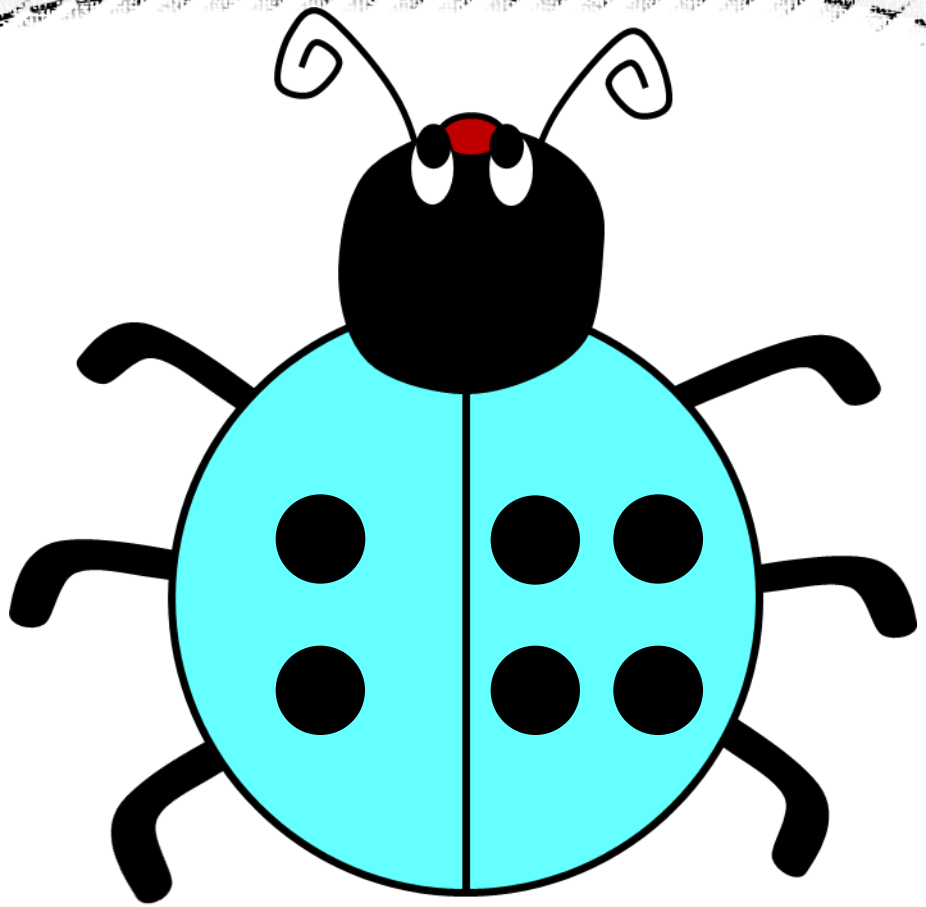

2 + 4 = 6

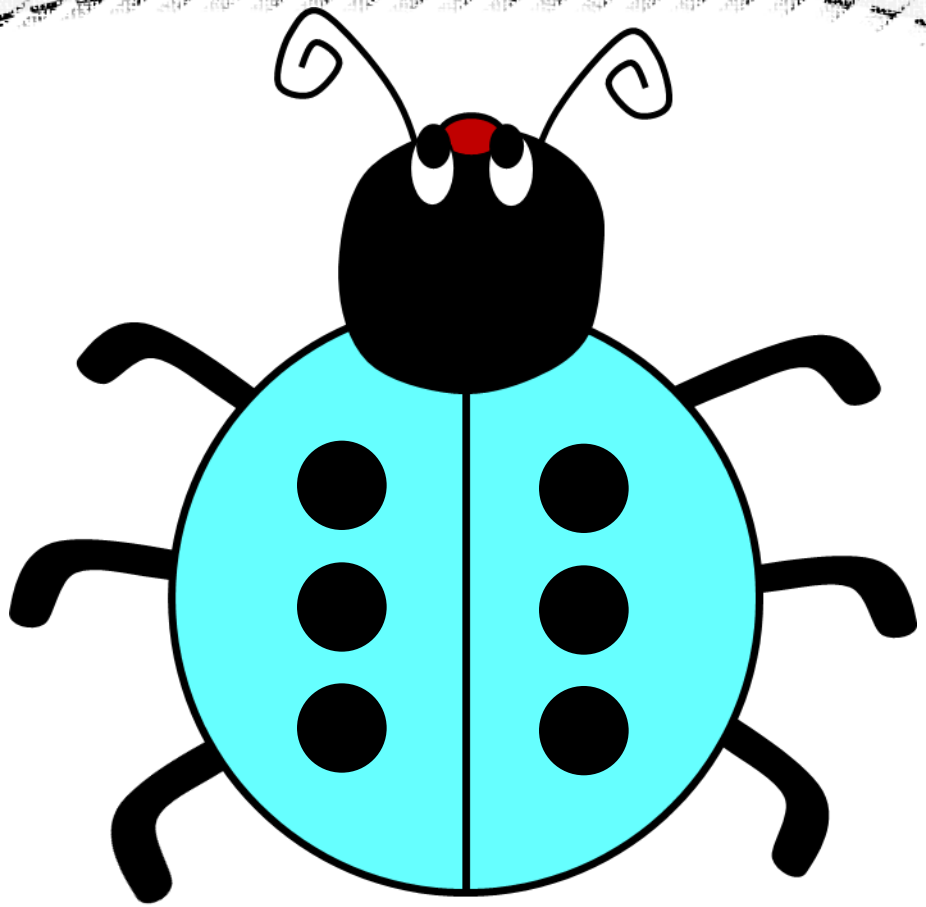

3 + 3 = 6

Teacher of Primary

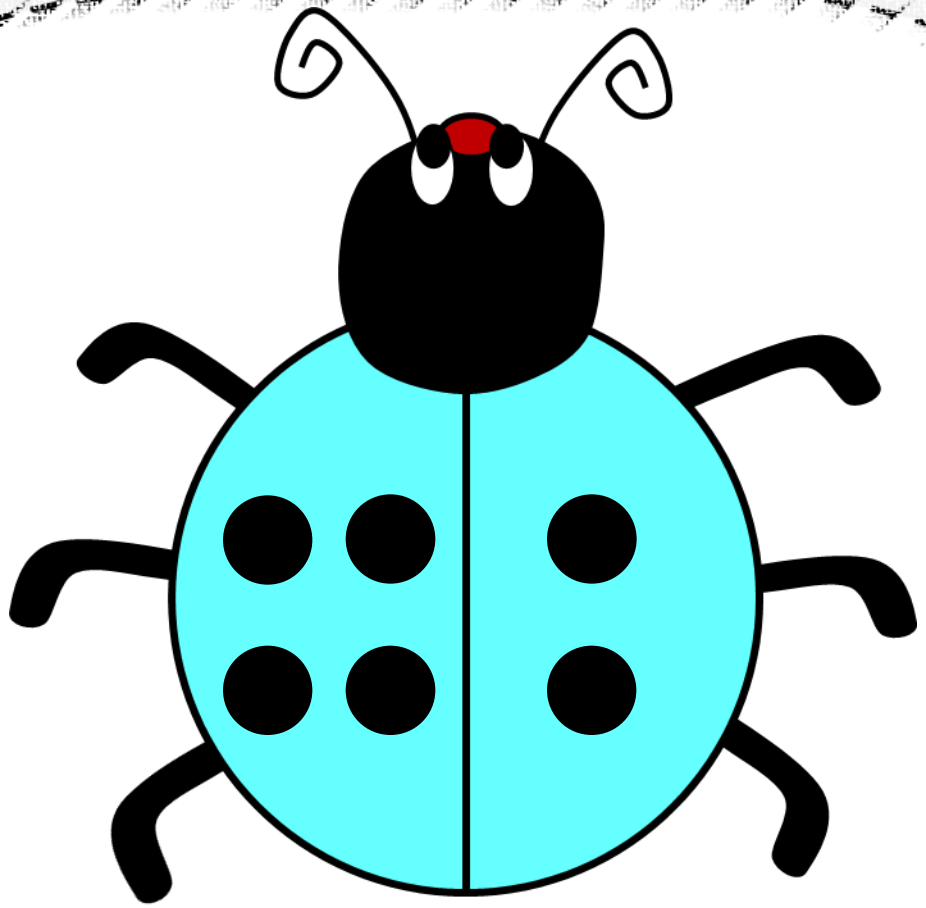

4 + 2 = 6

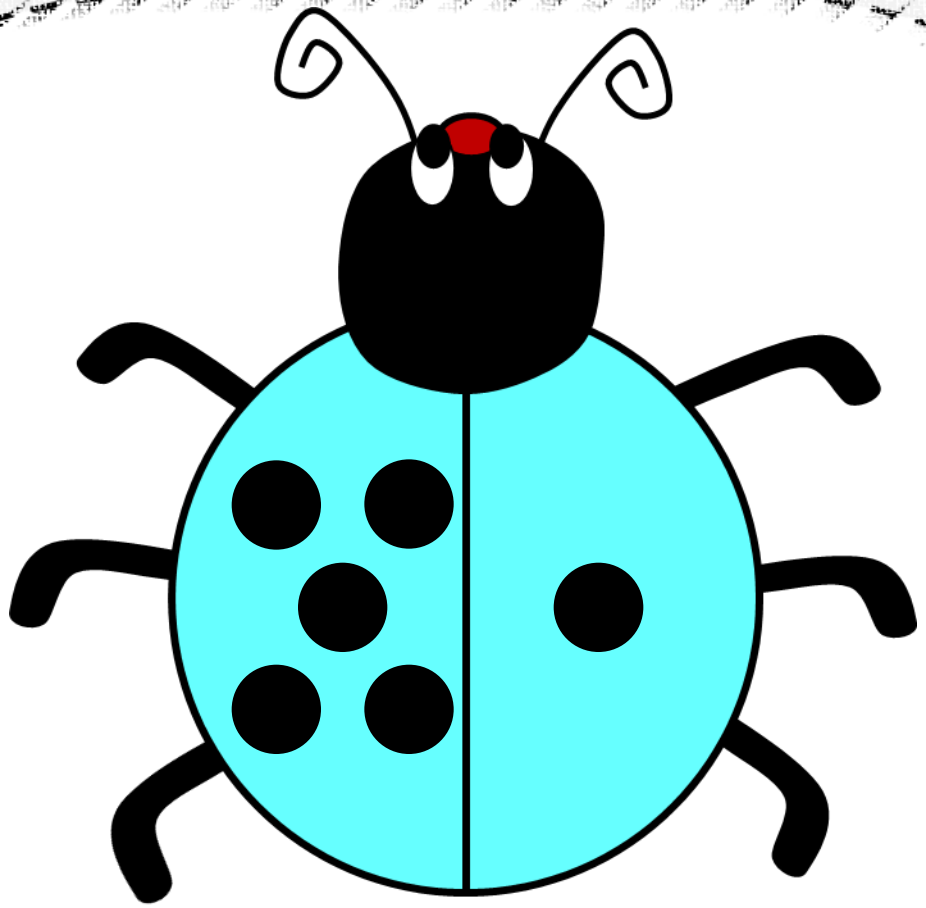

5 + 1 = 6

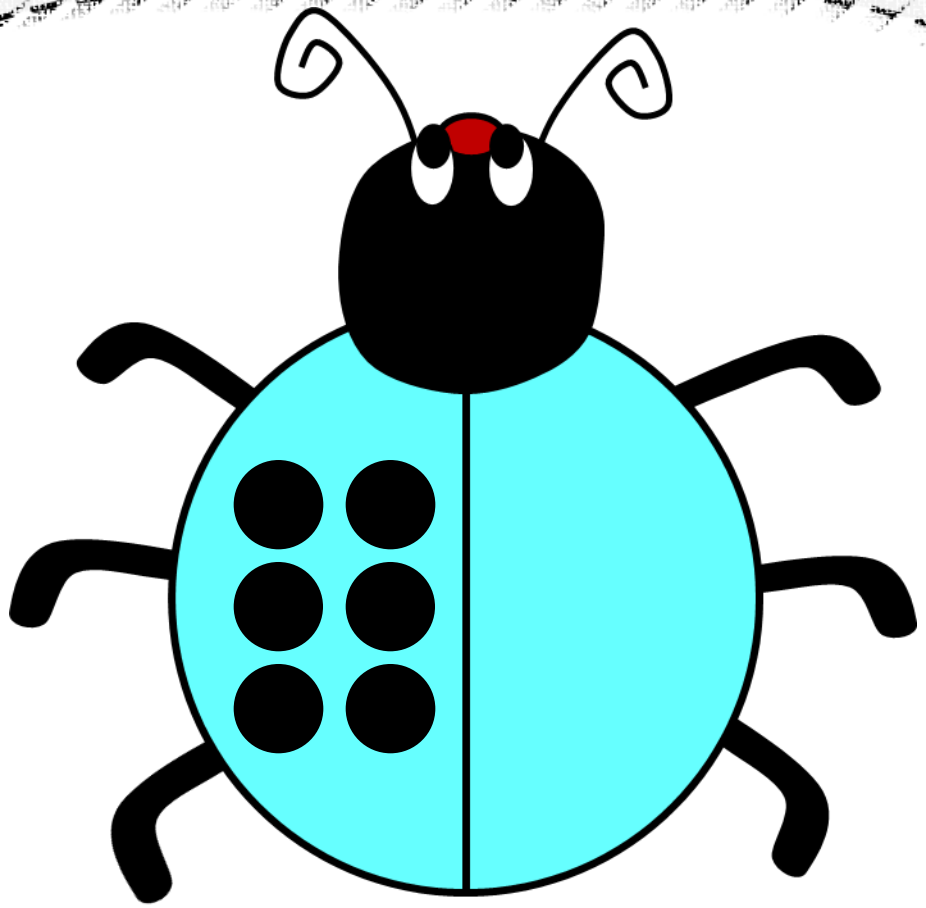

6 + 0 = 6

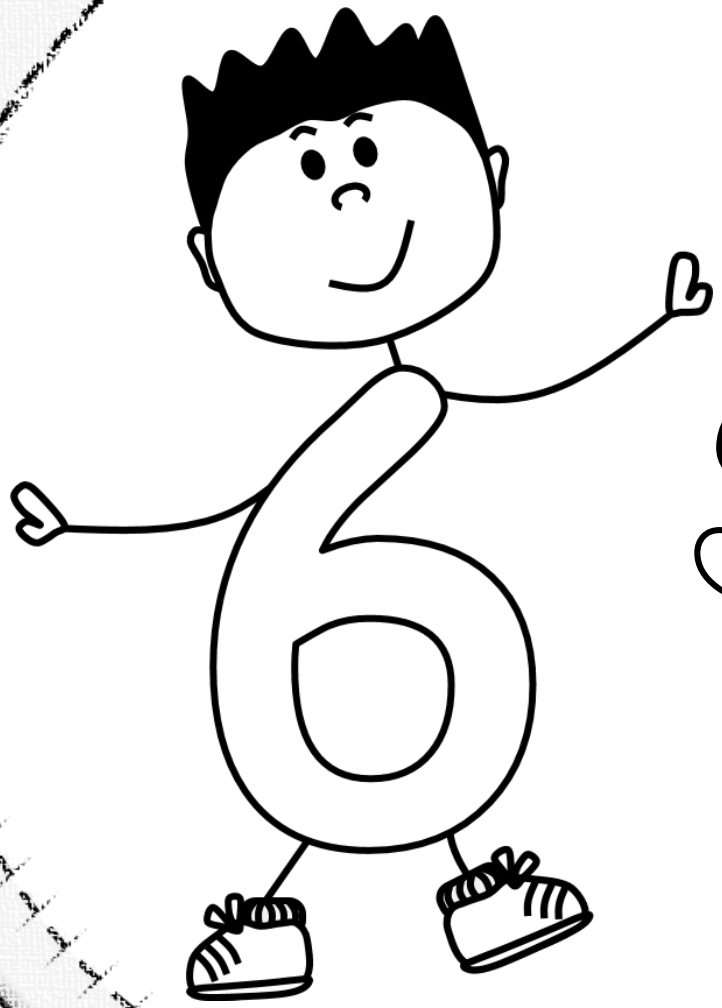

The Story of 6

Teacher of Primary

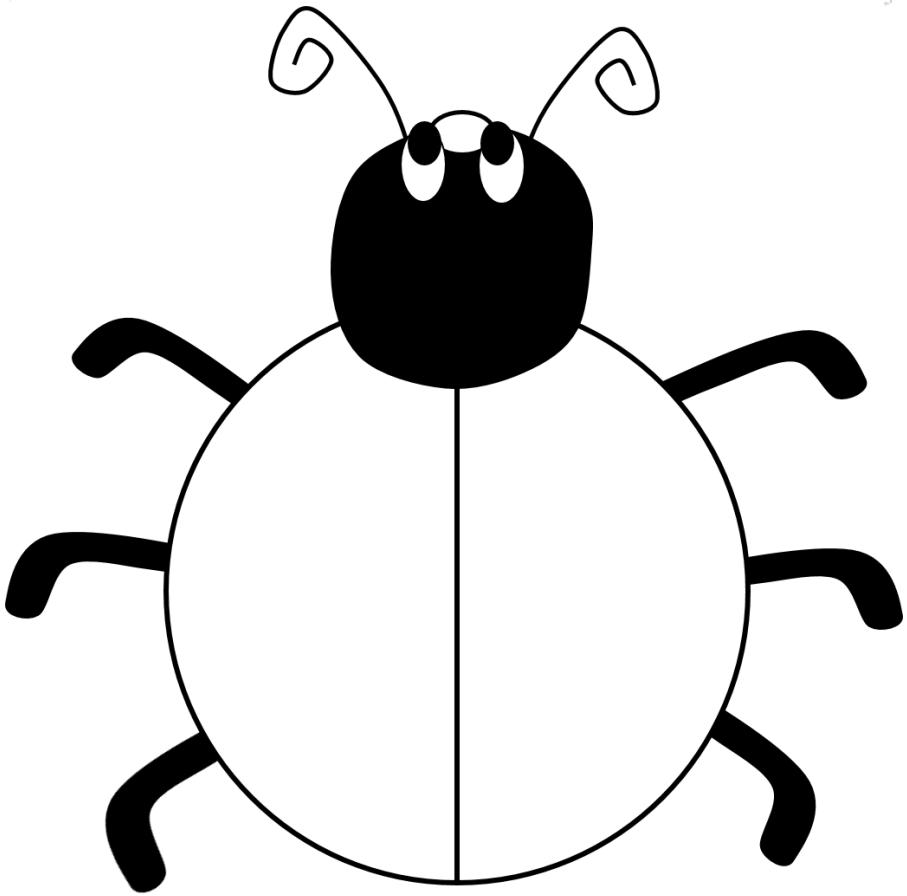

□ + □ = 6

Teacher of Primary

Teacher of PRIMARY

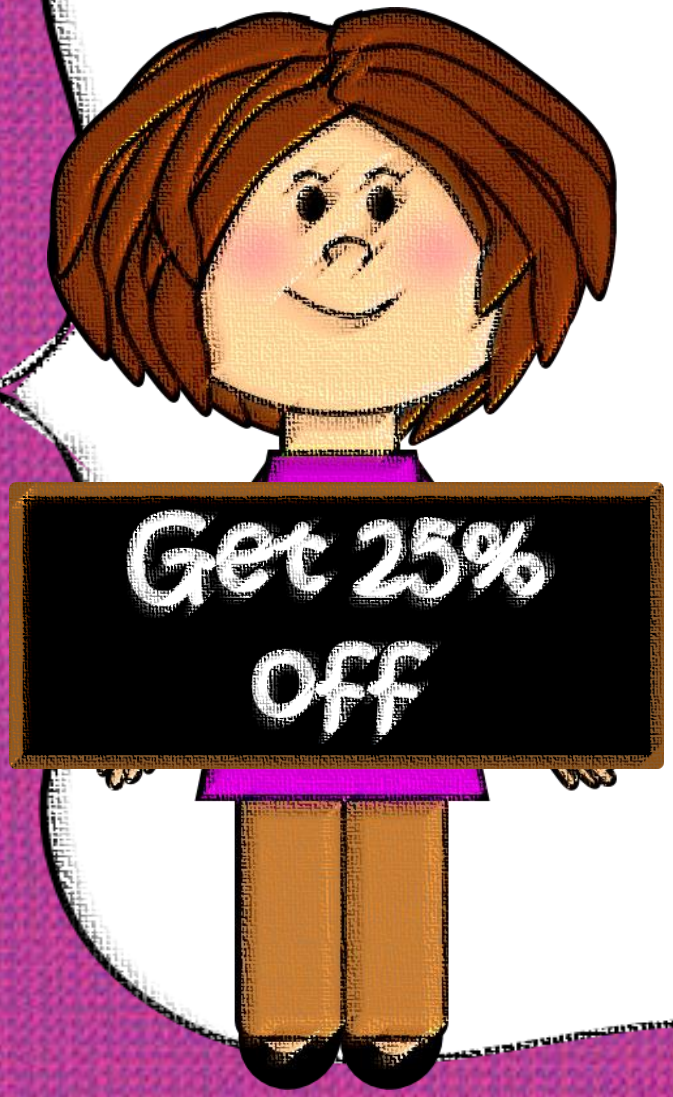

If you have enjoyed using this resource take advantage of our 25% discount on all resources by clicking on the image opposite!