Tell the Time: Writing the Time

Write the time shown on each clock.

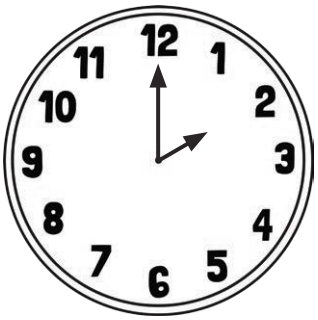

_____ o'clock

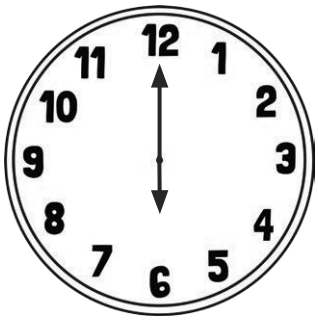

_____o'clock

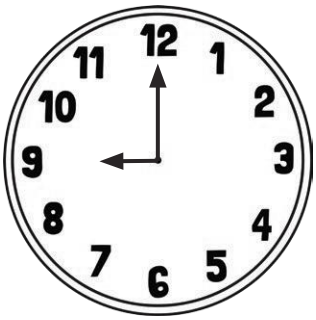

_____o'clock

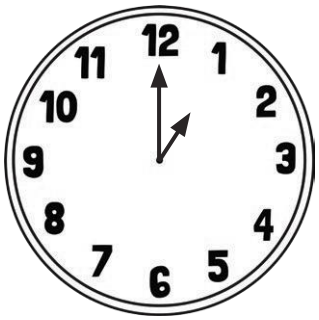

_____o'clock

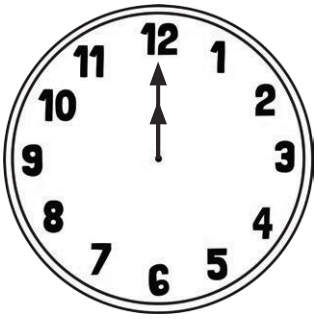

_____ o'clock

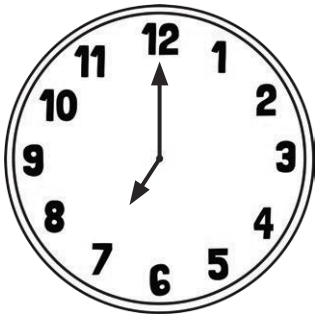

_____o'clock

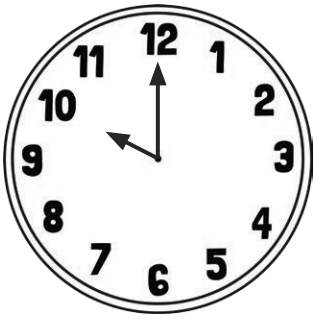

_____o'clock

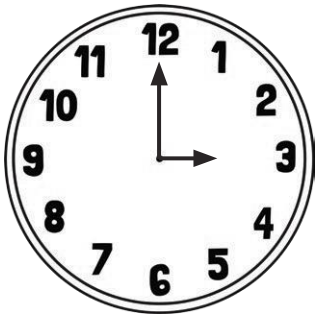

_____o'clock

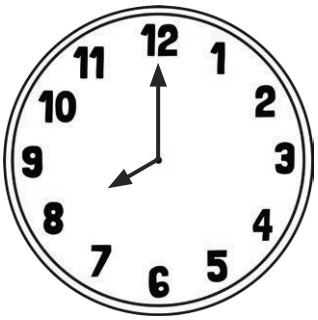

_____ o'clock

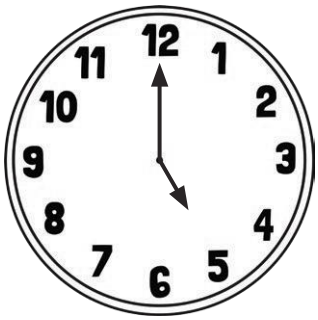

_____o'clock

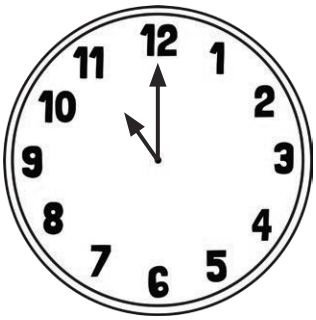

_____o'clock

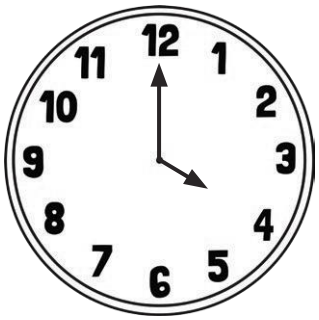

_____o'clock

visit twinkl.com

Tell the Time: Drawing the Time

Draw the time on each clock.

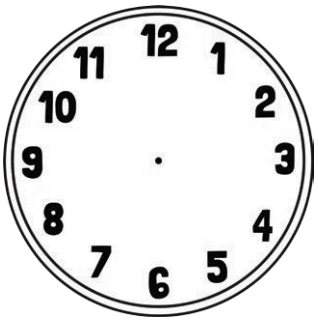

5 o'clock

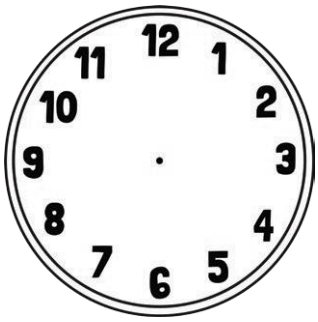

11 o'clock

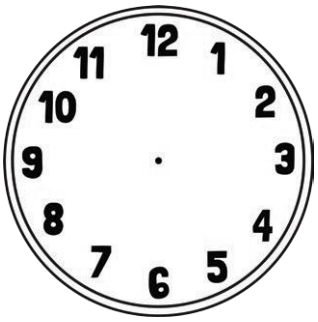

4 o'clock

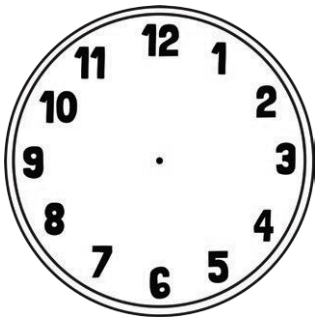

9 o'clock

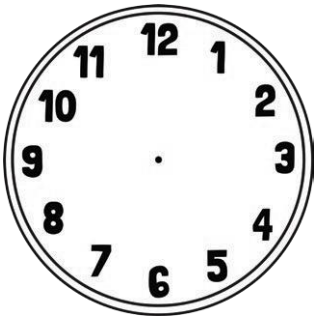

1 o'clock

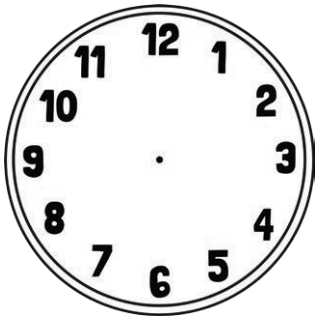

10 o'clock

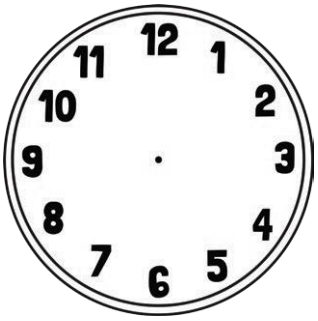

2 o'clock

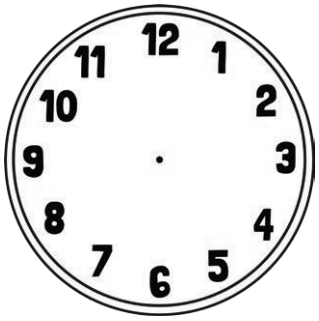

6 o'clock

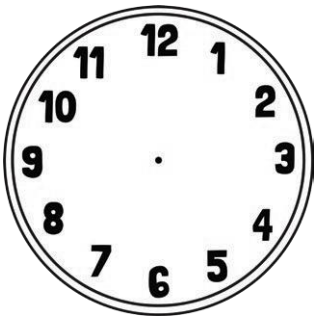

3 o'clock

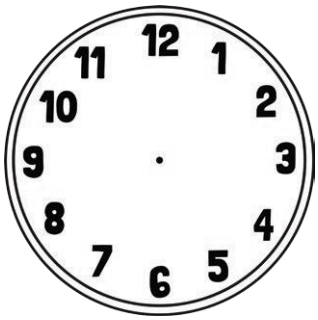

8 o'clock

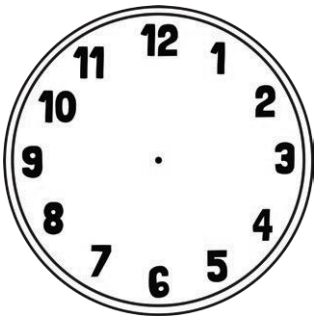

12 o'clock

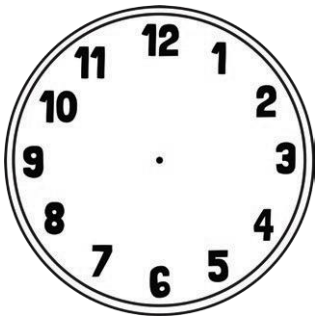

7 o'clock